1.

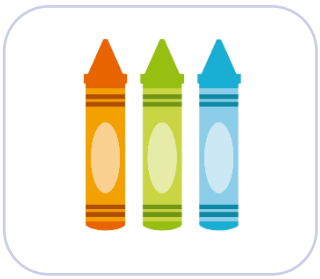

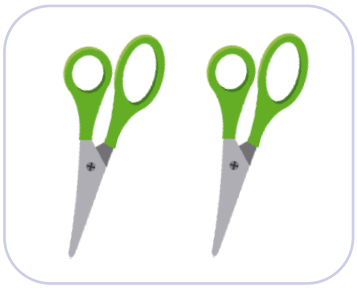

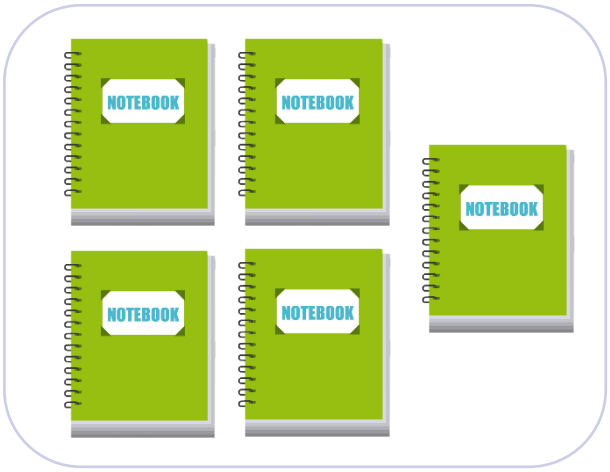

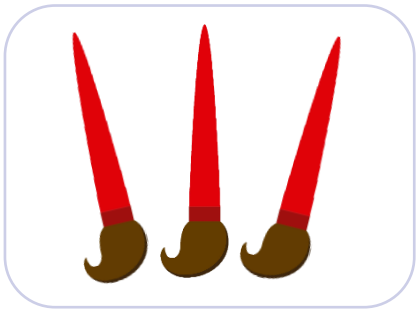

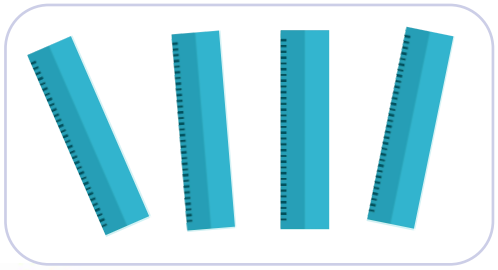

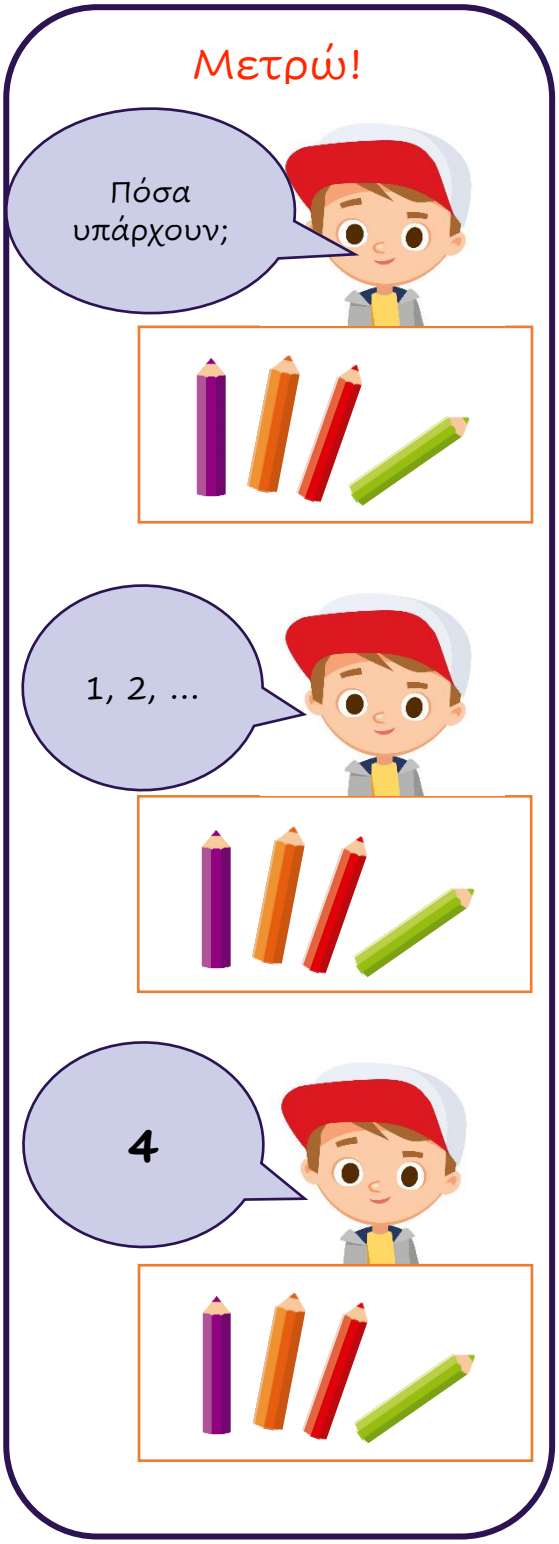

Πόσα αντικείμενα υπάρχουν σε κάθε ομάδα;

Co-funded by the European Union
Erasmus+
Enriching lives, opening minds.

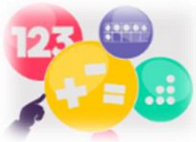

2.

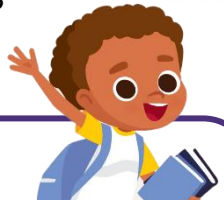

Πόσα είναι όλα; Να συμπληρώσεις όπως το παράδειγμα.

Παράδειγμα:

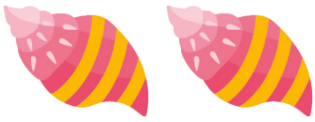

1 2 3 4 5

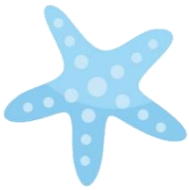

1 2 3 4 5

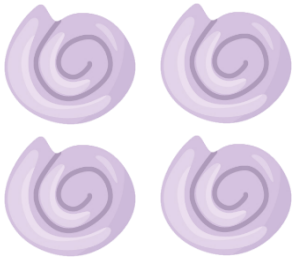

1 2 3 4 5

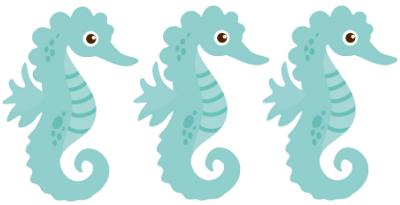

1 2 3 4 5

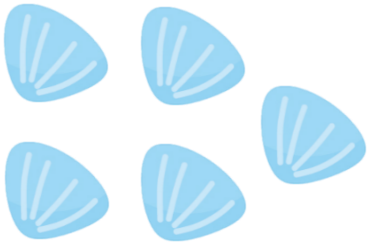

1 2 3 4 5

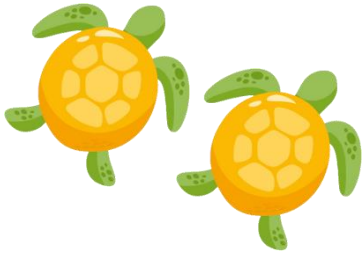

1 2 3 4 5

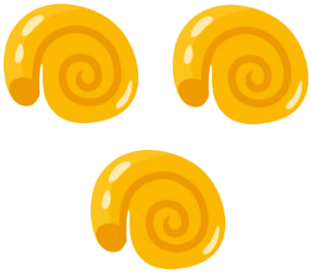

1 2 3 4 5

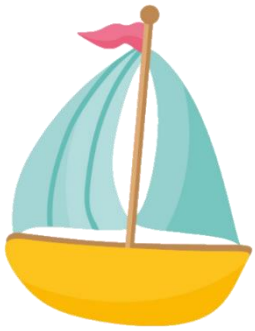

1 2 3 4 5

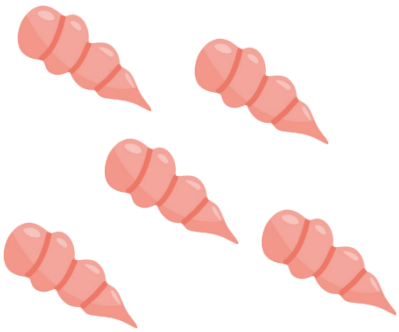

1 2 3 4 5

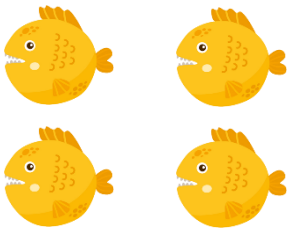

1 2 3 4 5

3. Να βάλεις σε κύκλο την ορθή ομάδα ζώων όπως το παράδειγμα.

Παράδειγμα:

3
τρία

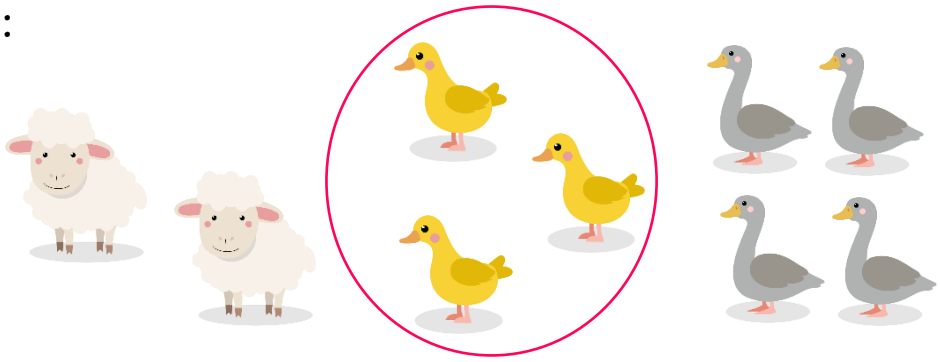

1
ένα

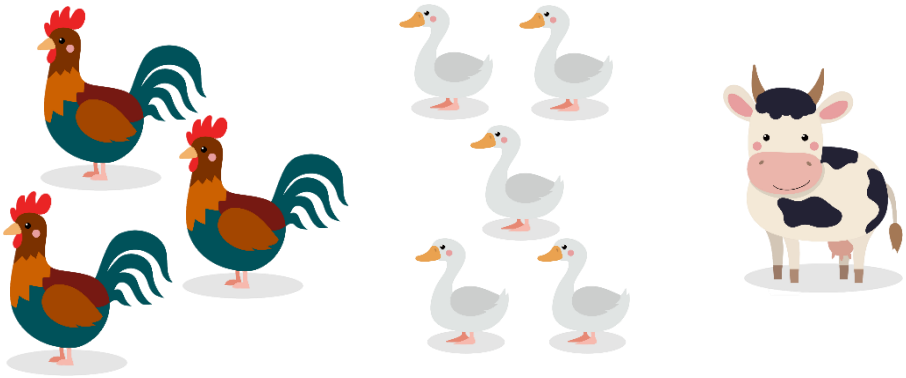

4
τέσσερα

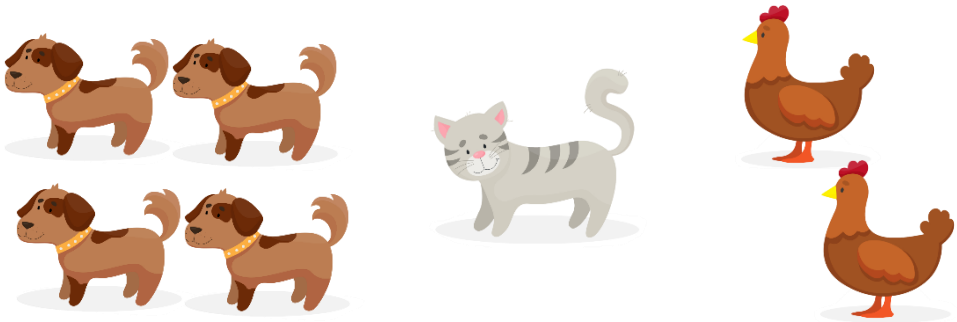

2
δύο

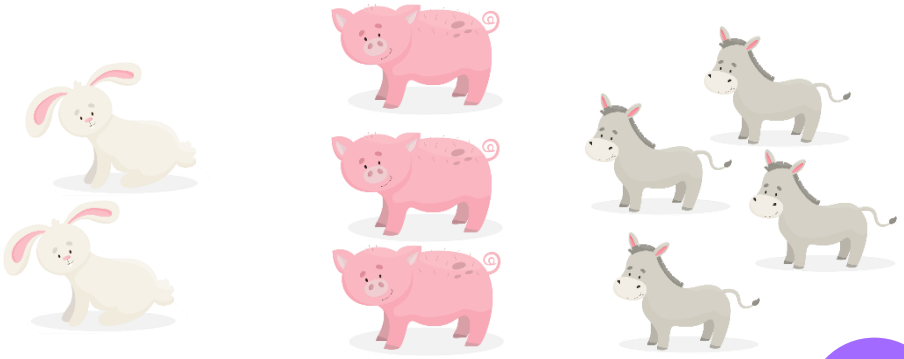

5
πέντε

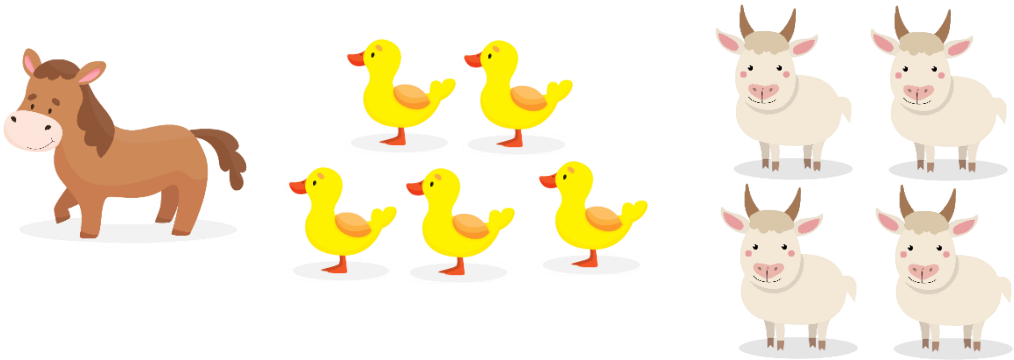

2
δύο

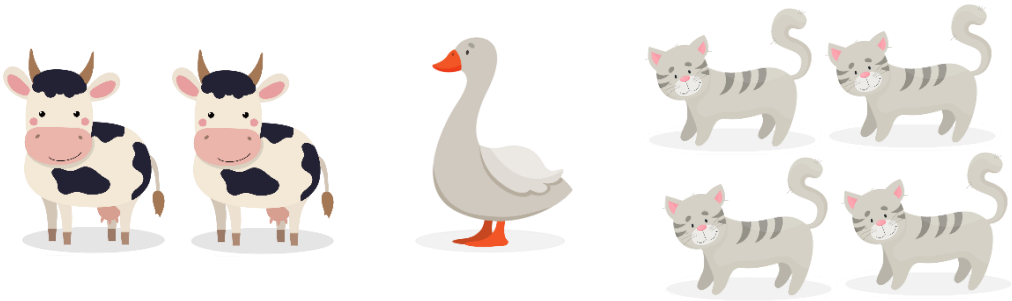

3
τρία

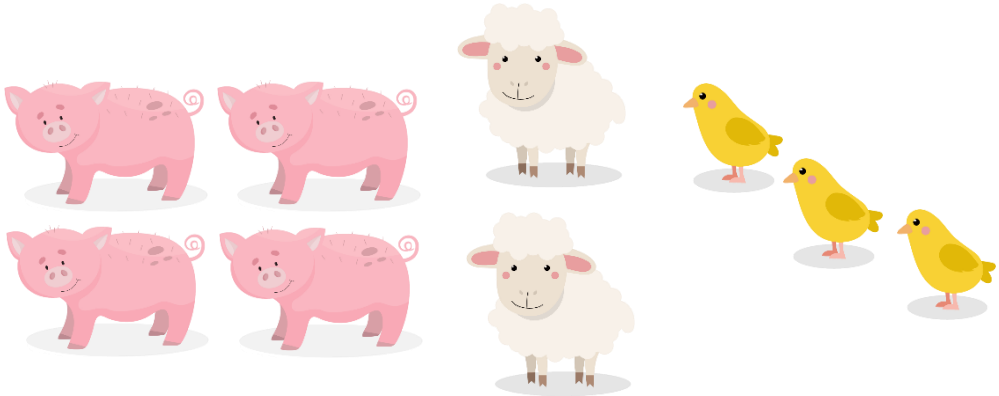

4
τέσσερα

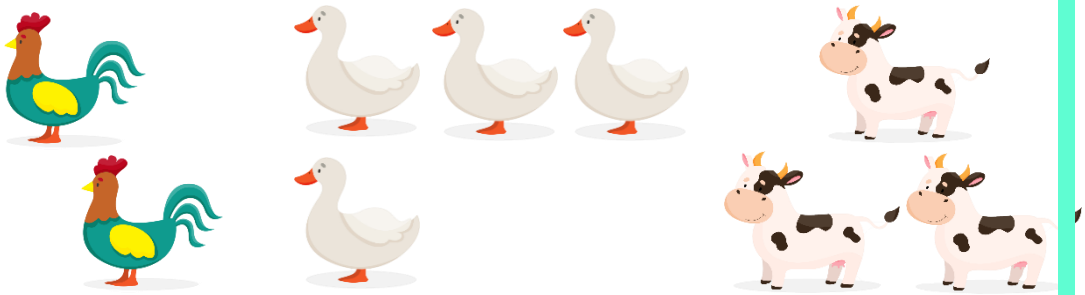

4. Να βάλεις σε κύκλο τον ορθό αριθμό ζώων όπως το παράδειγμα.

Παράδειγμα:

Να βάλεις σε κύκλο 3 γάτες.

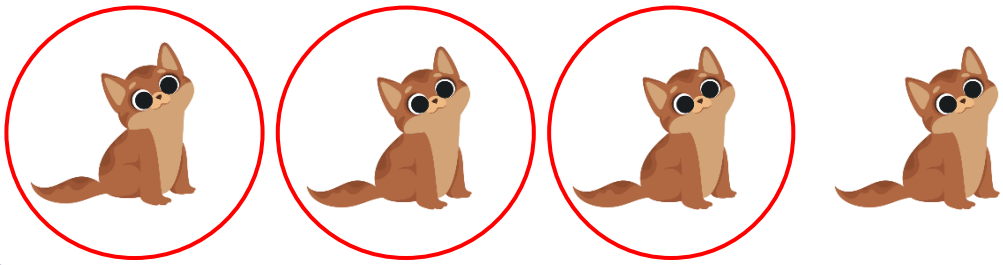

Να βάλεις σε κύκλο 4 βατράχους.

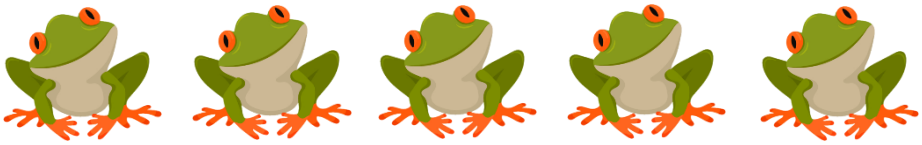

Να βάλεις σε κύκλο 2 χελώνες.

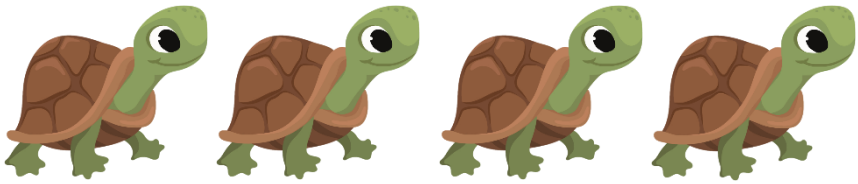

Να βάλεις σε κύκλο 1 σκύλο.

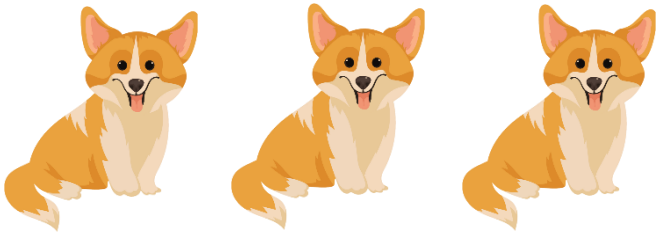

Να βάλεις σε κύκλο 3 λαγούς.

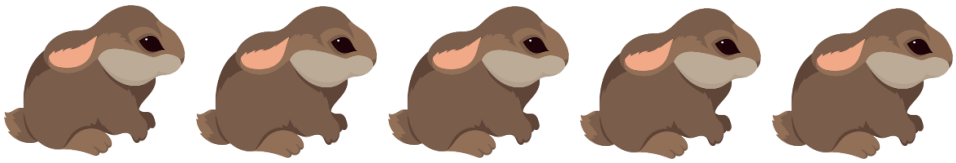

5.

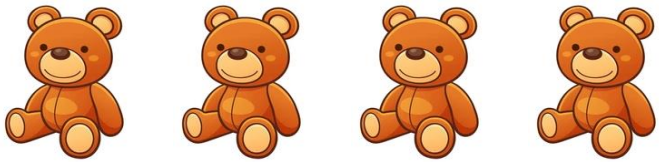

Να βάλεις σε κύκλο τον ορθό αριθμό.

Παράδειγμα:

1 2 3 4 5

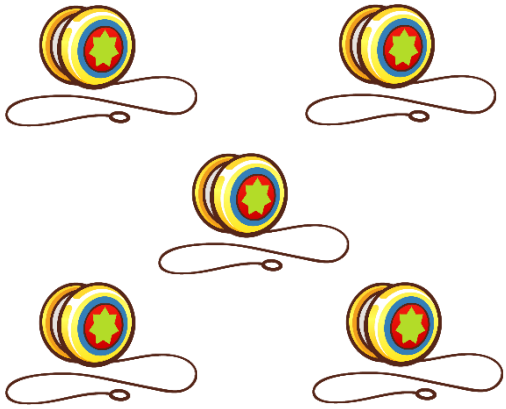 1 2 3 4 5	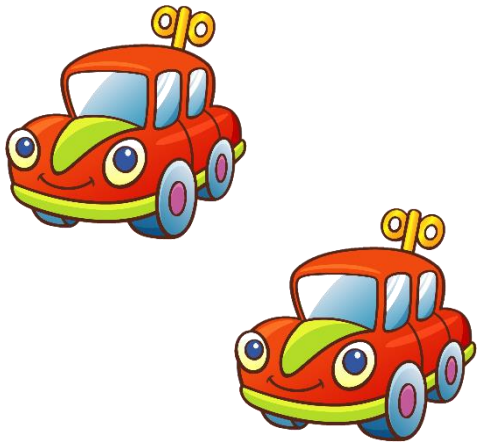 1 2 3 4 5
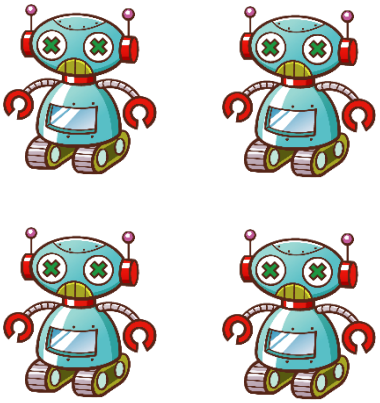 1 2 3 4 5	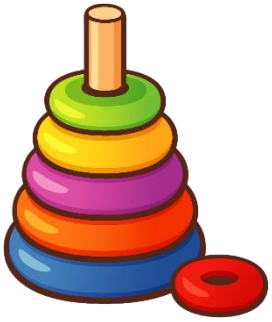 1 2 3 4 5

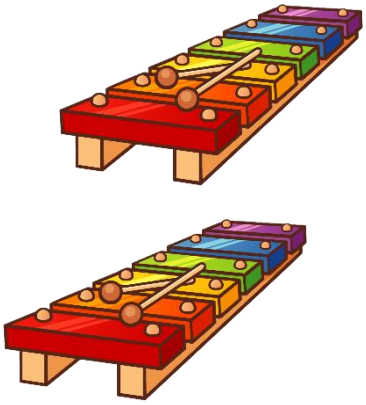

1 2 3 4 5

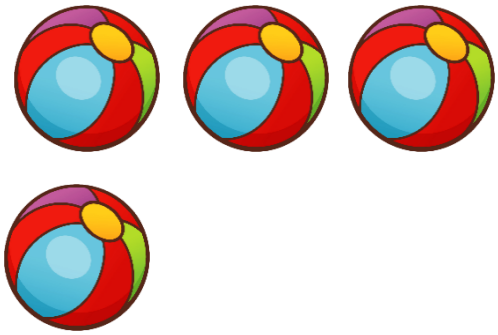

1 2 3 4 5

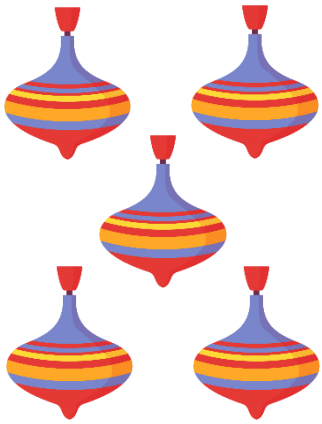

1 2 3 4 5

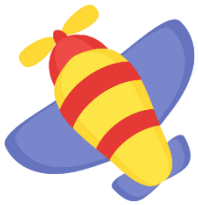

1 2 3 4 5

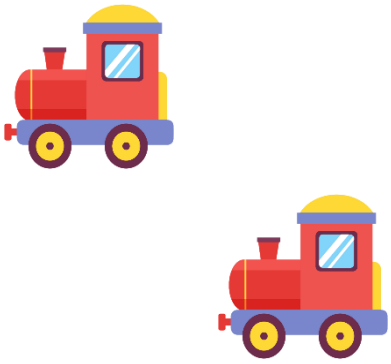

1 2 3 4 5

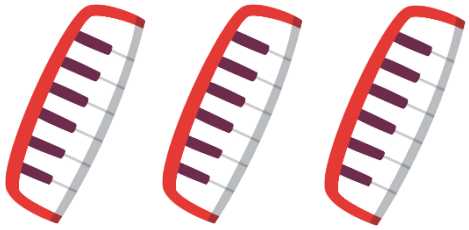

1 2 3 4 5

6. Να σχεδιάσεις τόσα μπαλόνια όσα δείχνει ο αριθμός.

Παράδειγμα:

4

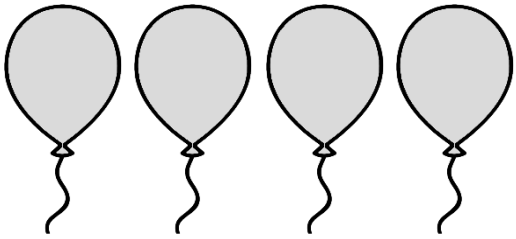

3	
5	
2	
3	
1	

7. Πόσα φρούτα υπάρχουν σε κάθε κουτί;

Παράδειγμα:

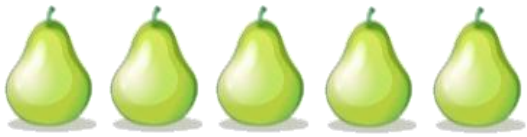

5

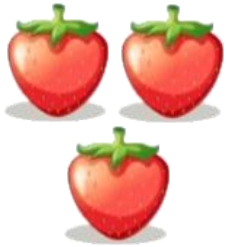

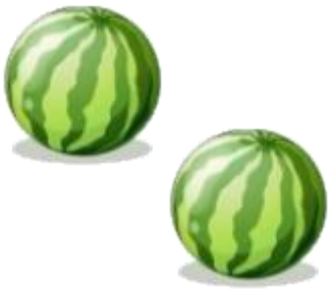

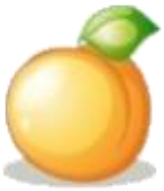

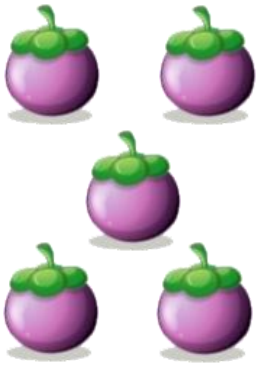

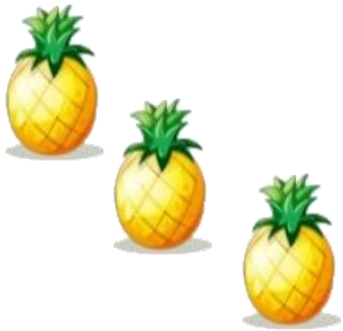

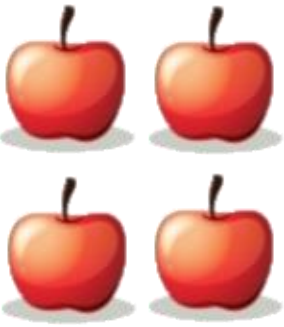

8. Να γράψεις τον αριθμό των κουκκίδων.

Παράδειγμα:

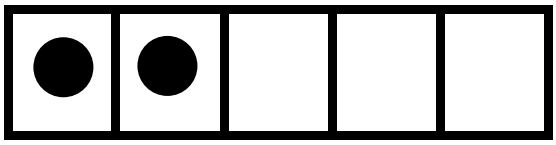

2

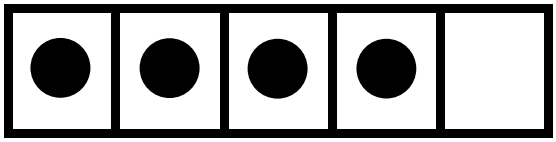

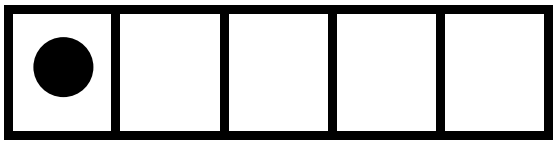

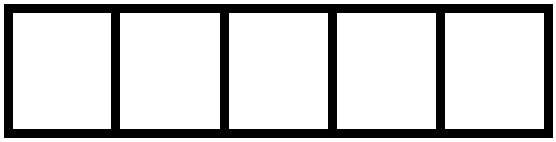

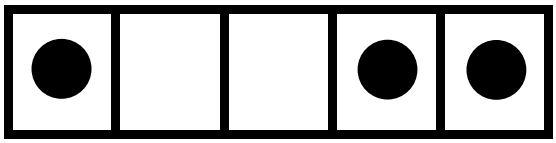

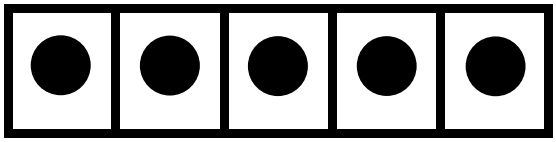

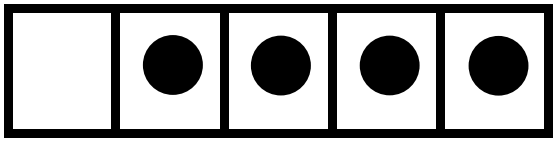

9.

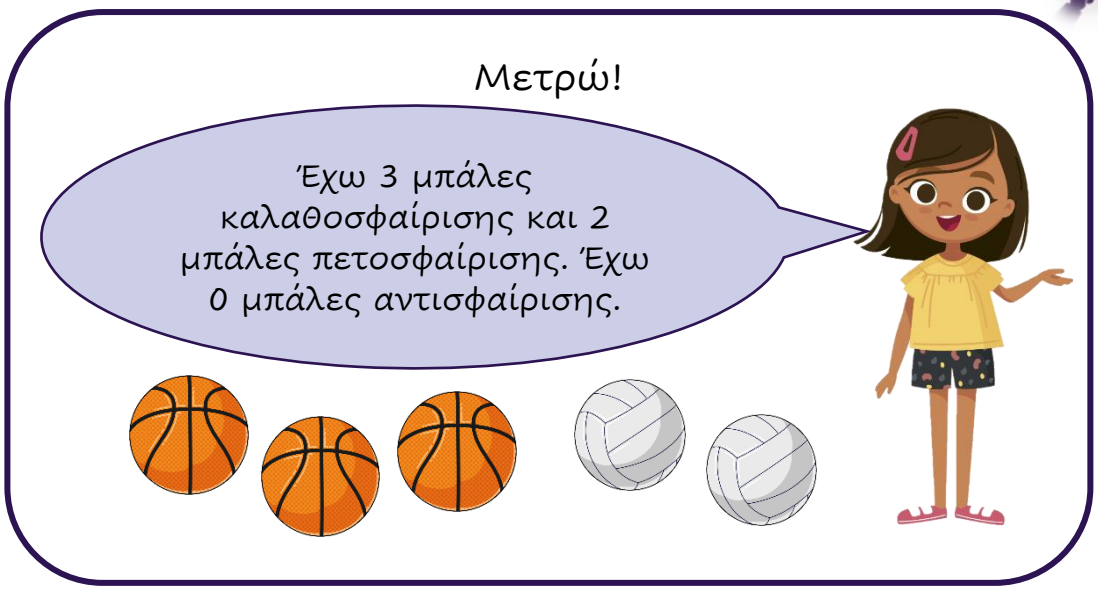

Να βάλεις σε κύκλο τον ορθό αριθμό για τις μπάλες της **αντισφαίρισης**.

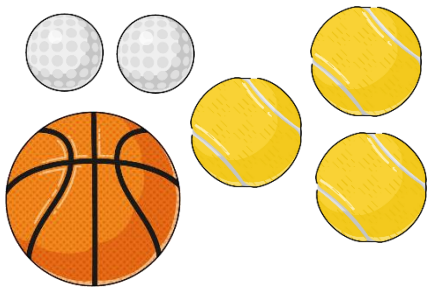 0 1 2 3 4 5	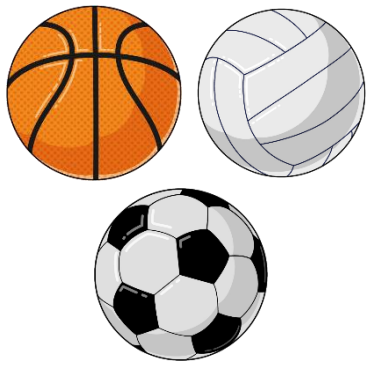 0 1 2 3 4 5
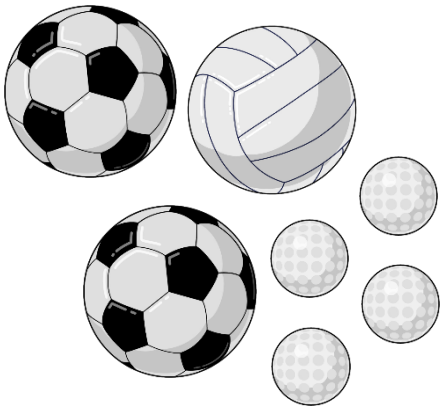 0 1 2 3 4 5	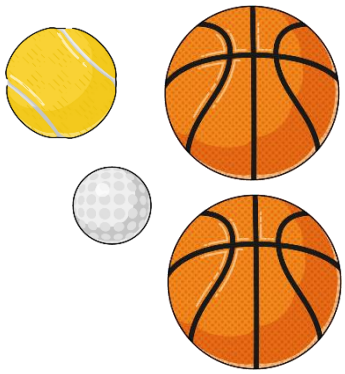 0 1 2 3 4 5

10. Να μετρήσεις και να γράψεις τον ορθό αριθμό.

Παράδειγμα:

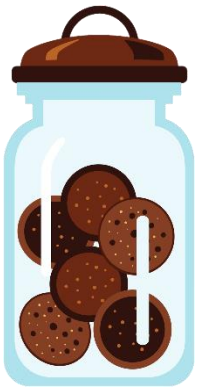

6

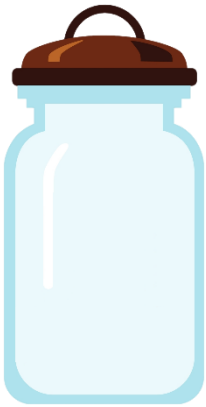

0

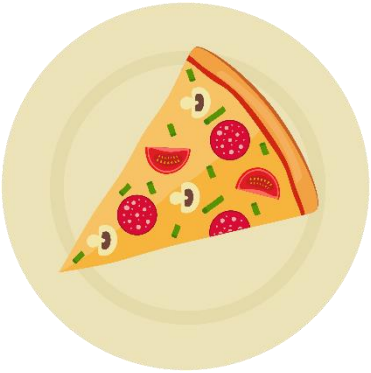

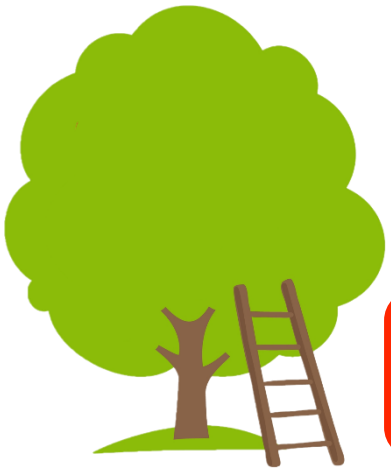

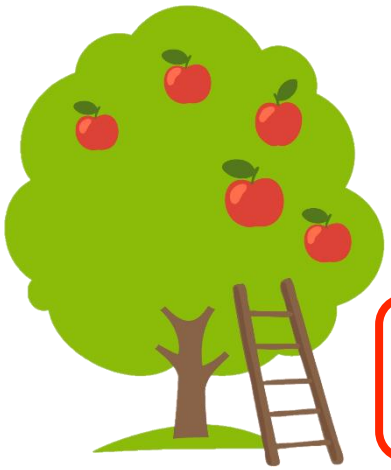

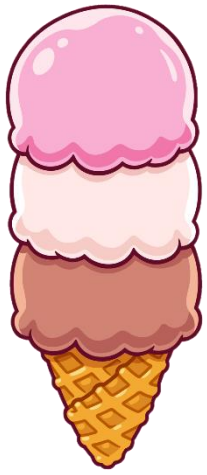

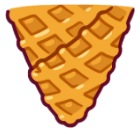

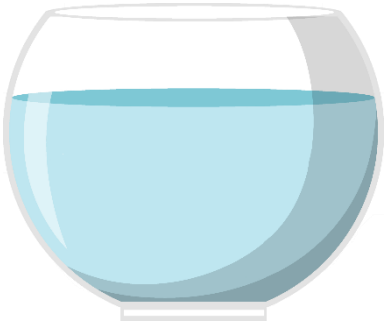

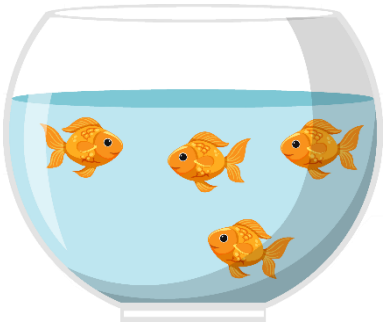

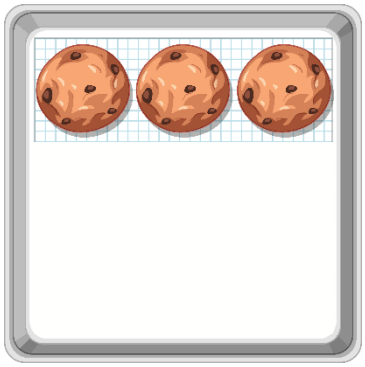

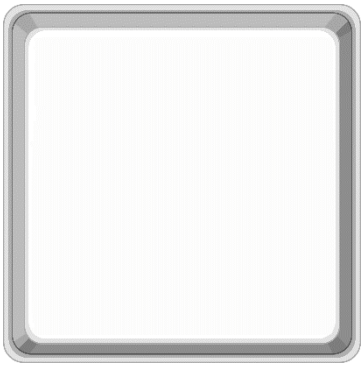

11.

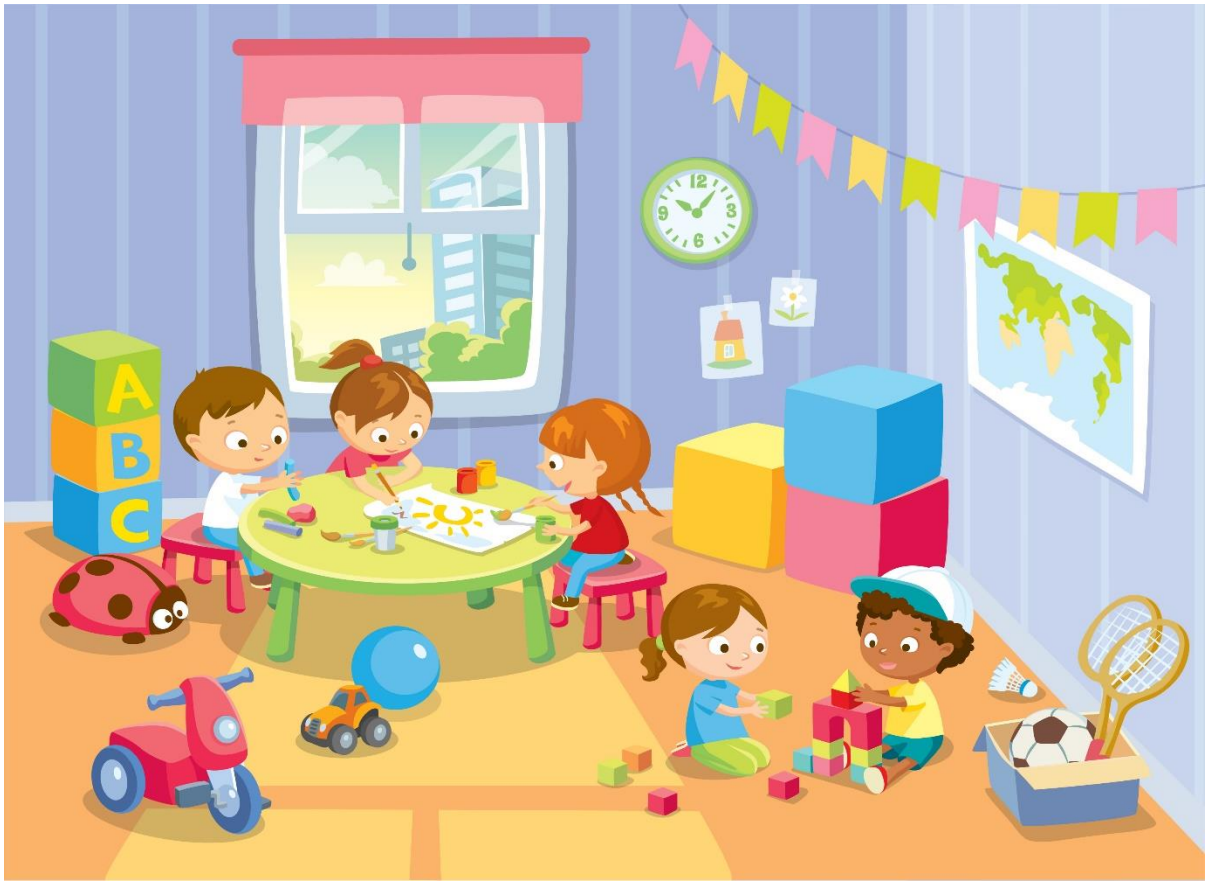

Πόσα παιδιά ζωγραφίζουν;

Πόσα παιδιά χτίζουν πύργο;

Πόσα παιδιά κάθονται γύρω από το τραπέζι;

Πόσα παιδιά βλέπεις στην εικόνα;

Πόσα παιδιά στέκονται;

12.

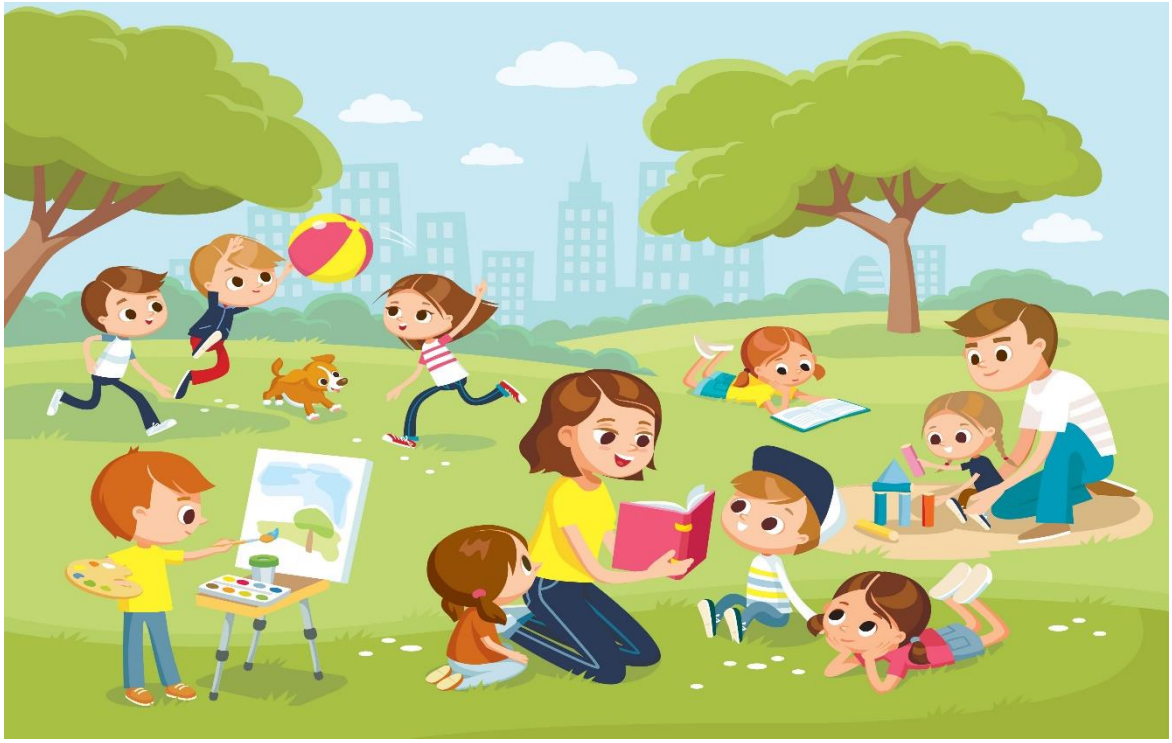

Πόσα παιδιά παίζουν με την μπάλα;

Πόσα παιδιά ακούνε το παραμύθι;

Πόσα παιδιά παίζουν αντισφαίριση;

Πόσα παιδιά ζωγραφίζουν;

Πόσα παιδιά διαβάζουν βιβλίο;

1. Πόσα αντικείμενα υπάρχουν σε κάθε ομάδα;

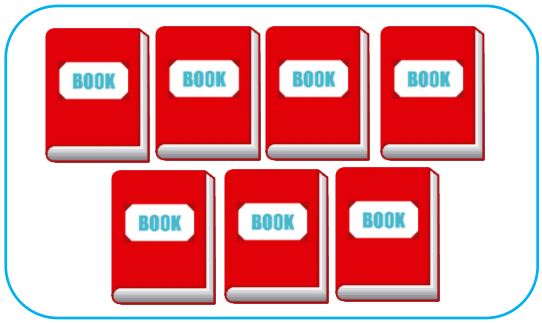

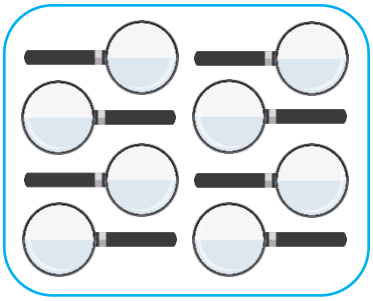

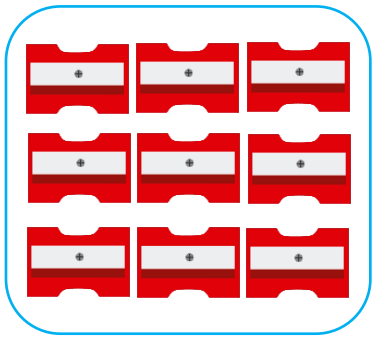

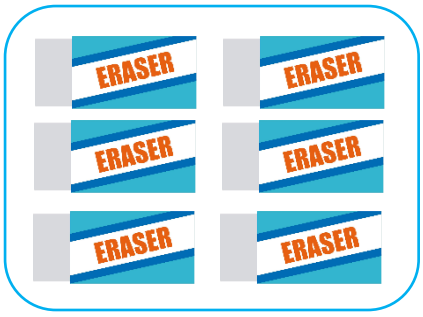

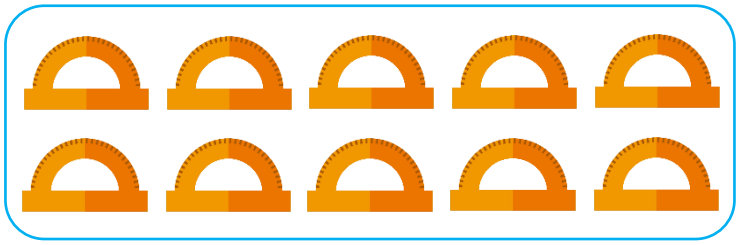

Μετρώ!

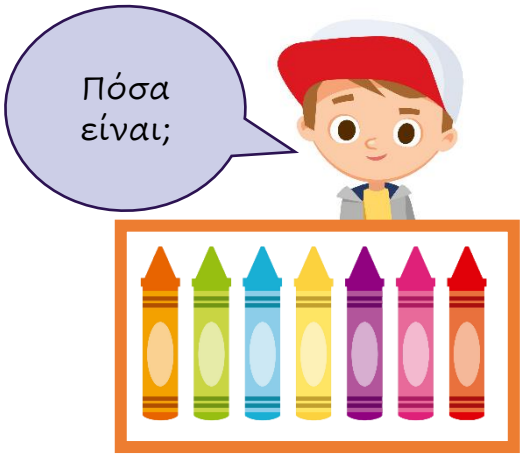

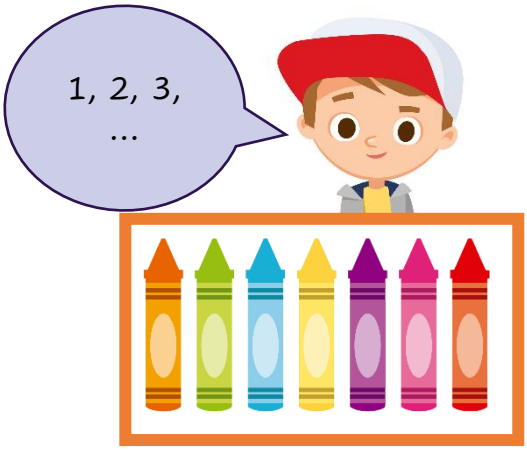

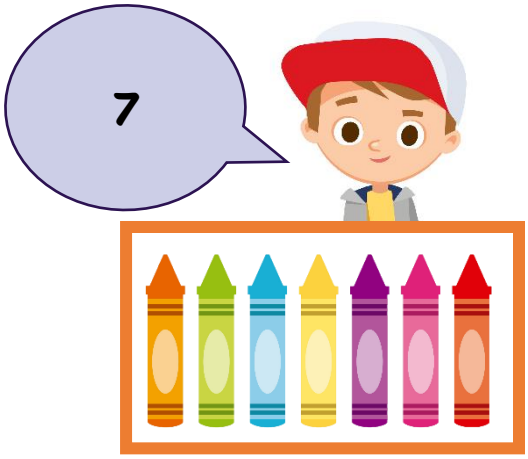

2.

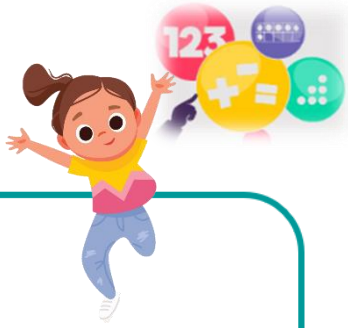

Να συμπληρώσεις όπως το παράδειγμα.

Παράδειγμα:

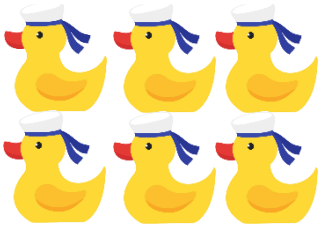

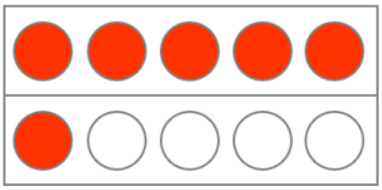

6 7 8 9 10

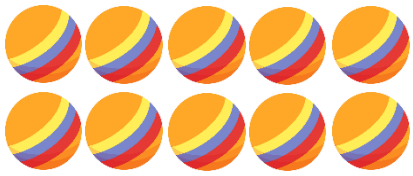

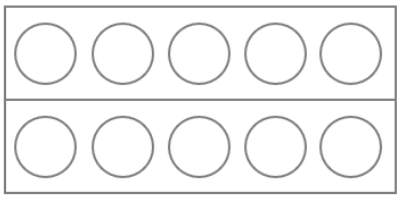

6 7 8 9 10

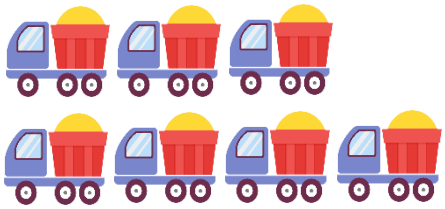

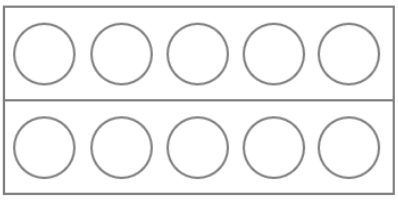

6 7 8 9 10

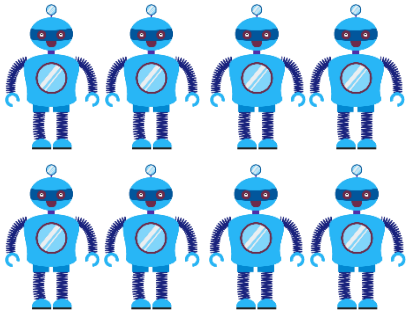

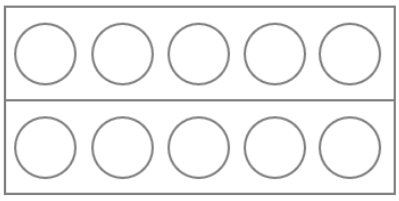

6 7 8 9 10

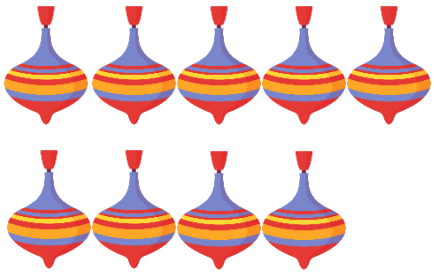

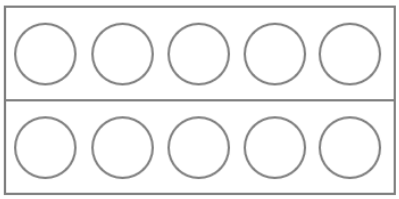

6 7 8 9 10

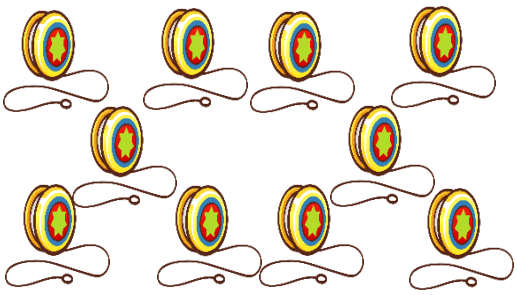

6 7 8 9 10

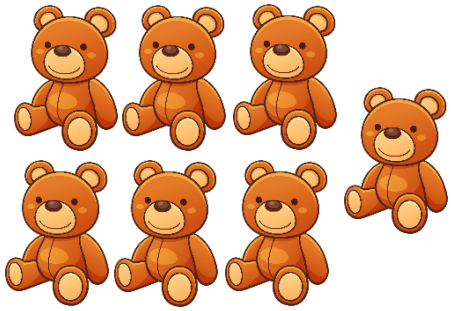

6 7 8 9 10

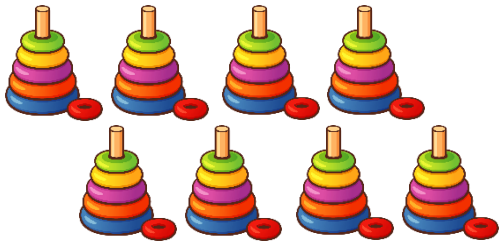

6 7 8 9 10

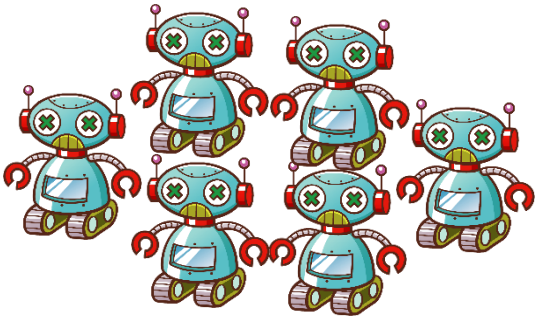

6 7 8 9 10

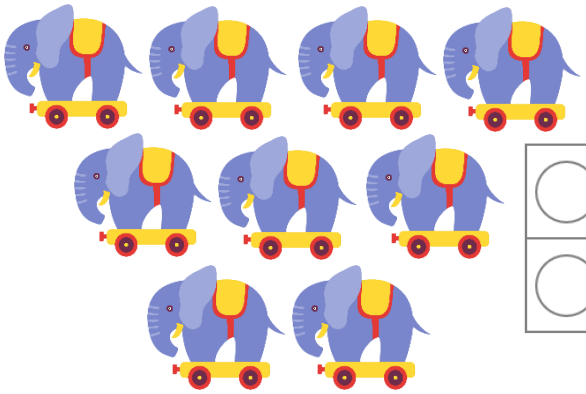

6 7 8 9 10

3.

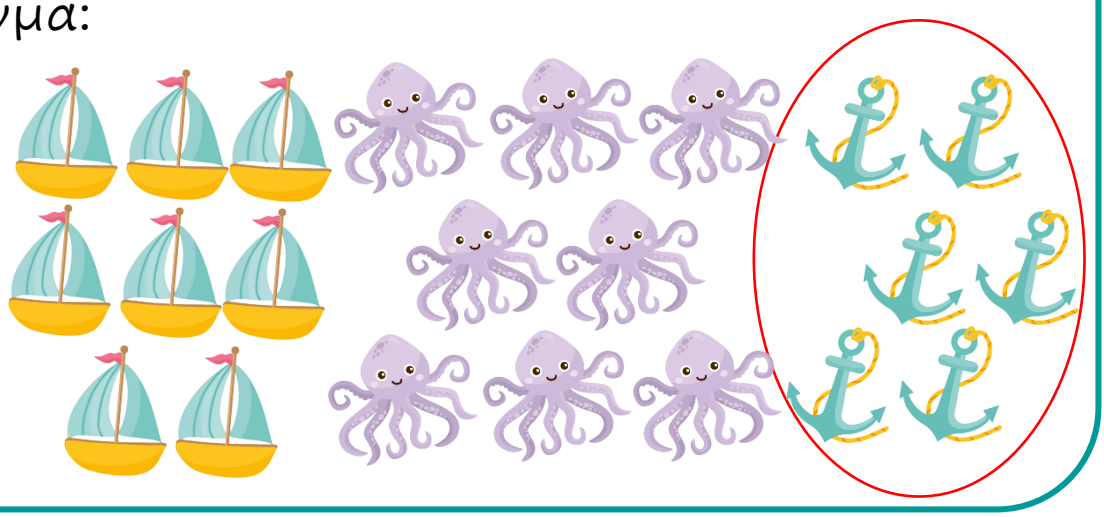

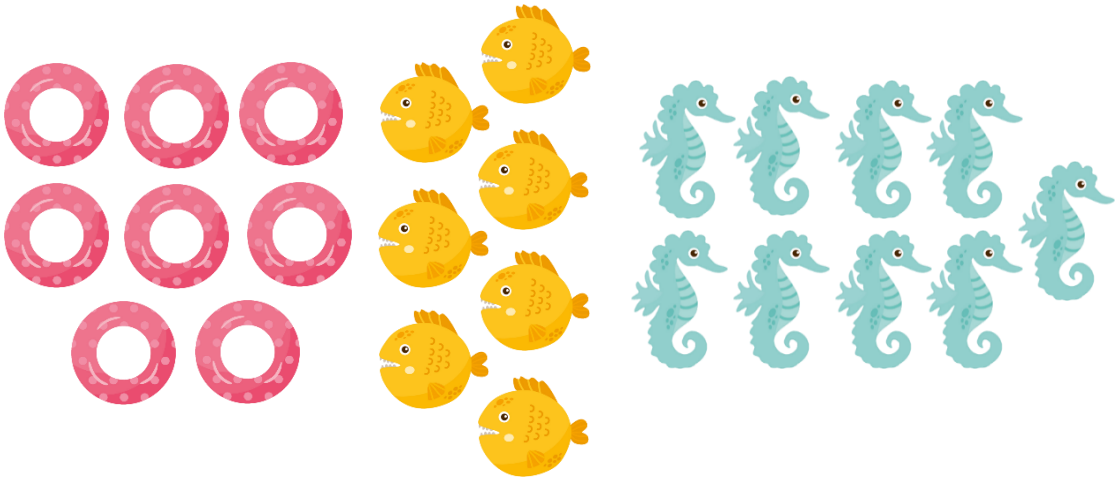

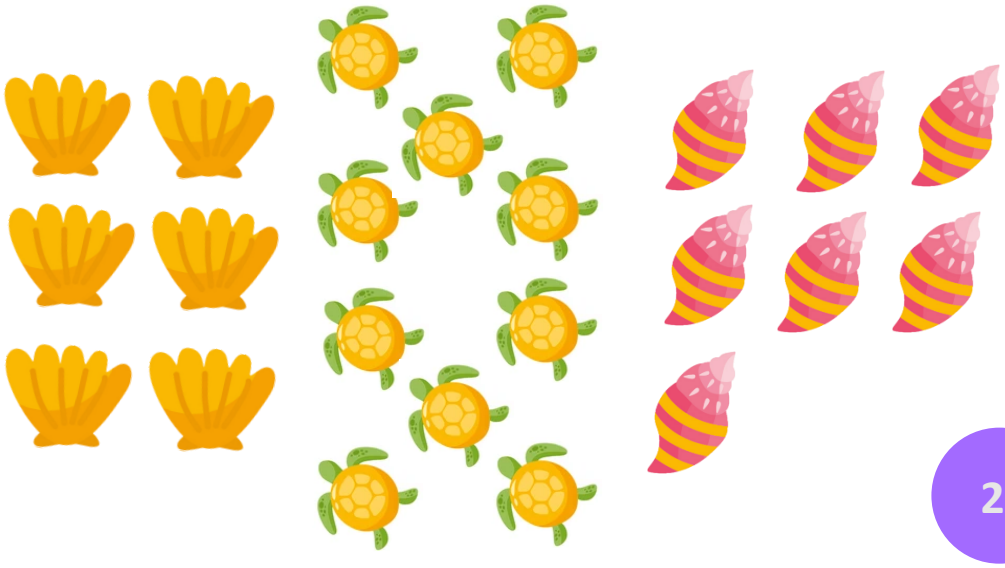

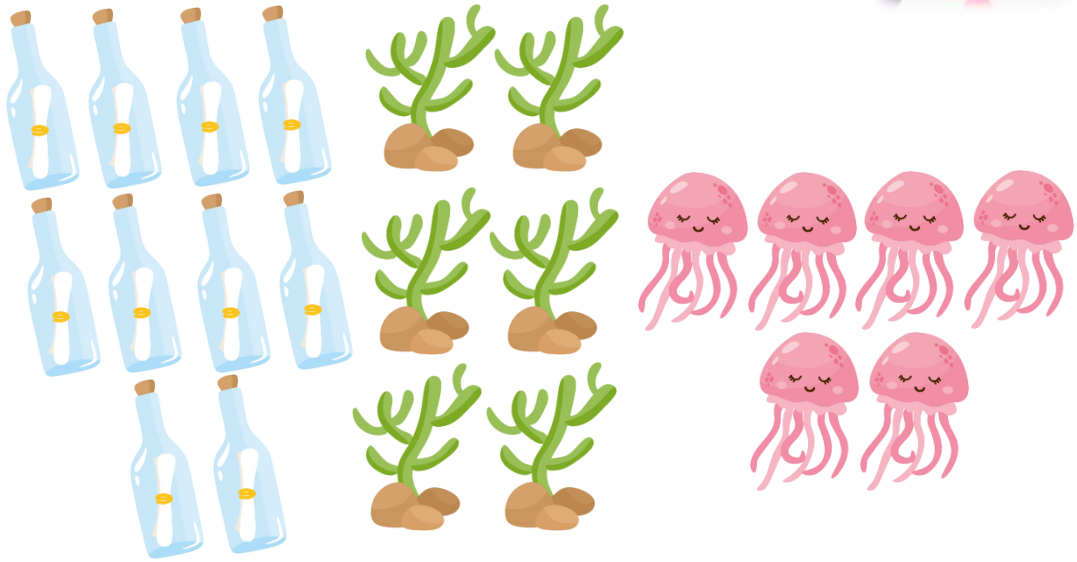

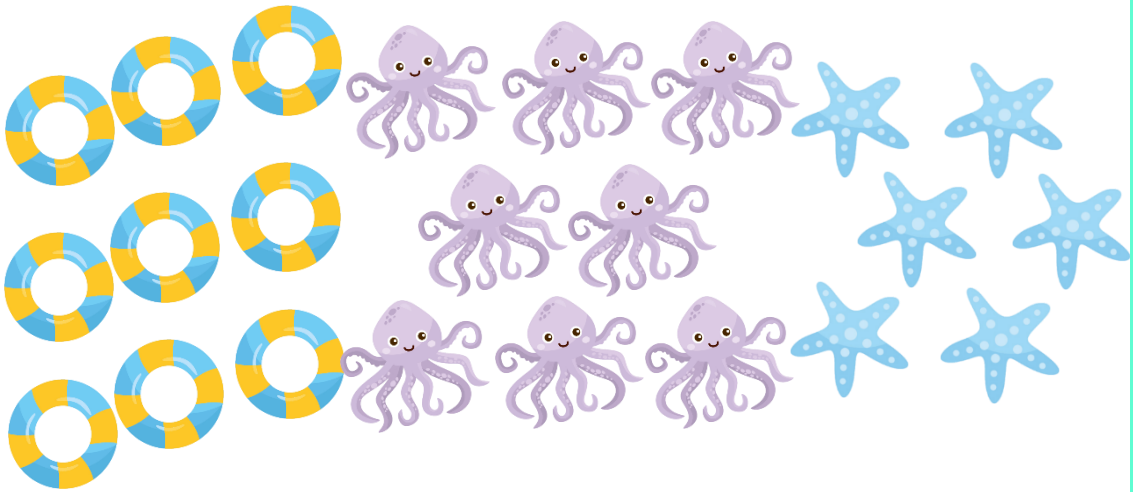

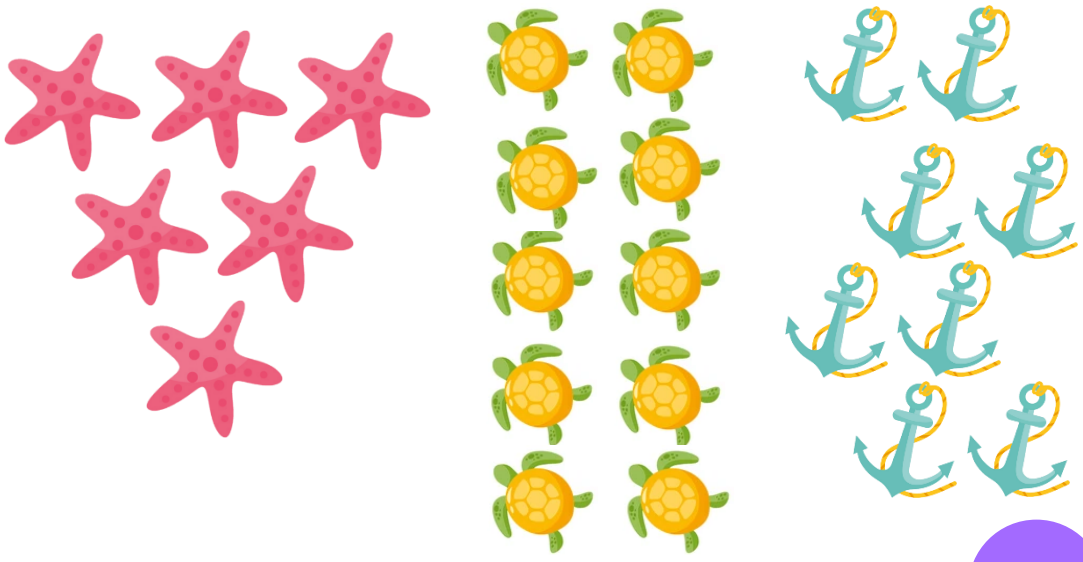

Να βάλεις σε κύκλο την ορθή ομάδα όπως το παράδειγμα.

Παράδειγμα:

6
έξι

9
εννέα

7
εφτά

10
δέκα

8
οχτώ

6
έξι

4. Να βάλεις σε κύκλο τον ορθό αριθμό ζώων .

Παράδειγμα:

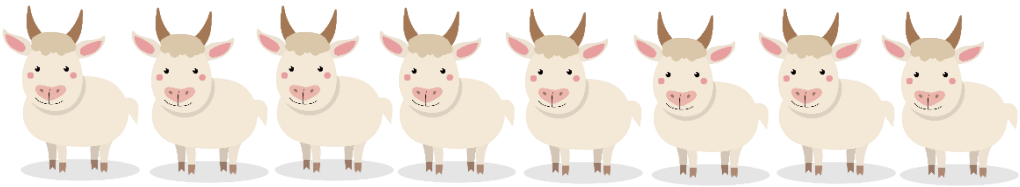

6 7 8 9 10

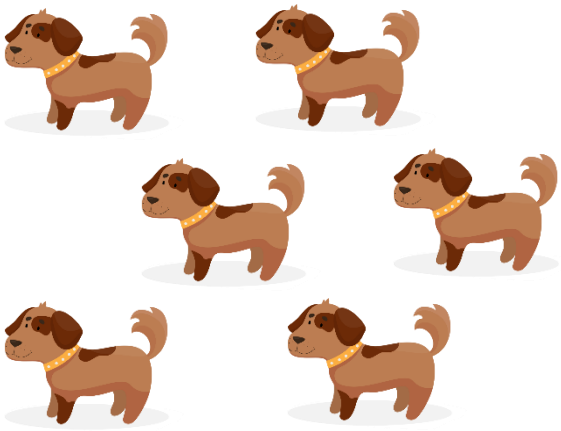

6 7 8 9 10

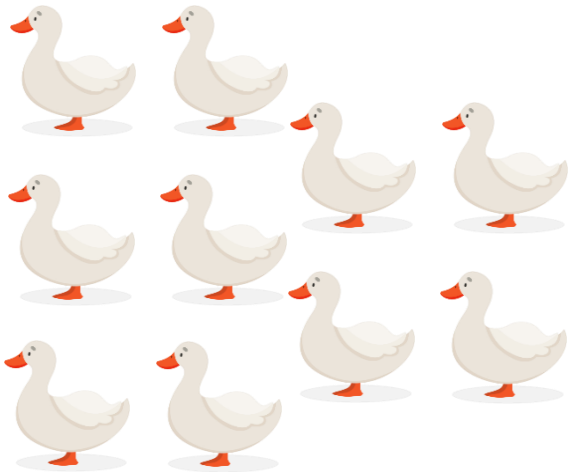

6 7 8 9 10

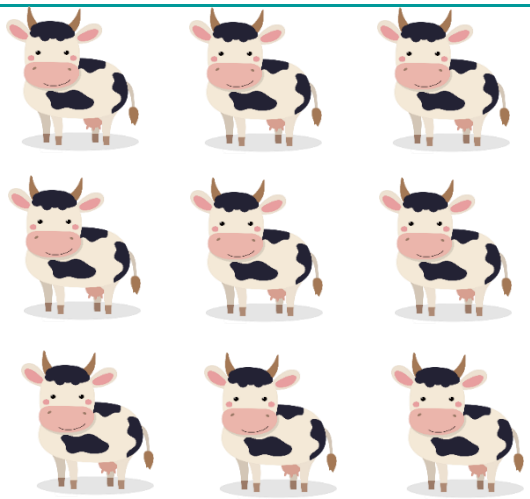

6 7 8 9 10

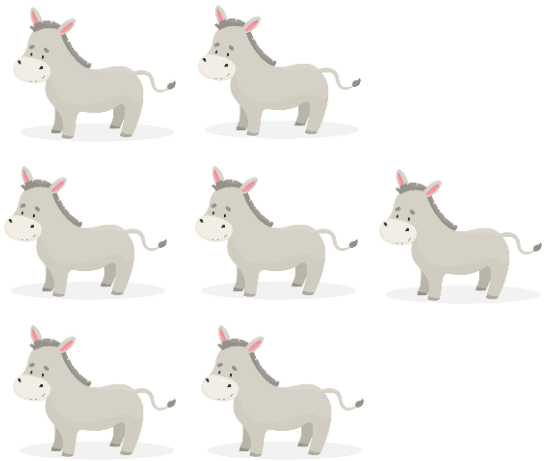

6 7 8 9 10

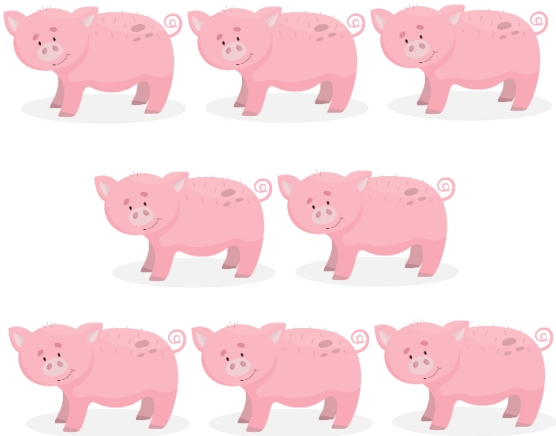

6 7 8 9 10

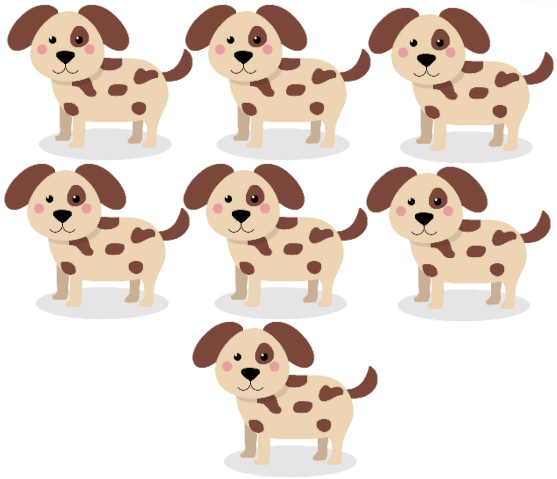

6 7 8 9 10

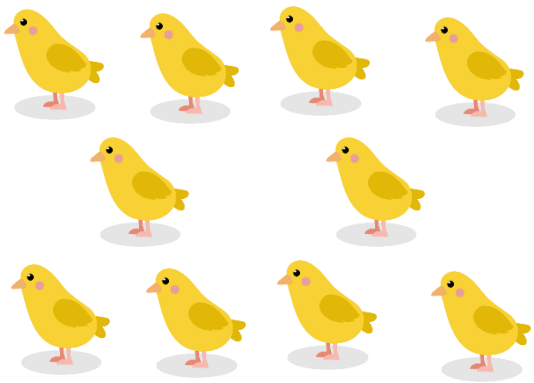

6 7 8 9 10

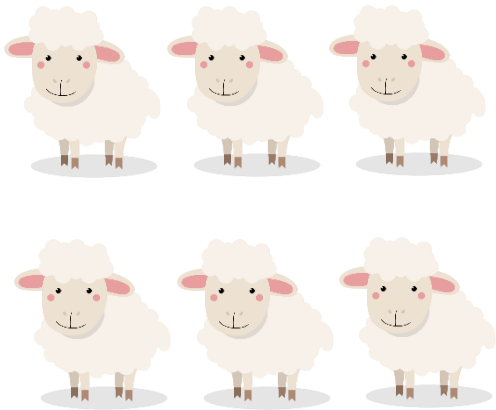

6 7 8 9 10

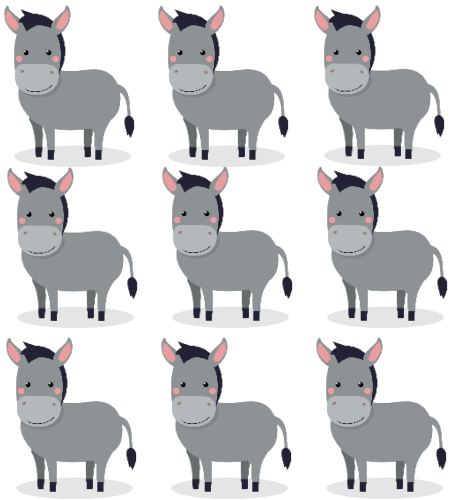

6 7 8 9 10

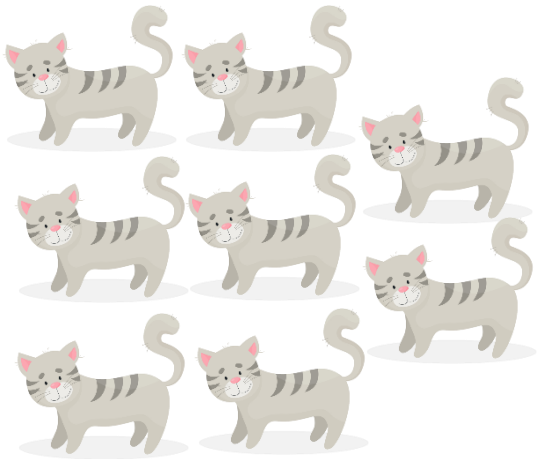

6 7 8 9 10

5. Να σχεδιάσεις τόσα μήλα όσα δείχνει ο αριθμός.

Παράδειγμα:

8 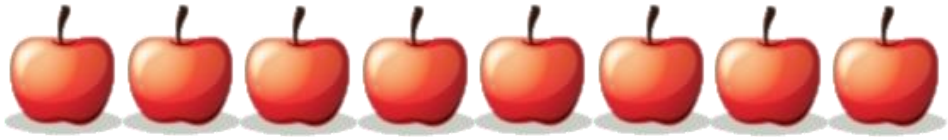

10	
7	
9	
8	
6	

6. Πόσοι δεινόσαυροι υπάρχουν σε κάθε κουτί;

Παράδειγμα:

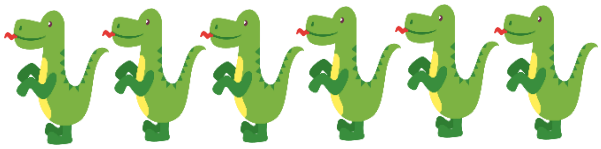

6

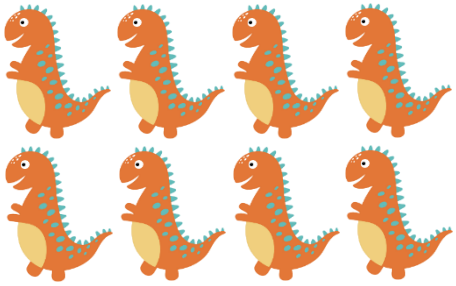

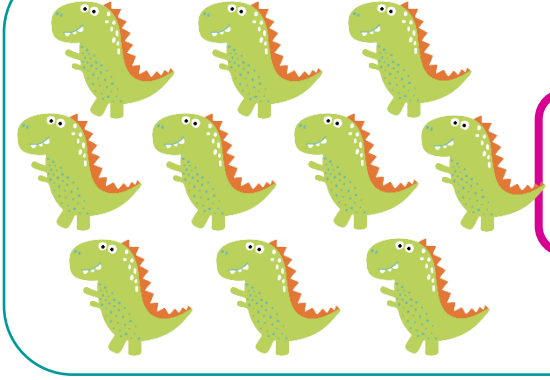

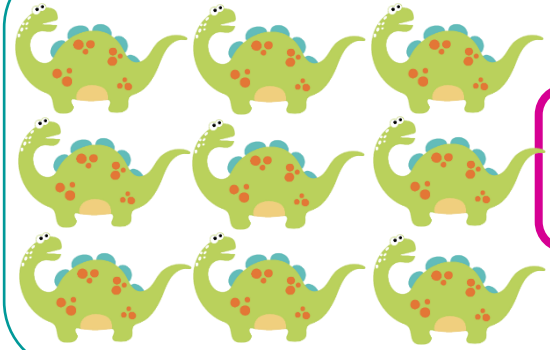

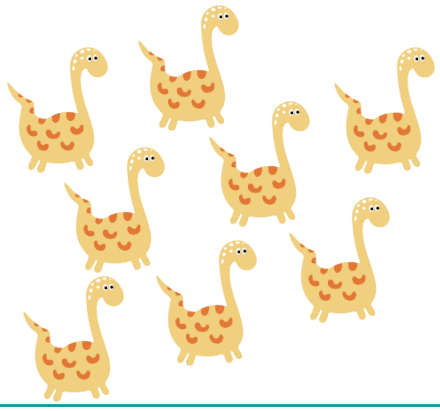

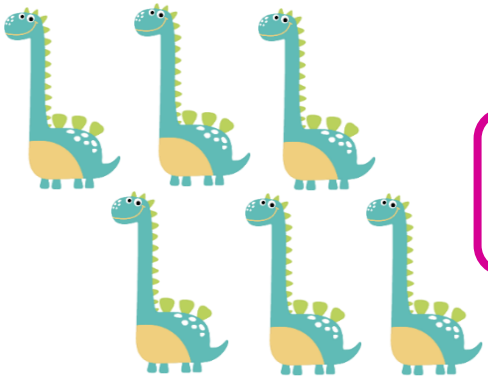

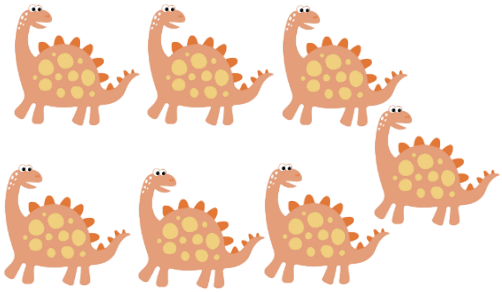

7.

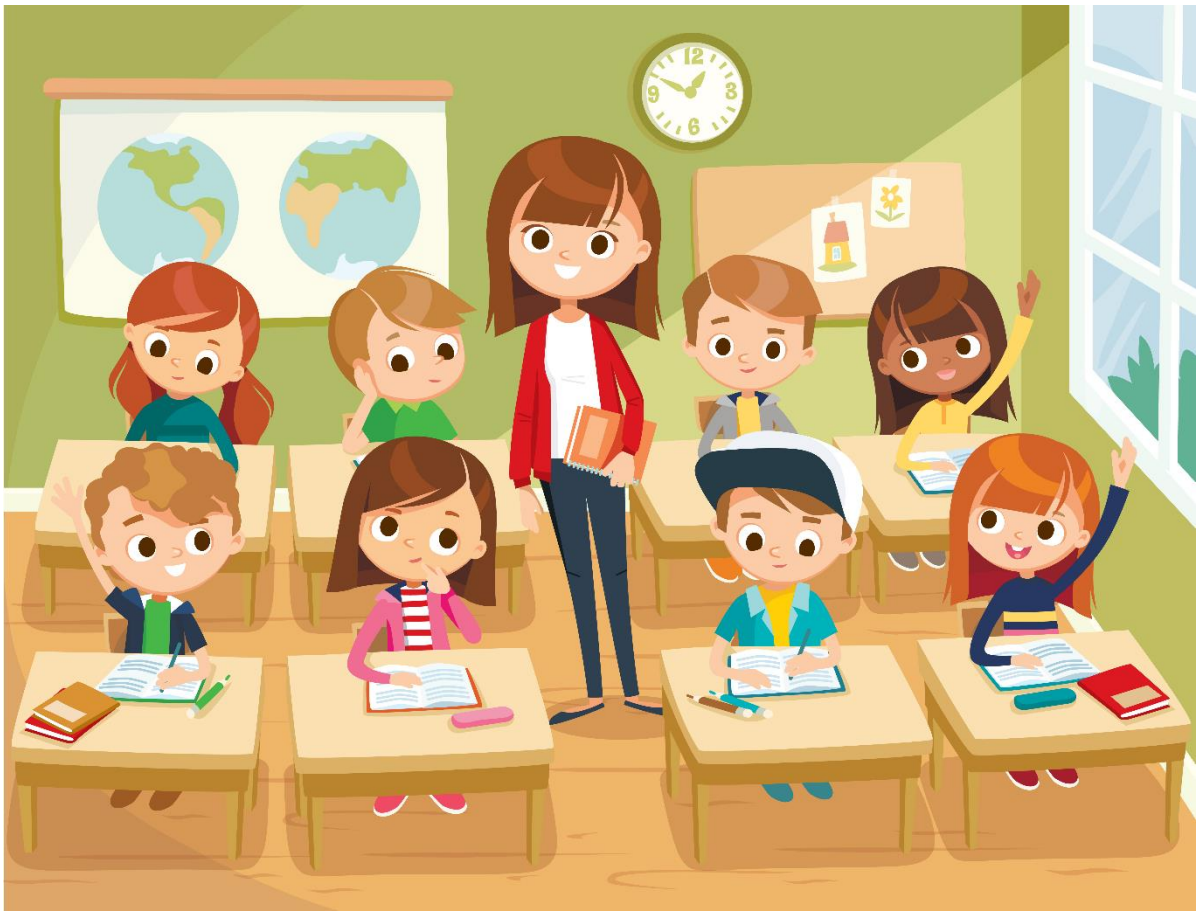

Πόσα παιδιά βλέπεις στην εικόνα;

Πόσα παιδιά φοράνε καπέλο;

Πόσα παιδιά έχουν κόκκινα μαλλιά;

Πόσα παιδιά δεν σηκώνουν το χέρι τους;

8.

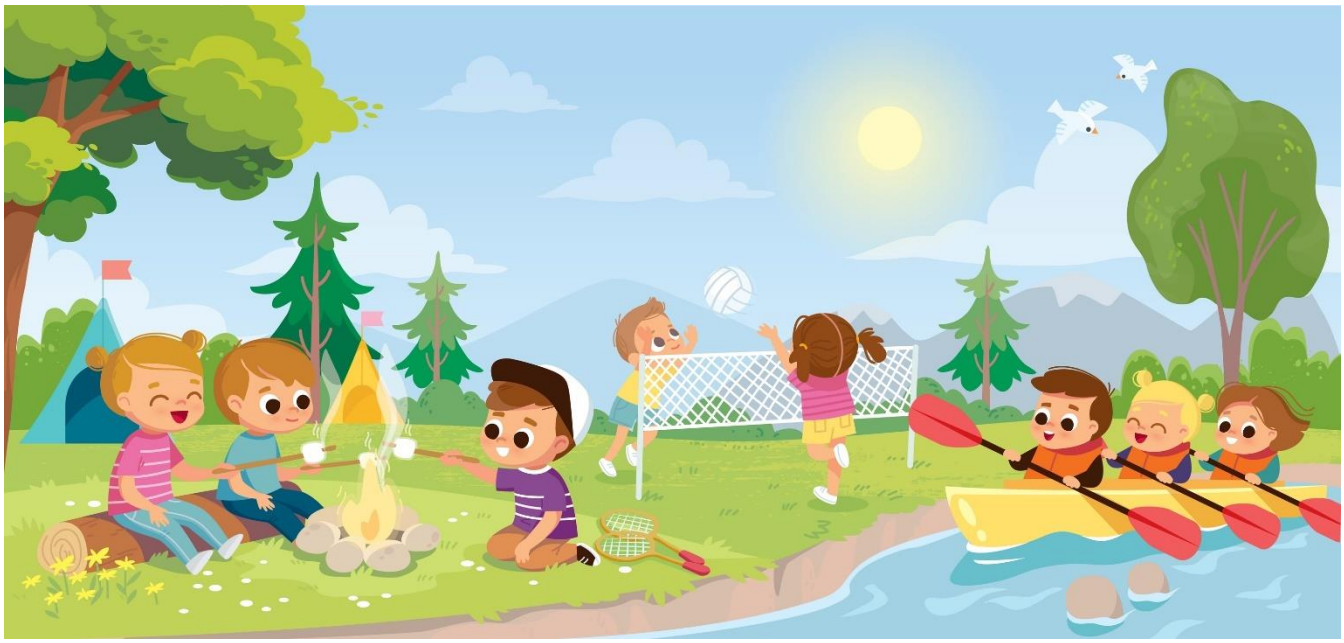

Πόσα παιδιά παίζουν με την μπάλα;

Πόσα παιδιά μαγειρεύουν;

Πόσα παιδιά κάνουν κουπί;

Πόσα παιδιά βλέπεις στην εικόνα;

9. Να γράψεις τον αριθμό των κουκκίδων.

Παράδειγμα:

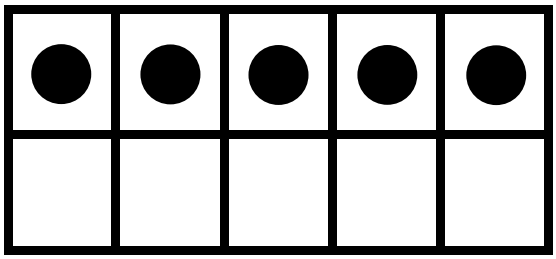

5

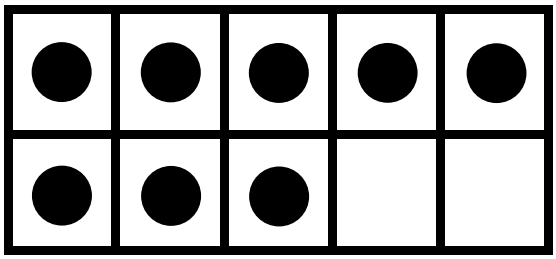

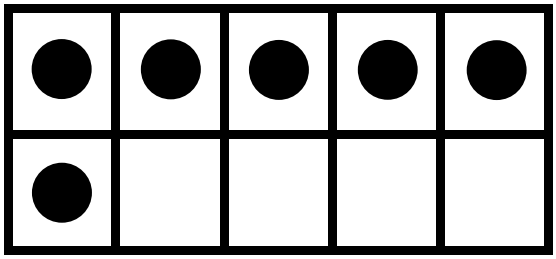

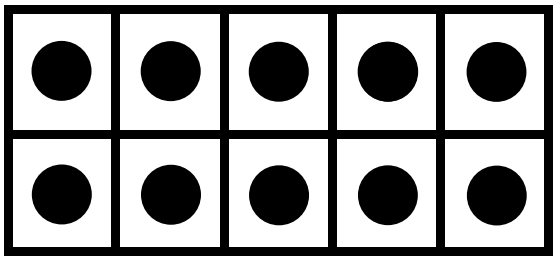

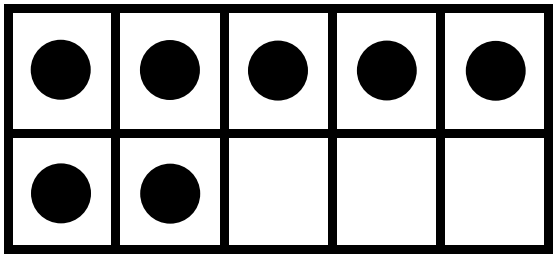

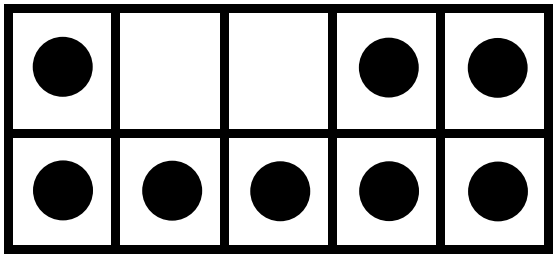

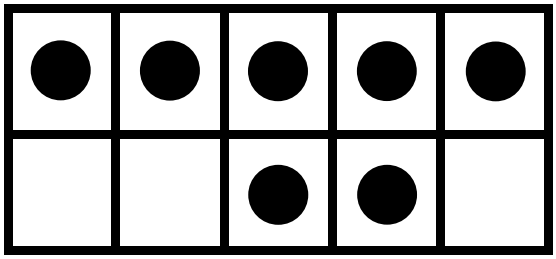

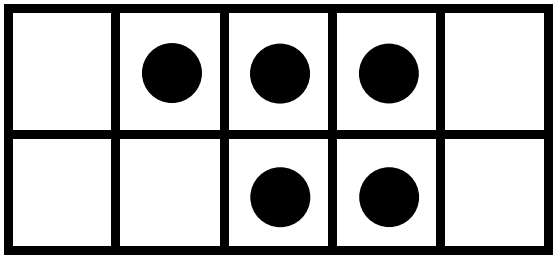