1.

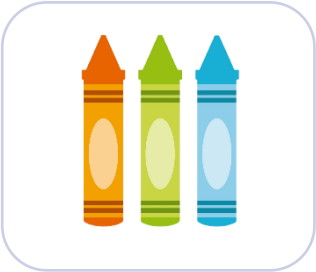

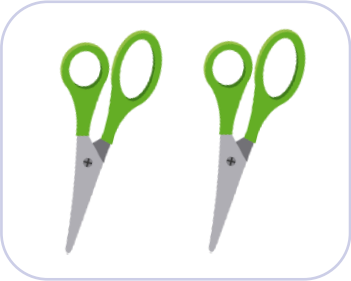

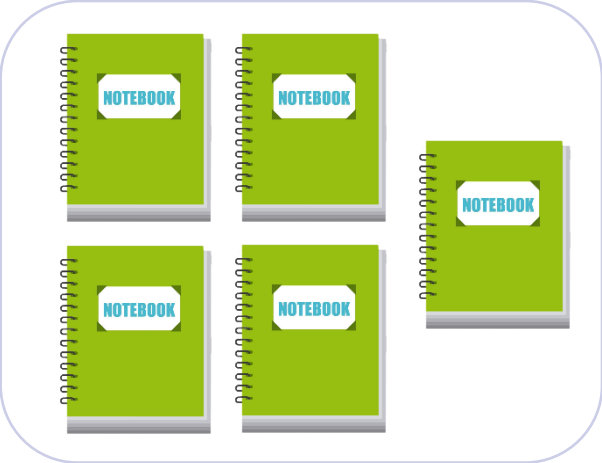

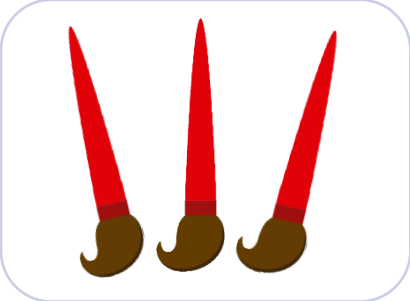

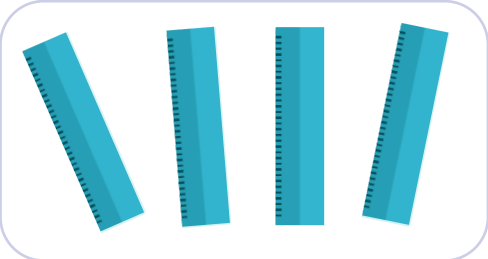

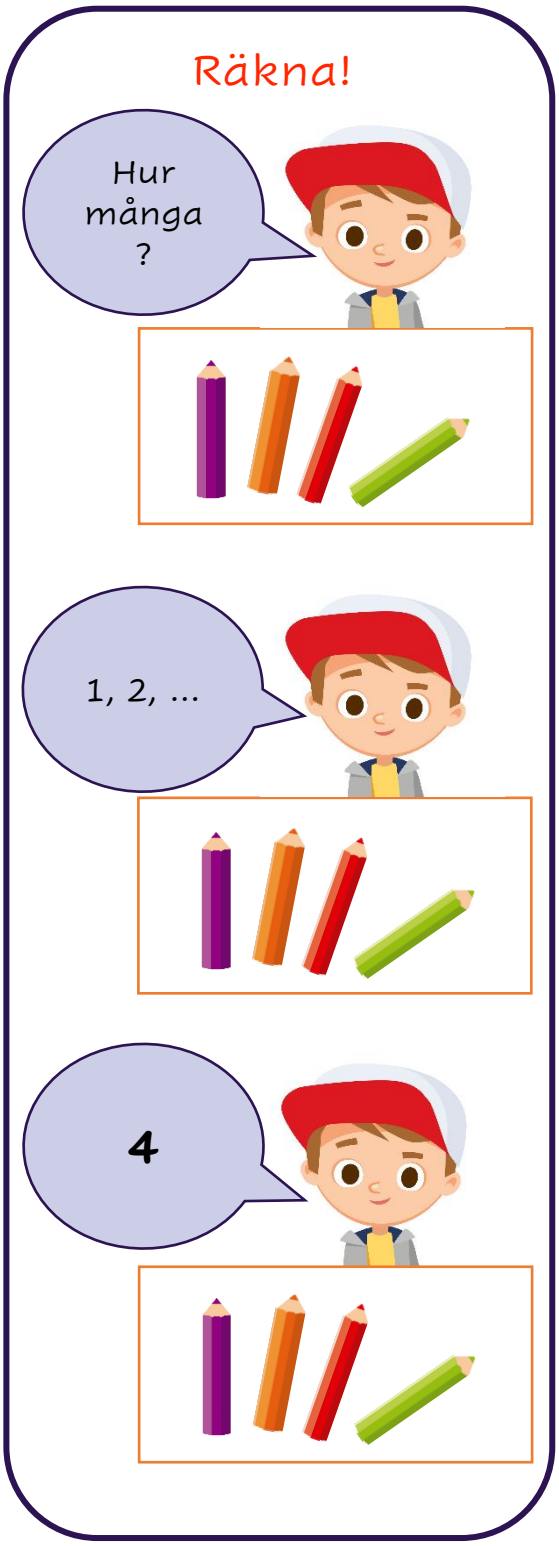

Hur många finns det i varje grupp?

Co-funded by the European Union
Erasmus+
Enriching lives, opening minds.

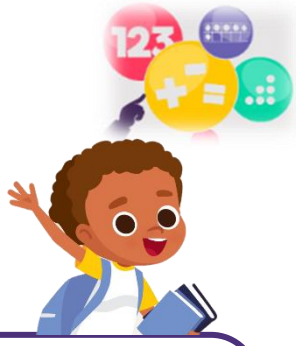

2. Hur många finns det i varje grupp?

Exempel:

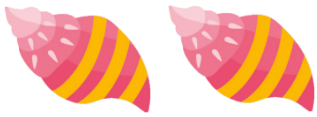

1 2 3 4 5

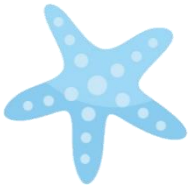

1 2 3 4 5

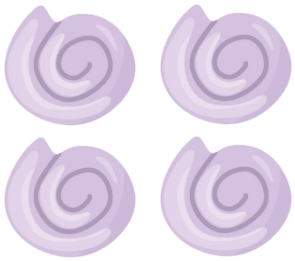

1 2 3 4 5

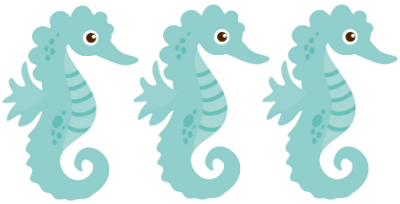

1 2 3 4 5

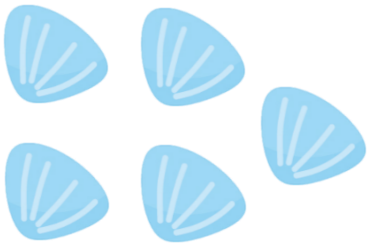

1 2 3 4 5

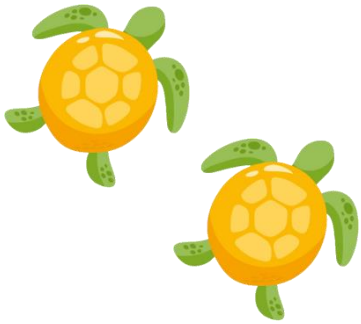

1 2 3 4 5

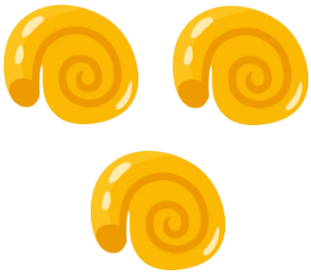

1 2 3 4 5

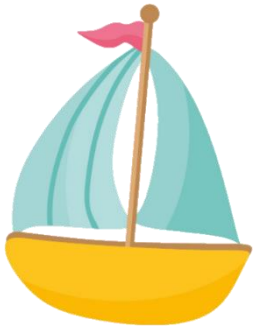

1 2 3 4 5

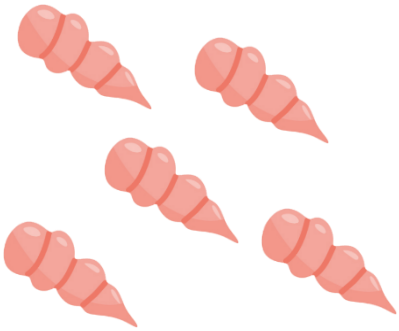

1 2 3 4 5

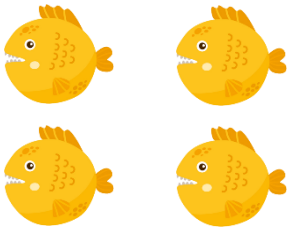

1 2 3 4 5

3.

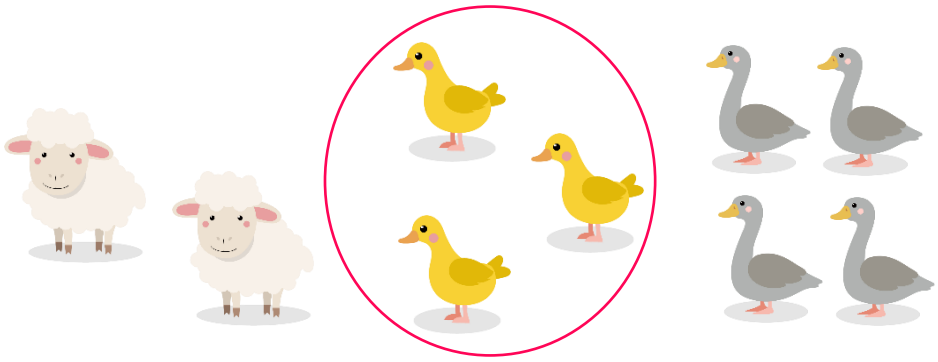

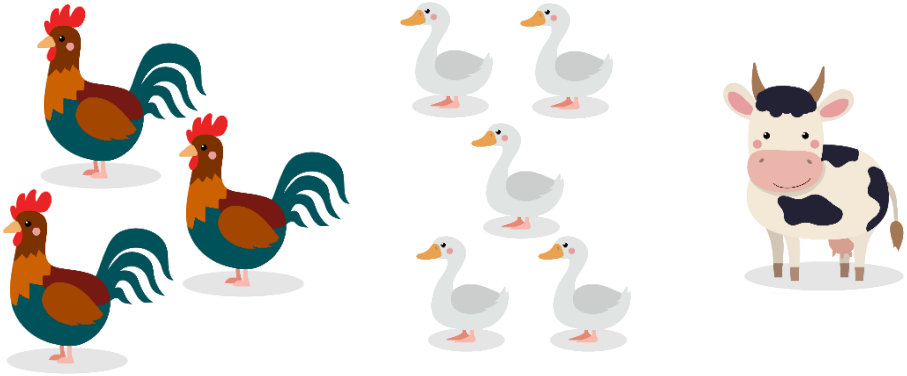

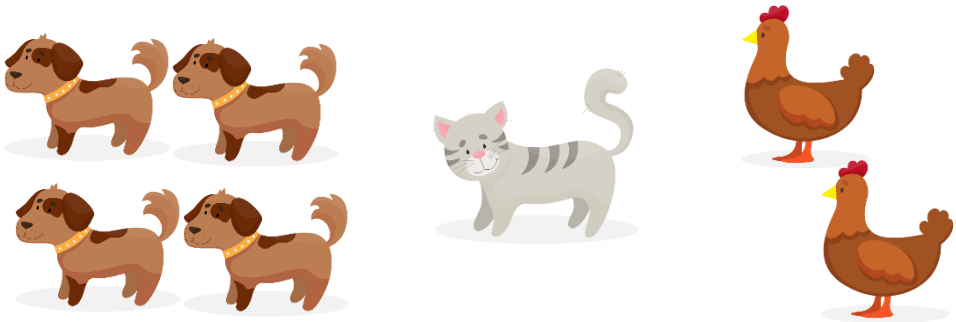

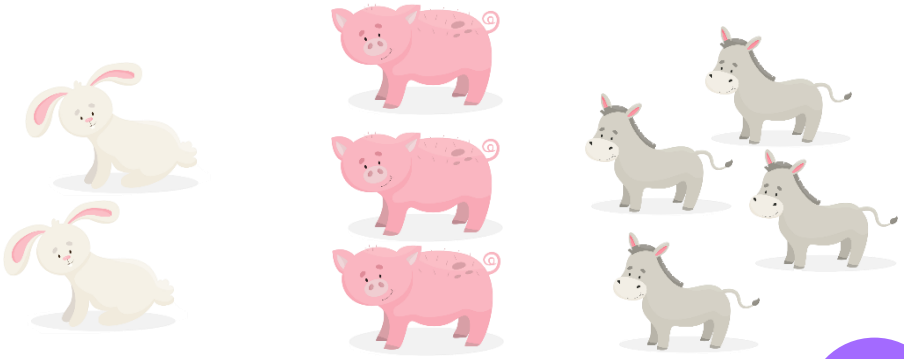

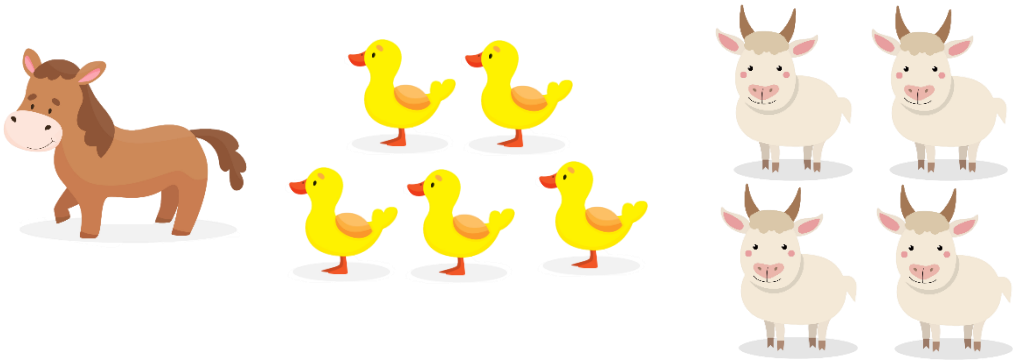

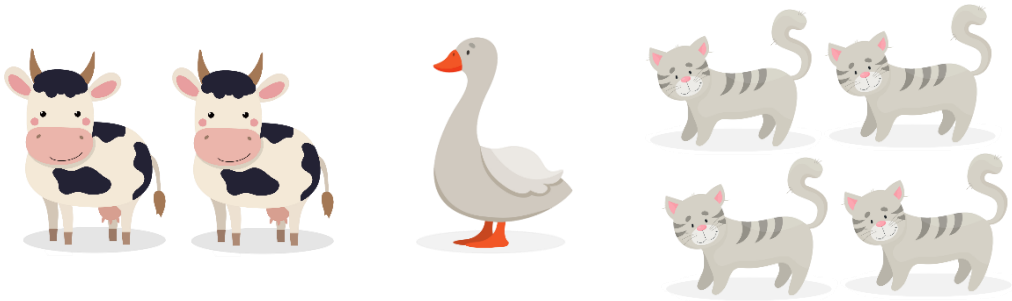

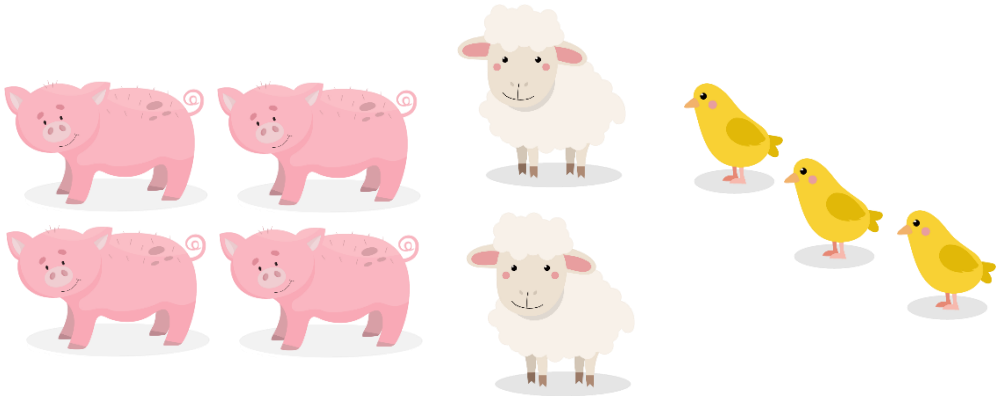

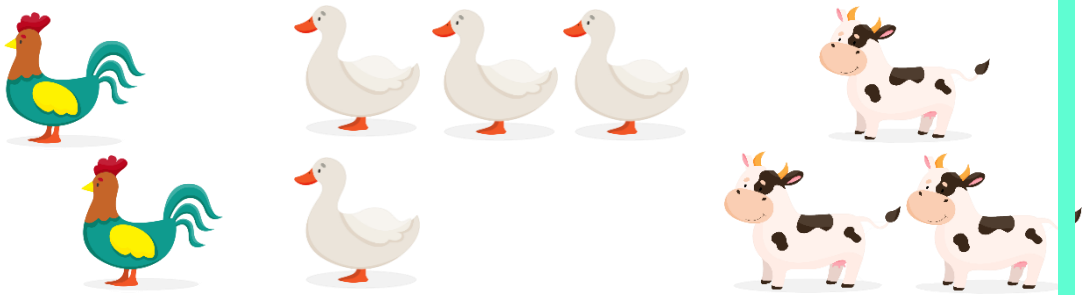

Ringa in rätt grupp.

Exempel:

3

tre

1

ett

4

fyra

2

två

5
fem

2
två

3
tre

4
fyra

4. Ringa in rätt antal djur.

Exempel:

Ringa in 3 katter.

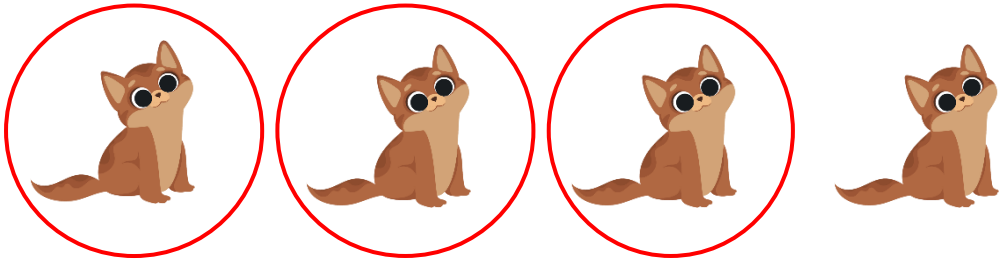

Ringa in 4 grodor.

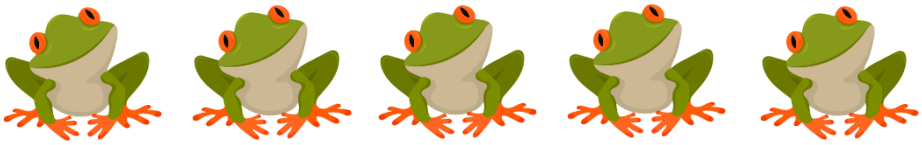

Ringa in 2 sköldpaddor.

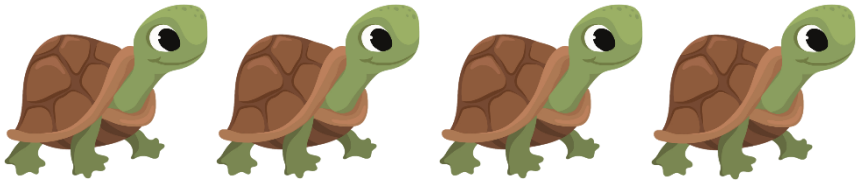

Ringa in 1 hund.

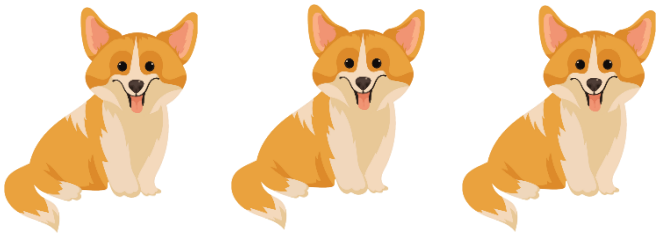

Ringa in 3 kaniner.

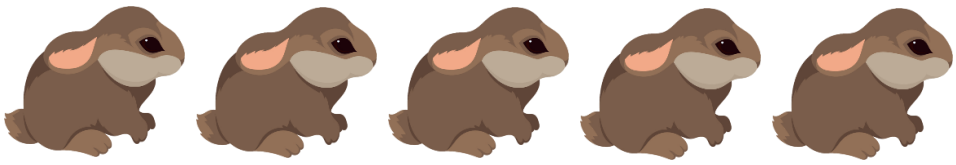

5. Ringa in rätt siffra.

Exempel:

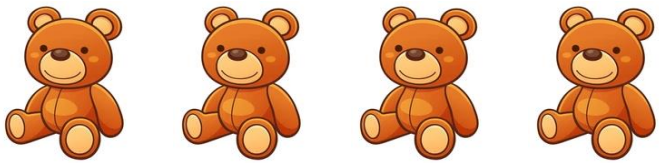

1 2 3 4 5

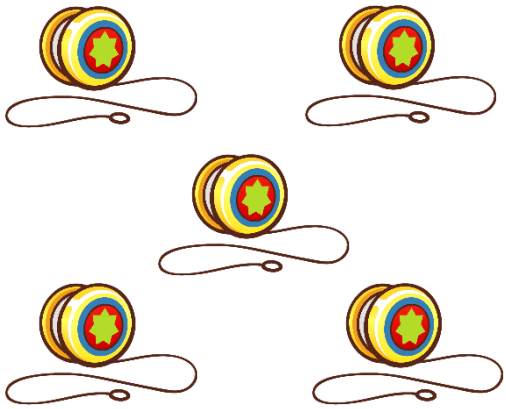

1 2 3 4 5

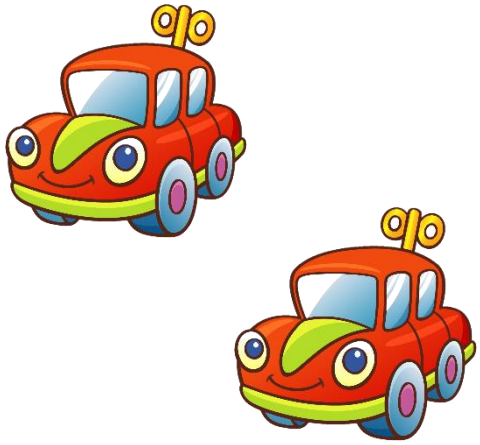

1 2 3 4 5

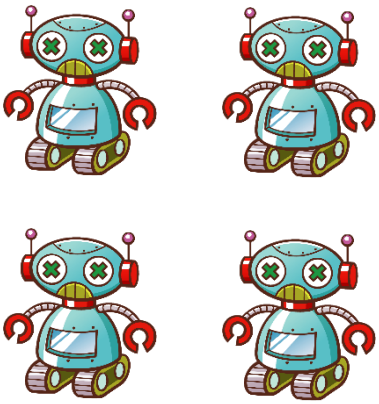

1 2 3 4 5

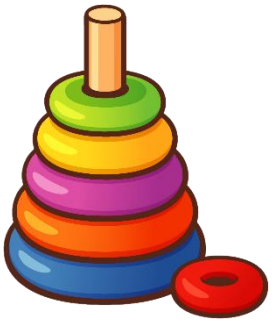

1 2 3 4 5

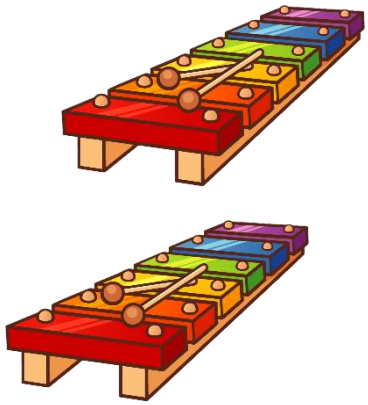

1 2 3 4 5

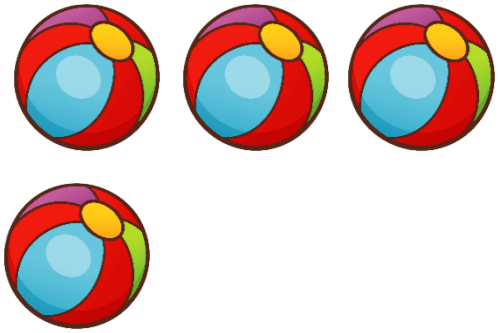

1 2 3 4 5

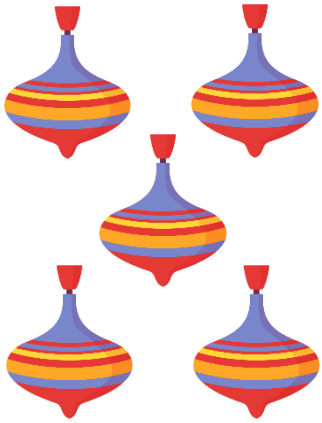

1 2 3 4 5

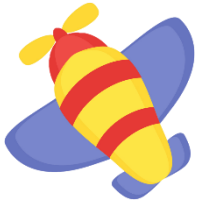

1 2 3 4 5

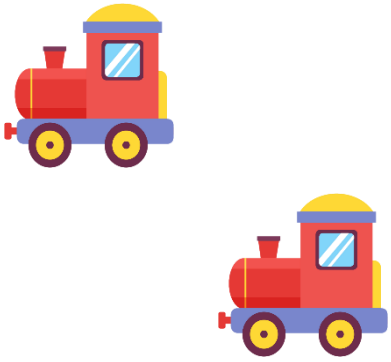

1 2 3 4 5

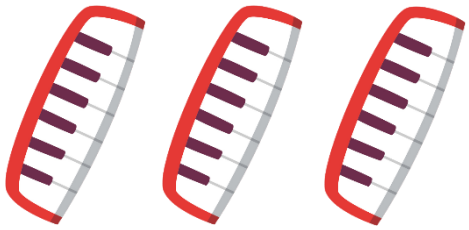

1 2 3 4 5

6.

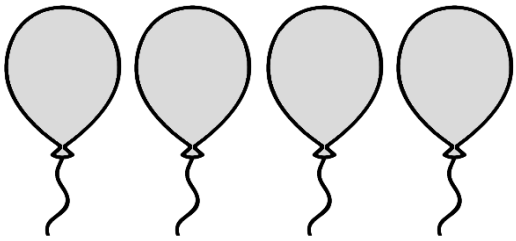

Rita så många ballonger som siffran visar.

Exempel:

4

3
5
2
3
1

7. Hur många?

Exempel:

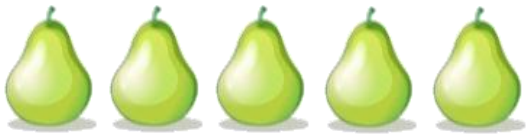

5

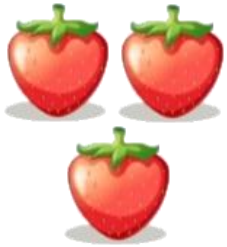

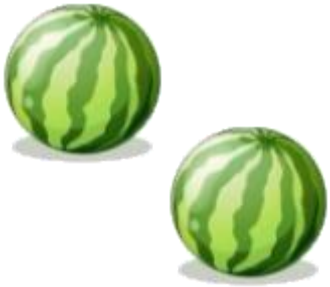

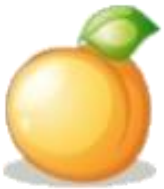

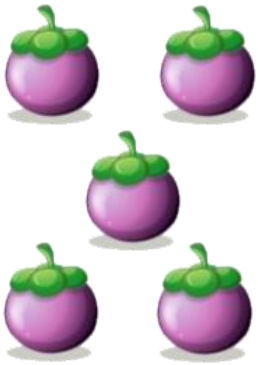

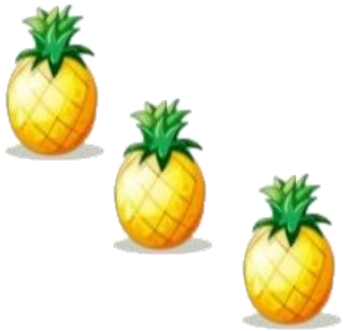

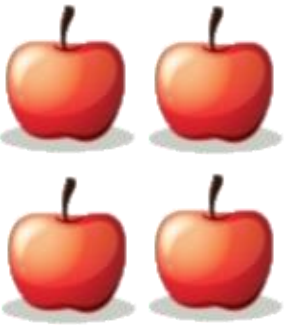

8. Skriv antalet prickar.

Exempel:

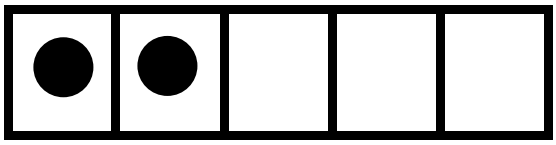

2

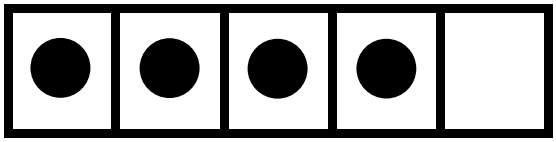

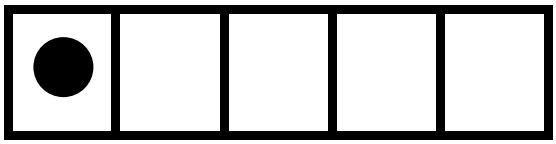

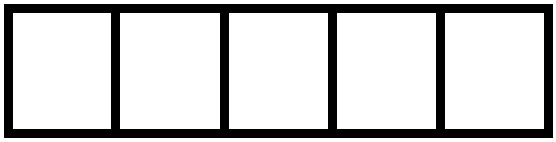

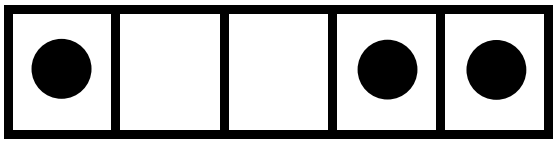

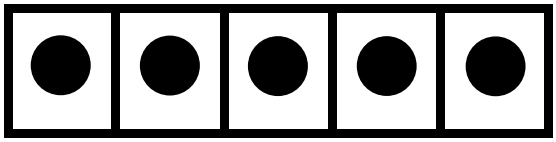

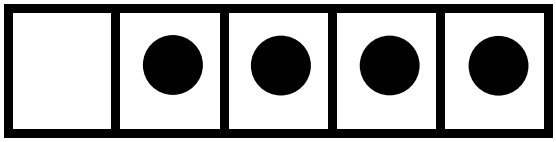

9.

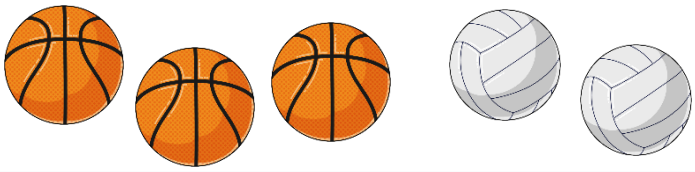

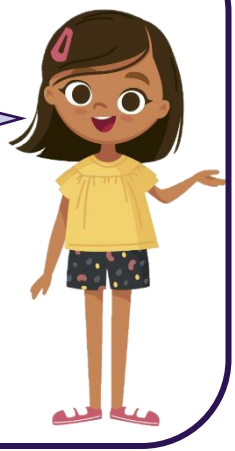

Räkna!

Jag har 3 basketbollar
och 2 volleybollar
Jag har 0 tennisbollar.

Ringa in rätt antal **tennisbollar**.

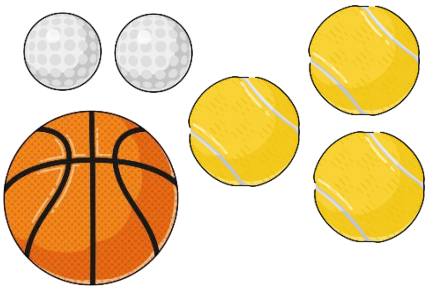 0 1 2 3 4 5	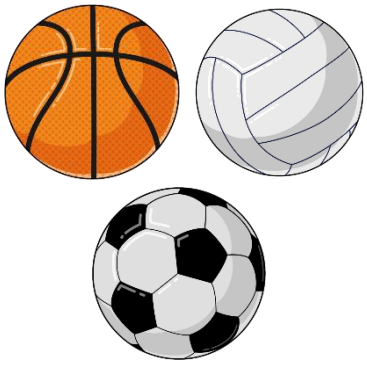 0 1 2 3 4 5
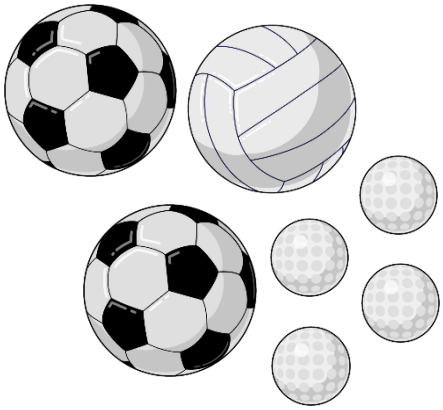 0 1 2 3 4 5	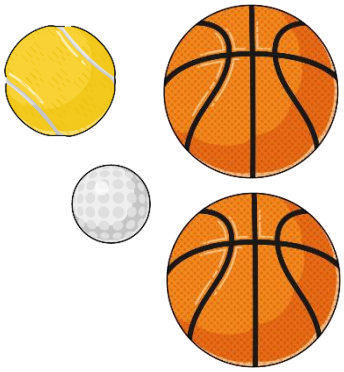 0 1 2 3 4 5

10. Räkna och skriv rätt siffra.

Exempel:

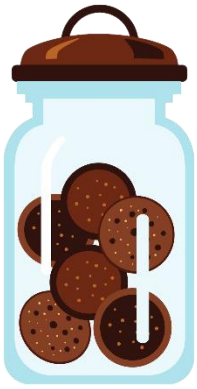

6

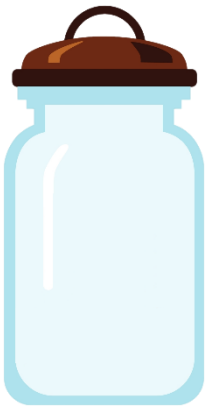

0

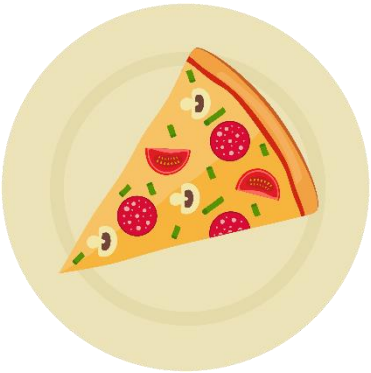

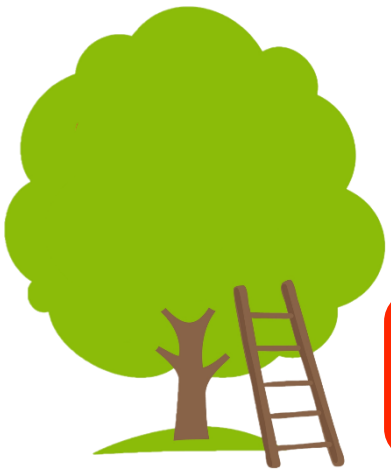

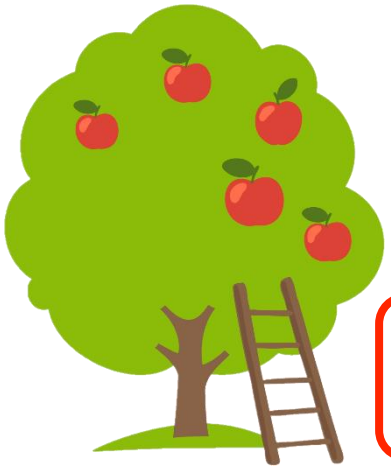

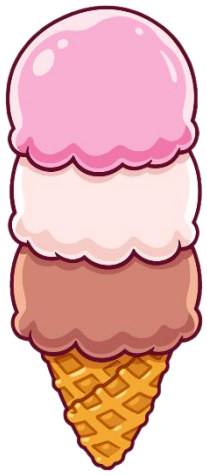

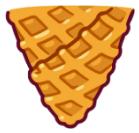

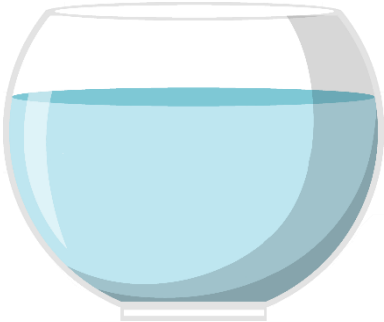

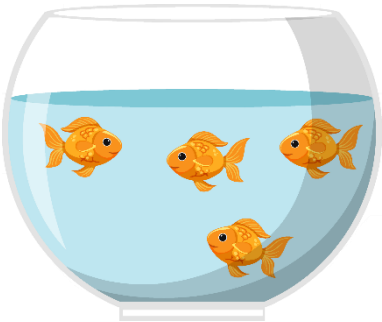

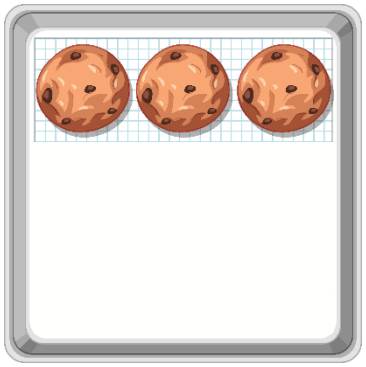

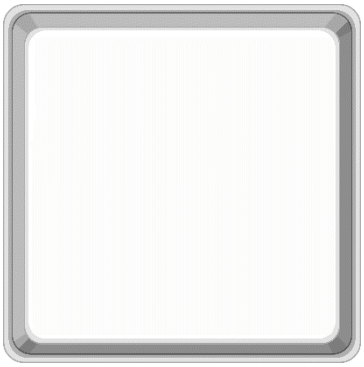

11.

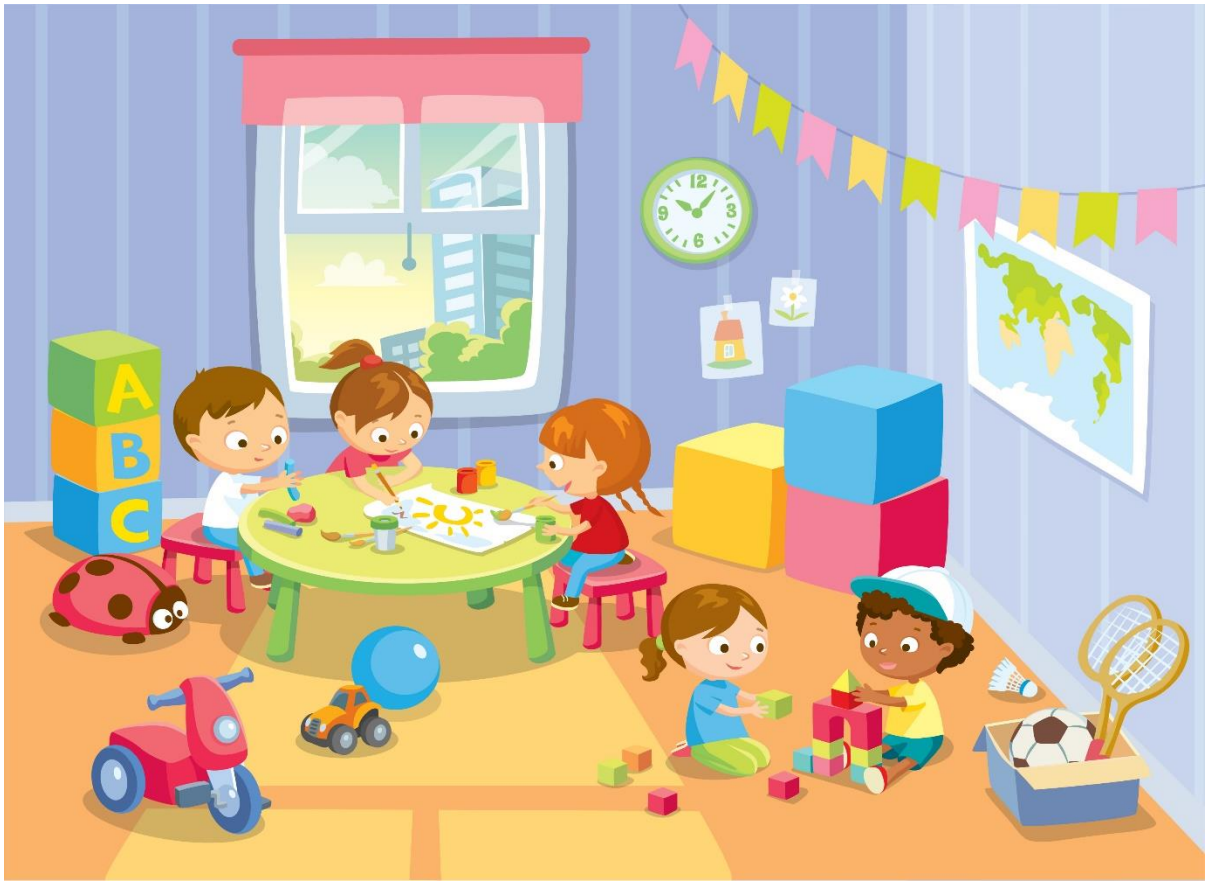

Hur många barn målar?

Hur många barn bygger ett torn?

Hur många barn sitter runt bordet?

Hur många barn ser du på bilden?

Hur många barn står upp?

12.

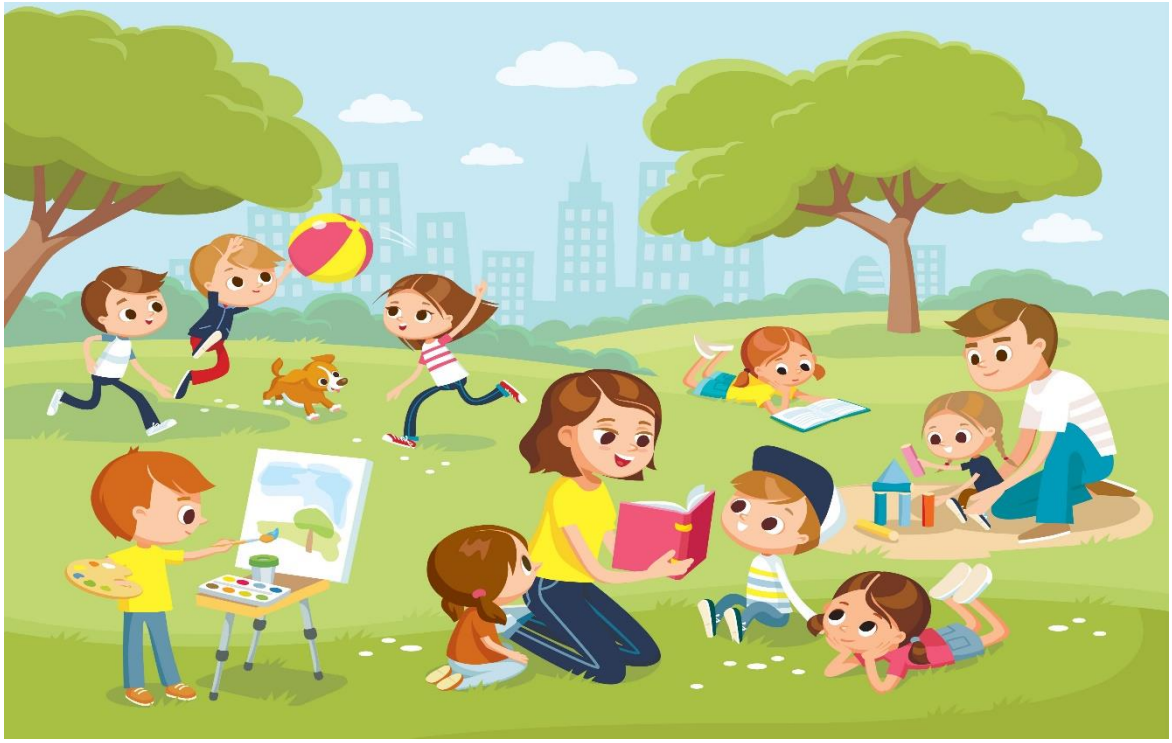

Hur många barn leker med bollen?

Hur många barn lyssnar på en saga?

Hur många barn spelar tennis?

Hur många flickor målar?

Hur många barn läser en bok?