1.

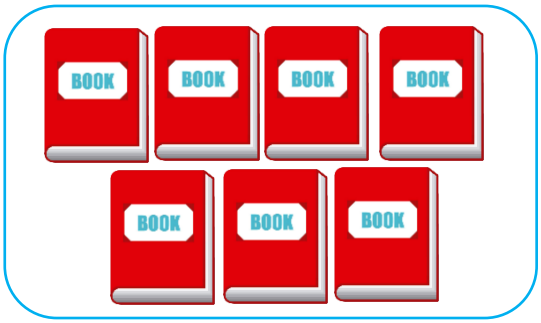

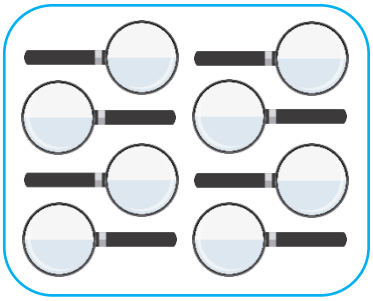

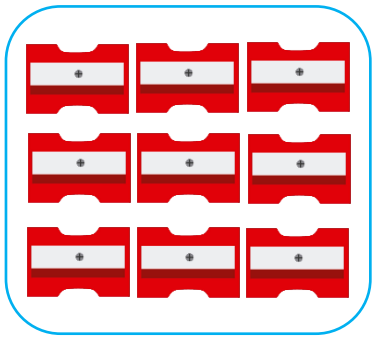

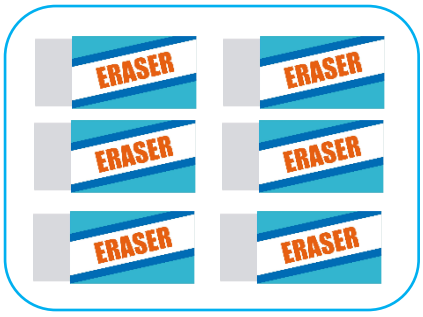

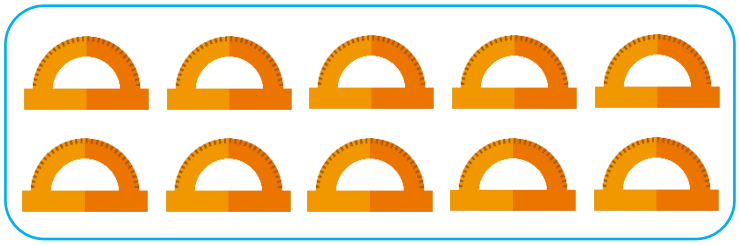

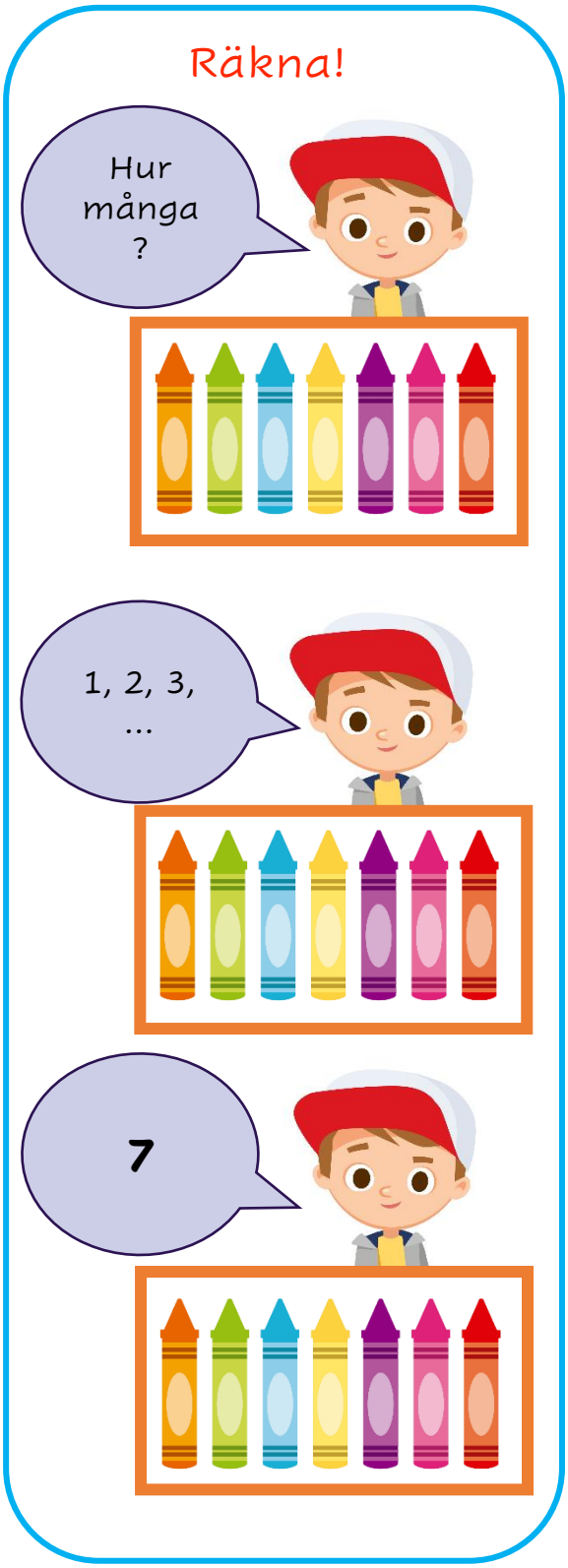

Hur många finns det i varje grupp?

Co-funded by the European Union
Erasmus+
Enriching lives, opening minds.

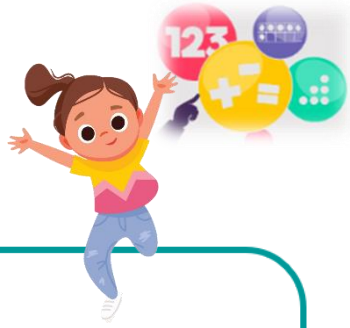

2. Hur många finns det i varje grupp?

Exempel:

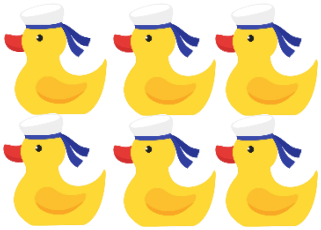

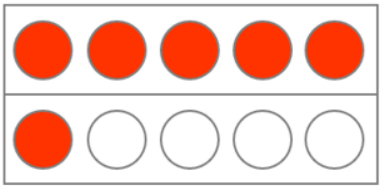

6 7 8 9 10

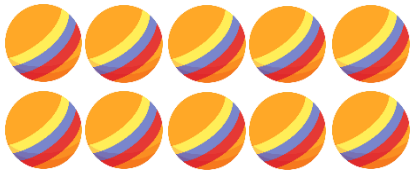

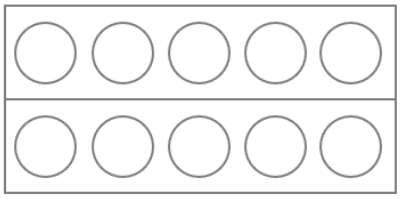

6 7 8 9 10

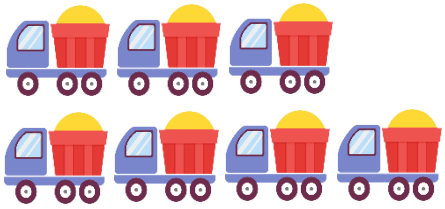

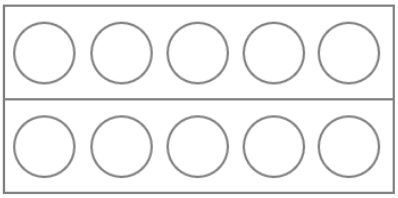

6 7 8 9 10

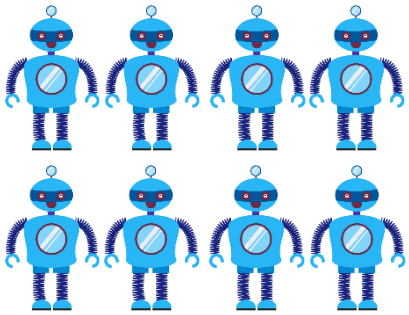

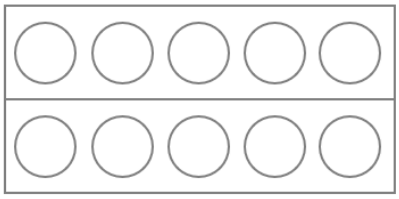

6 7 8 9 10

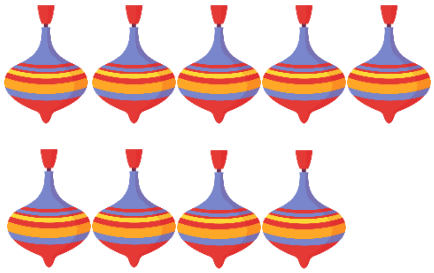

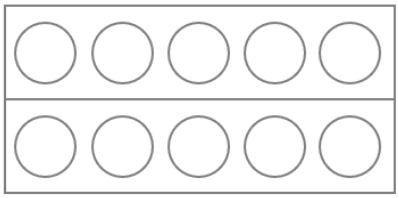

6 7 8 9 10

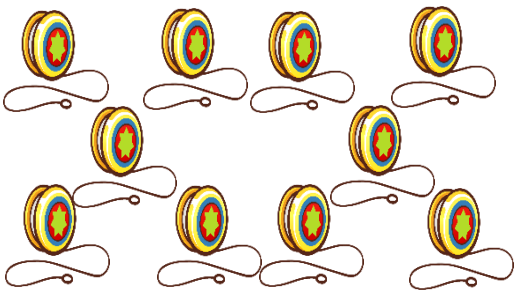

6 7 8 9 10

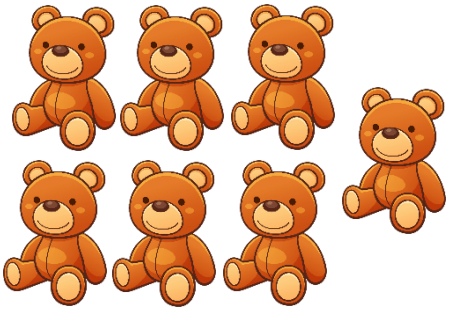

6 7 8 9 10

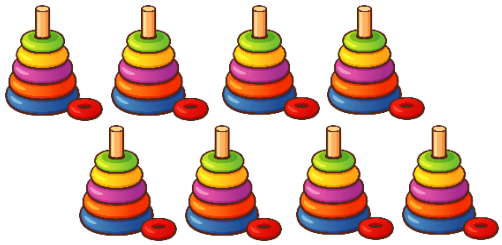

6 7 8 9 10

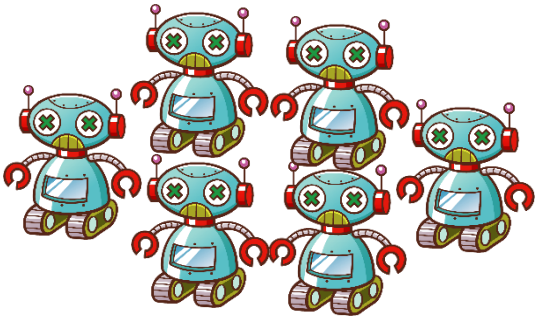

6 7 8 9 10

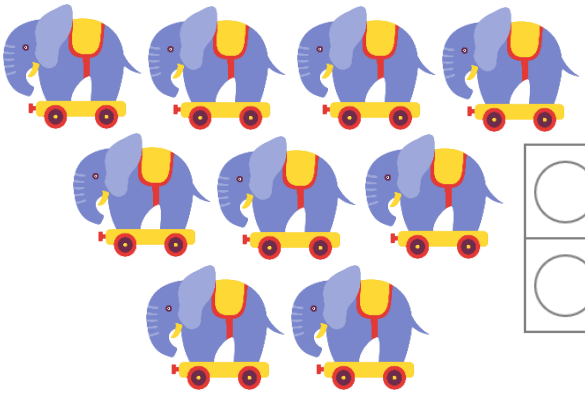

6 7 8 9 10

3.

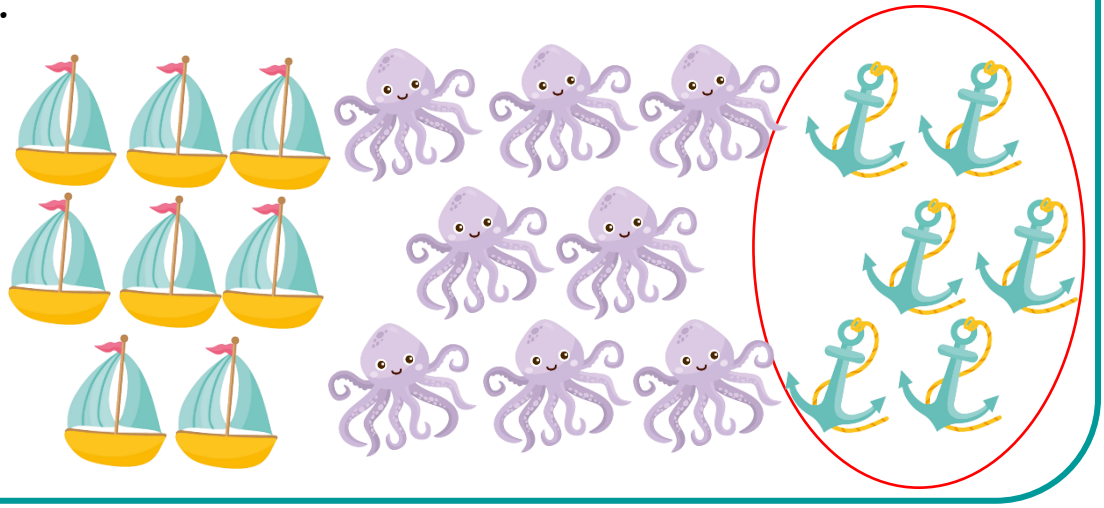

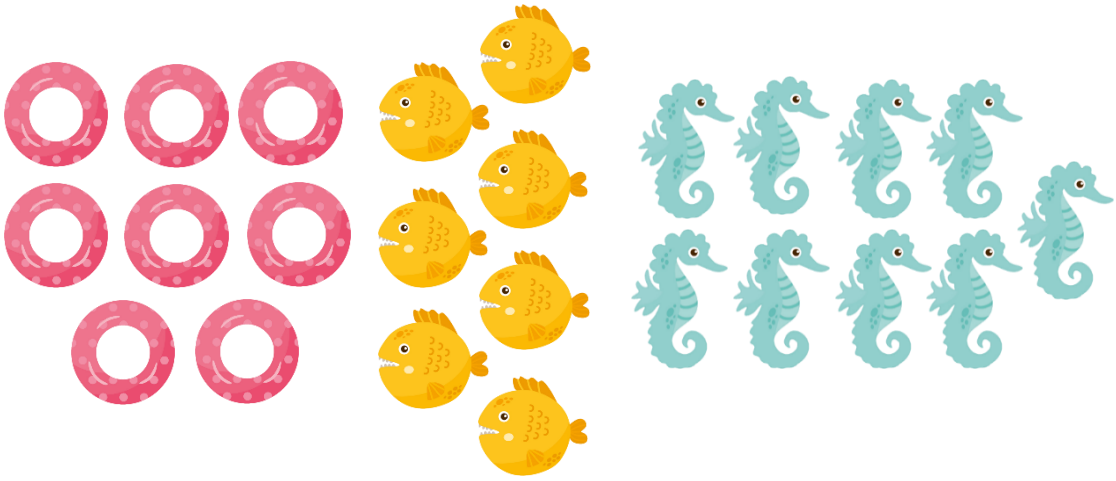

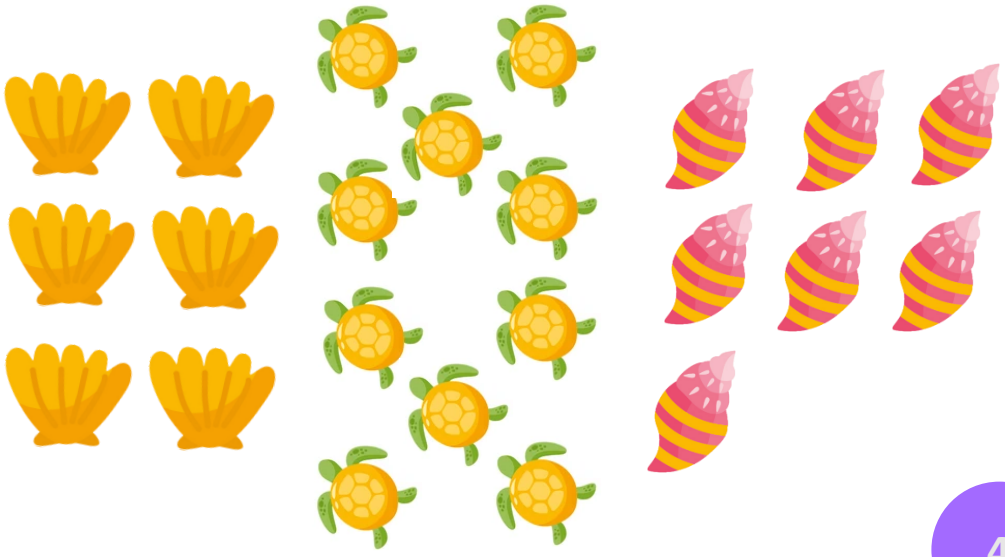

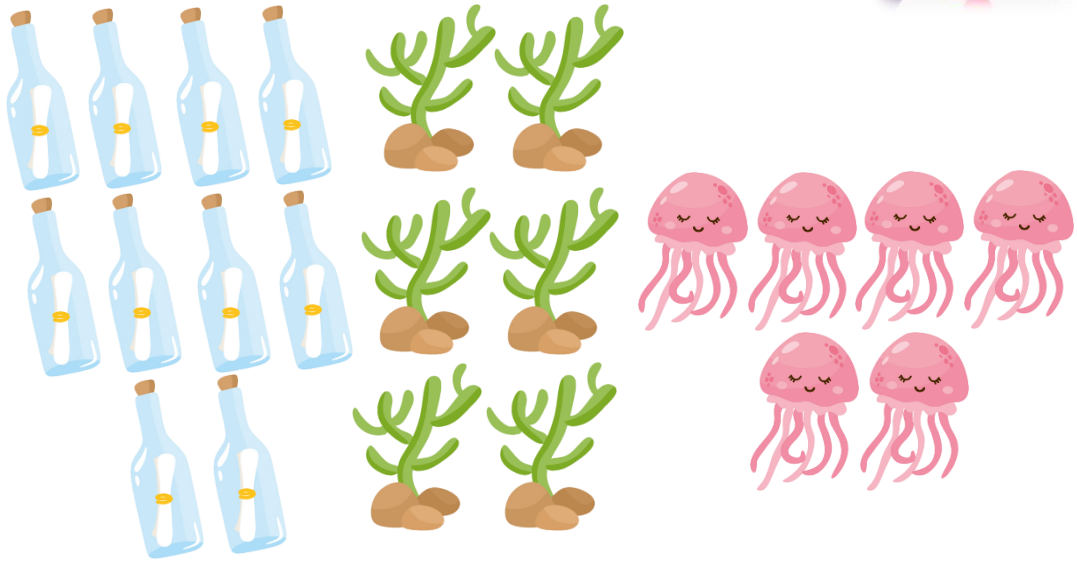

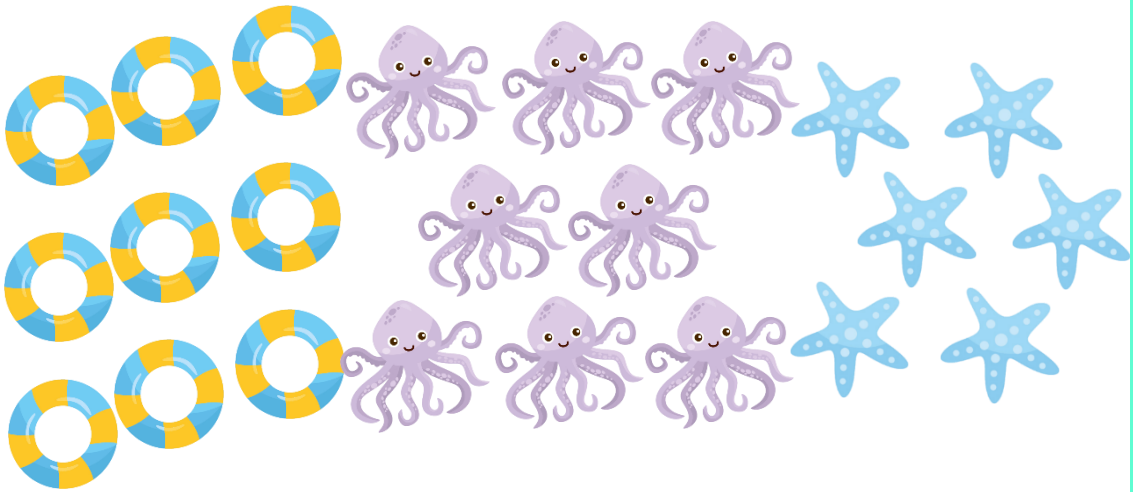

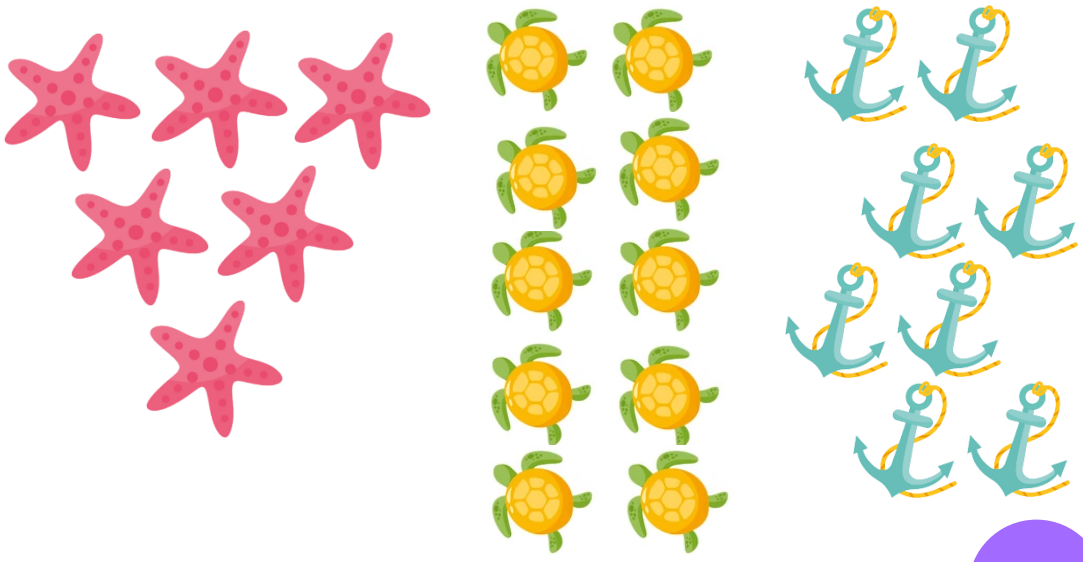

Ringa in rätt grupp.

Exempel:

6
sex

9
nio

7
sju

10
tio

8
åtta

6
sex

4. Ringa in rätt siffra.

Exempel:

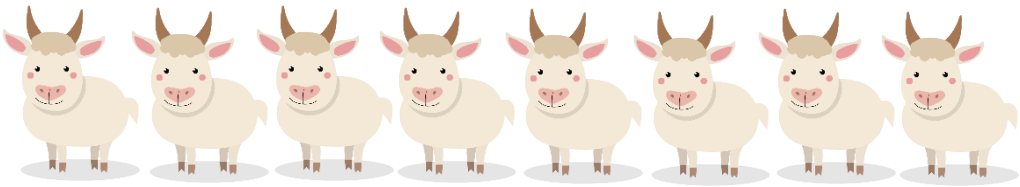

6 7 8 9 10

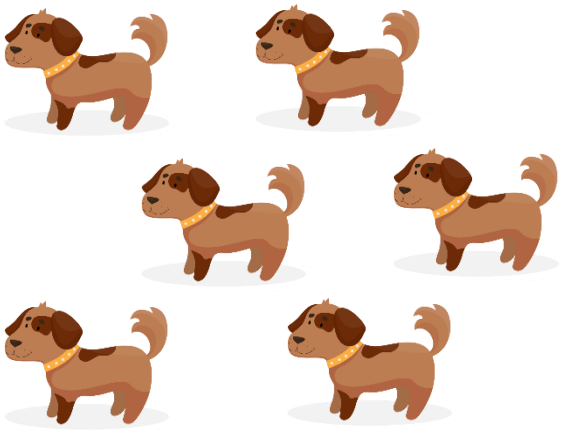

6 7 8 9 10

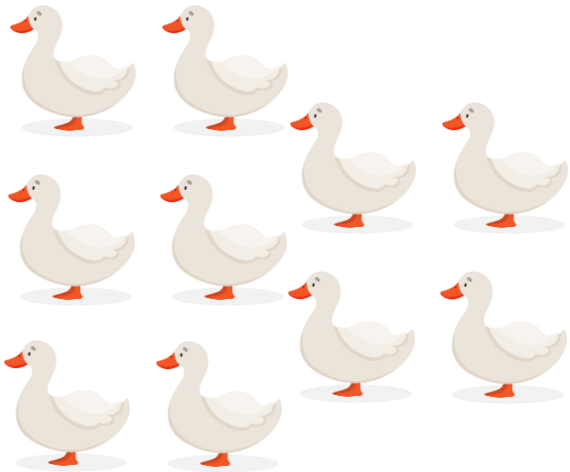

6 7 8 9 10

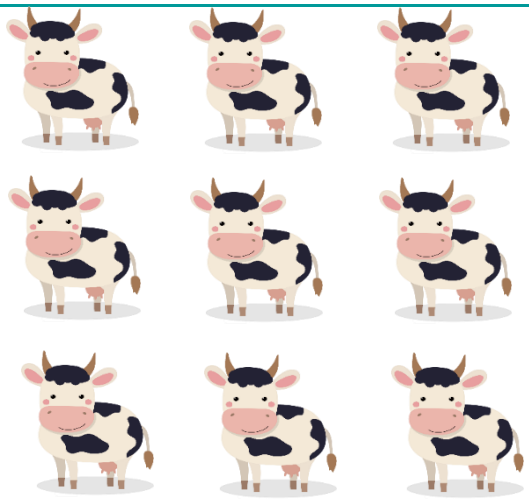

6 7 8 9 10

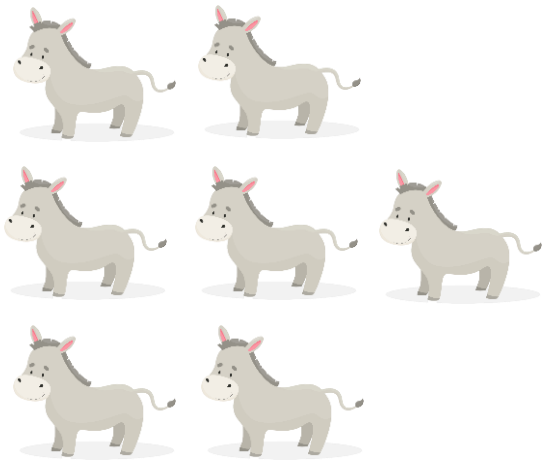

6 7 8 9 10

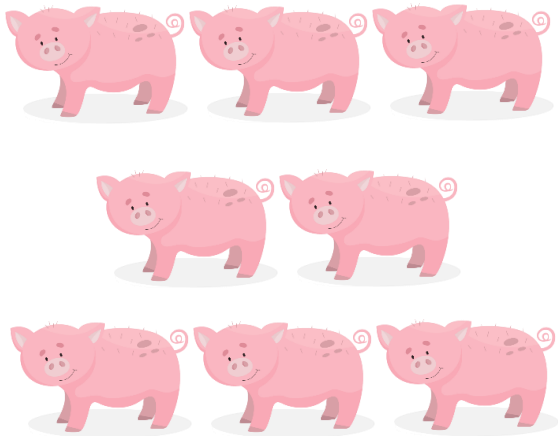

6 7 8 9 10

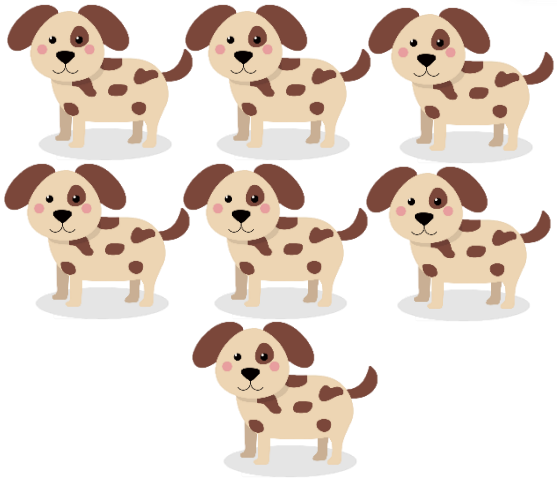

6 7 8 9 10

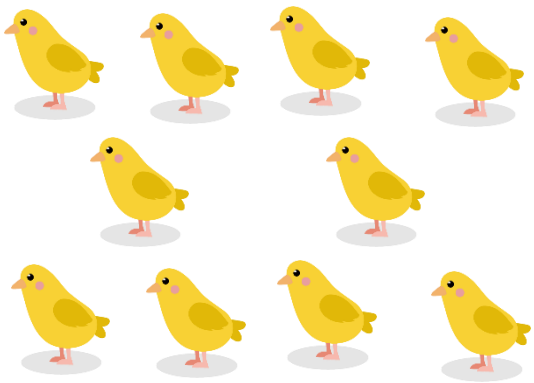

6 7 8 9 10

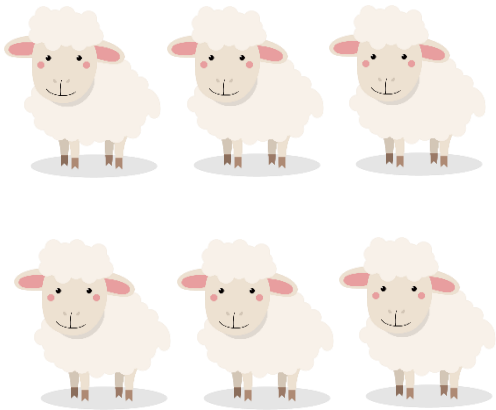

6 7 8 9 10

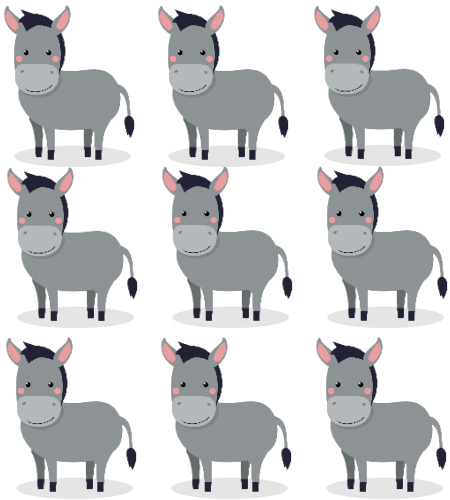

6 7 8 9 10

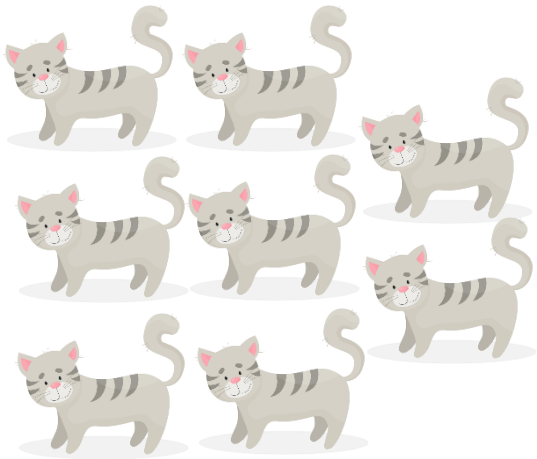

6 7 8 9 10

5. Rita så många äpplen som siffran visar.

Exempel:

8 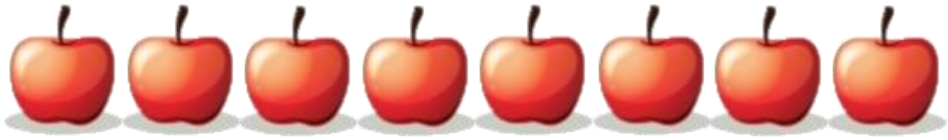

10	
7	
9	
8	
6	

6. Hur många?

Exempel:

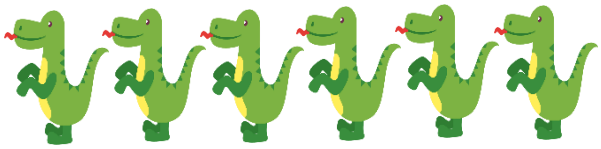

6

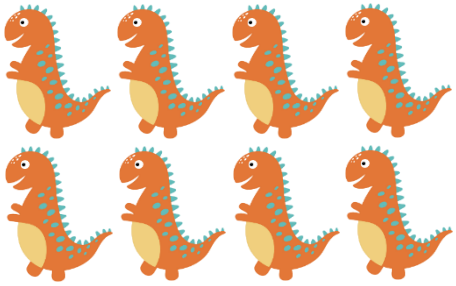

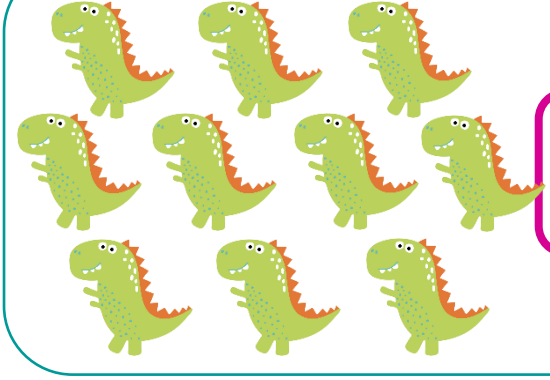

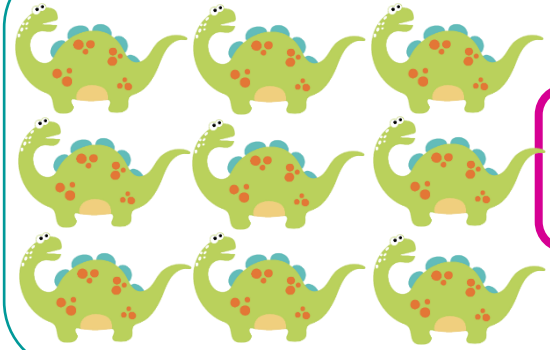

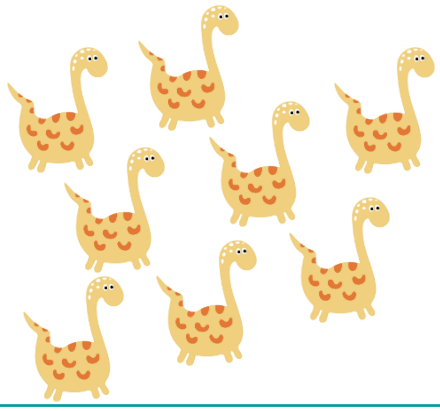

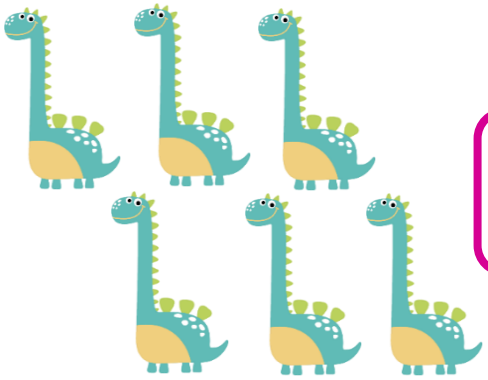

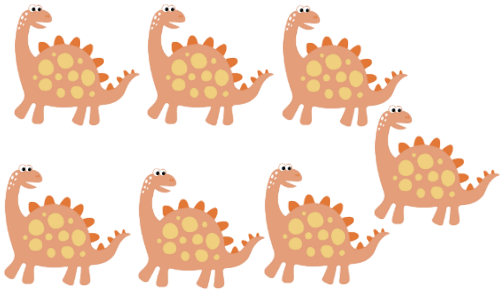

7.

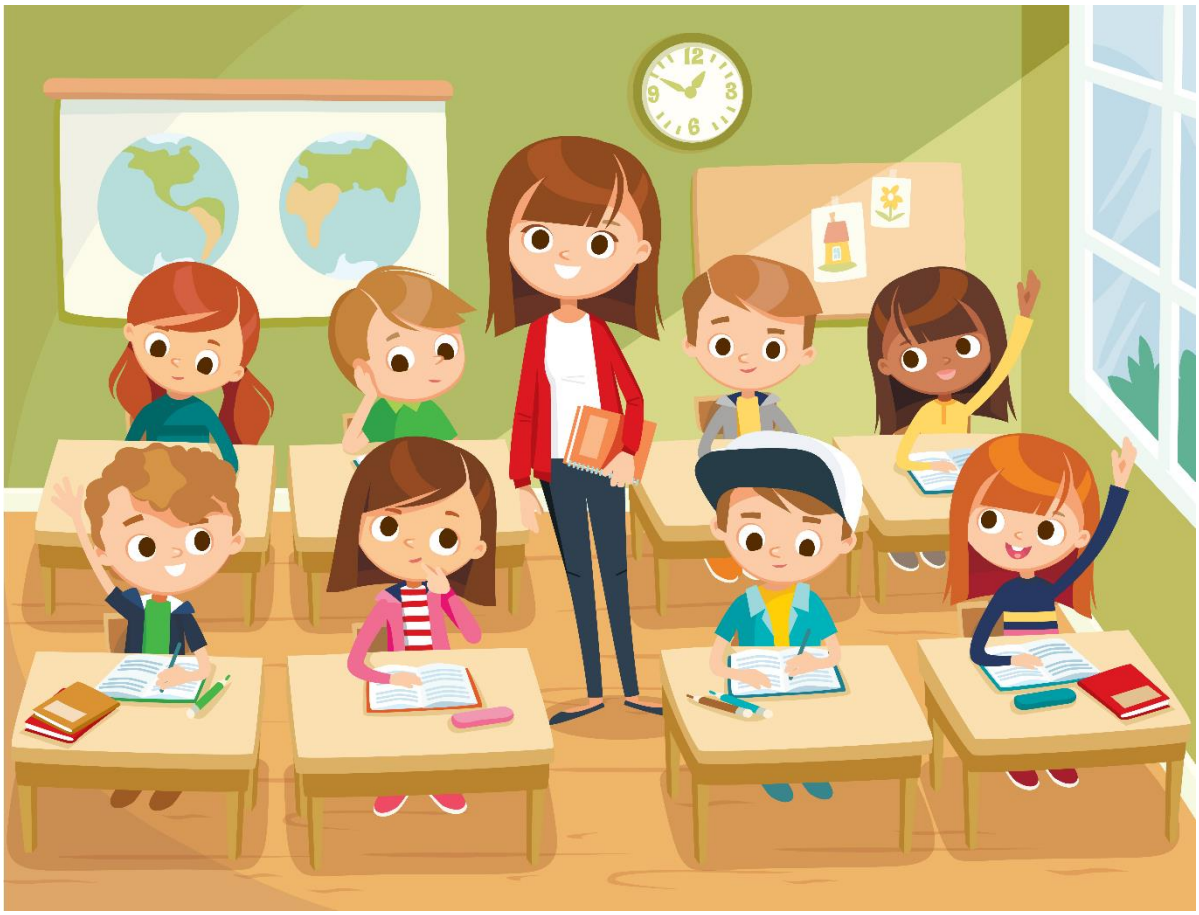

Hur många barn ser du på bilden?

Hur många flickor ser du på bilden?

Hur många pojkar ser du på bilden?

Hur många barn räcker upp handen?

8.

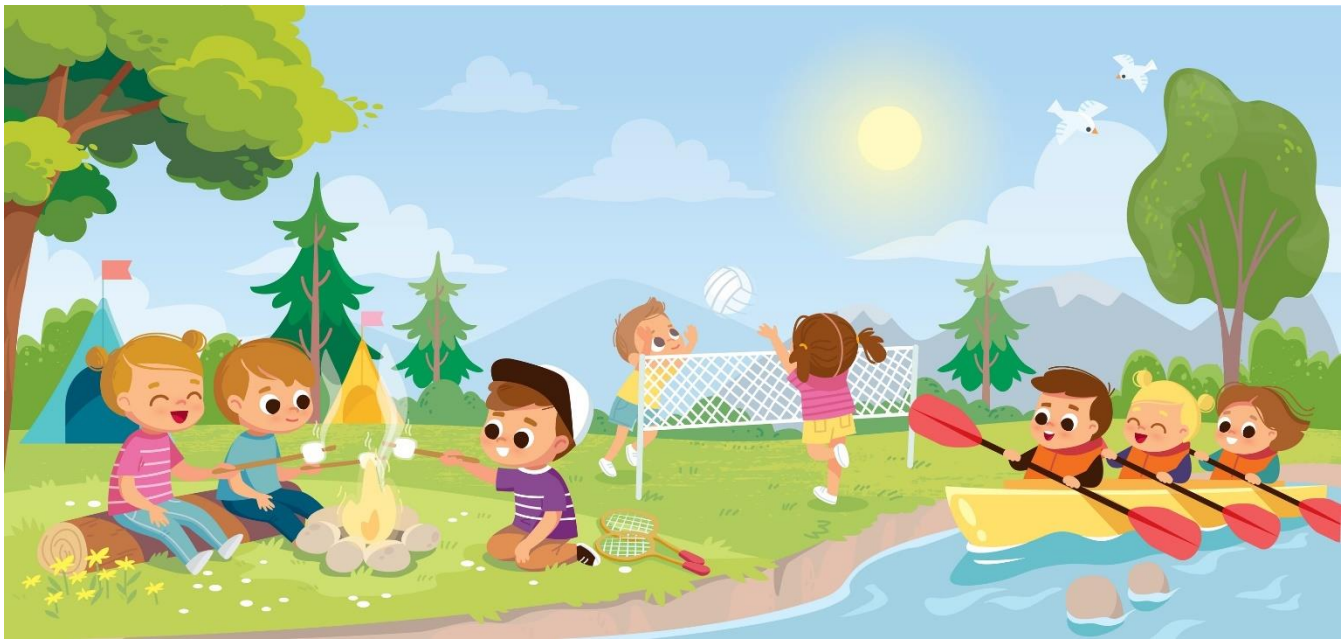

Hur många barn leker med bollen?

Hur många barn lagar mat?

Hur många barn paddlar kanot?

Hur många barn ser du på bilden?

9. Skriv antalet prickar.

Exempel:

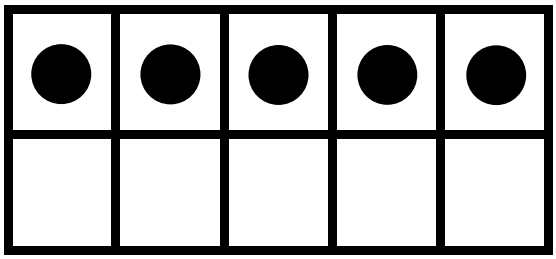

5

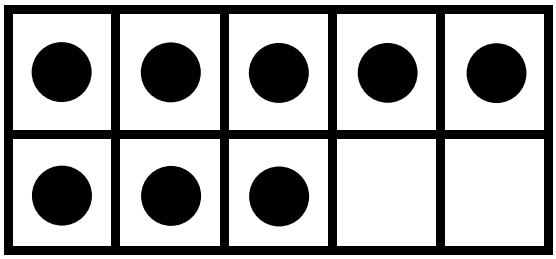

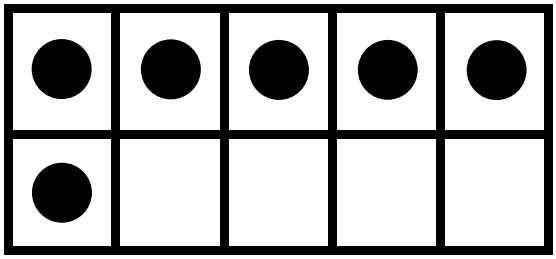

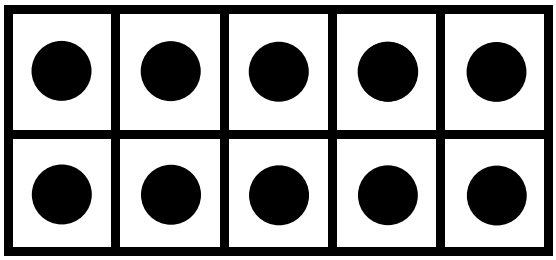

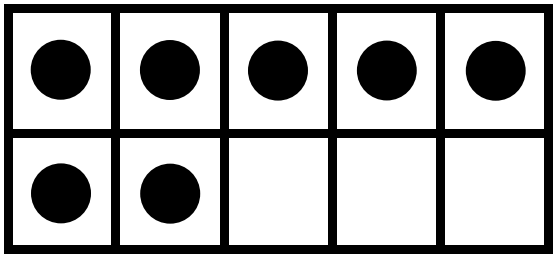

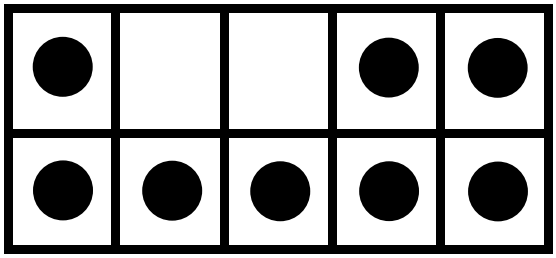

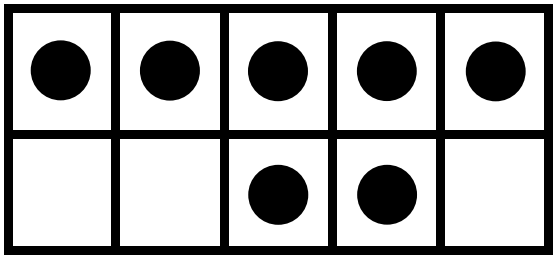

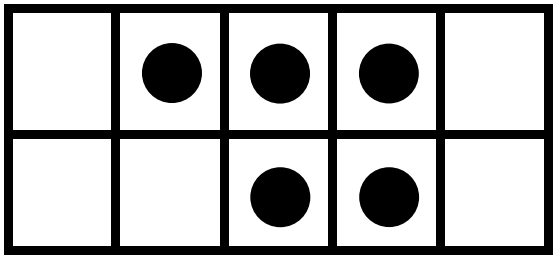