ÄMNE
Mängdjämförelse 6–10

1.

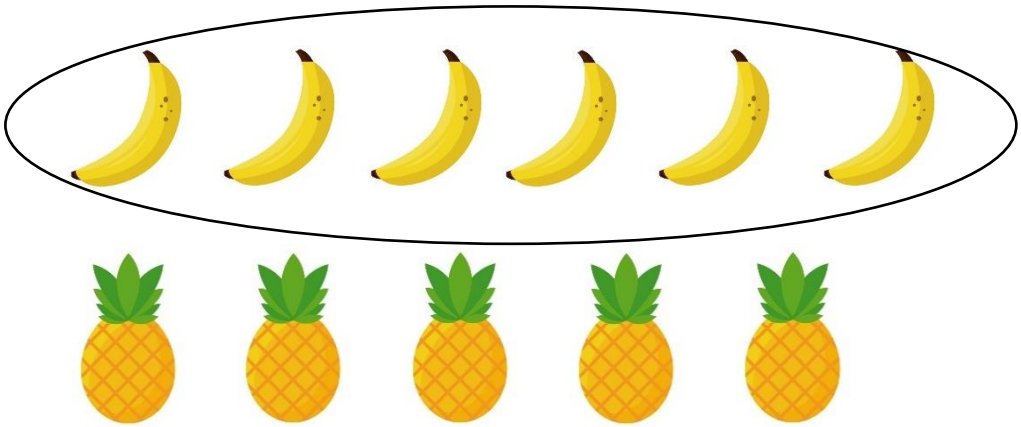

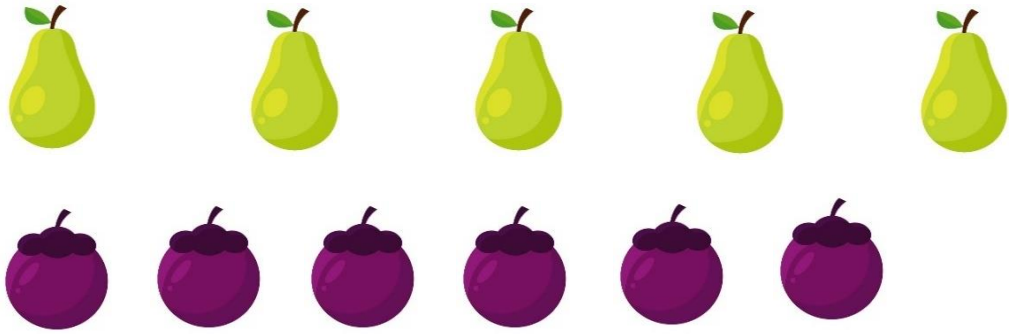

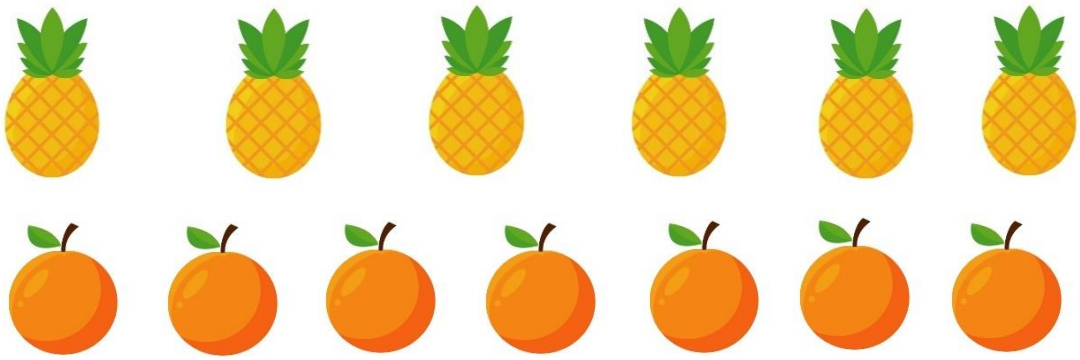

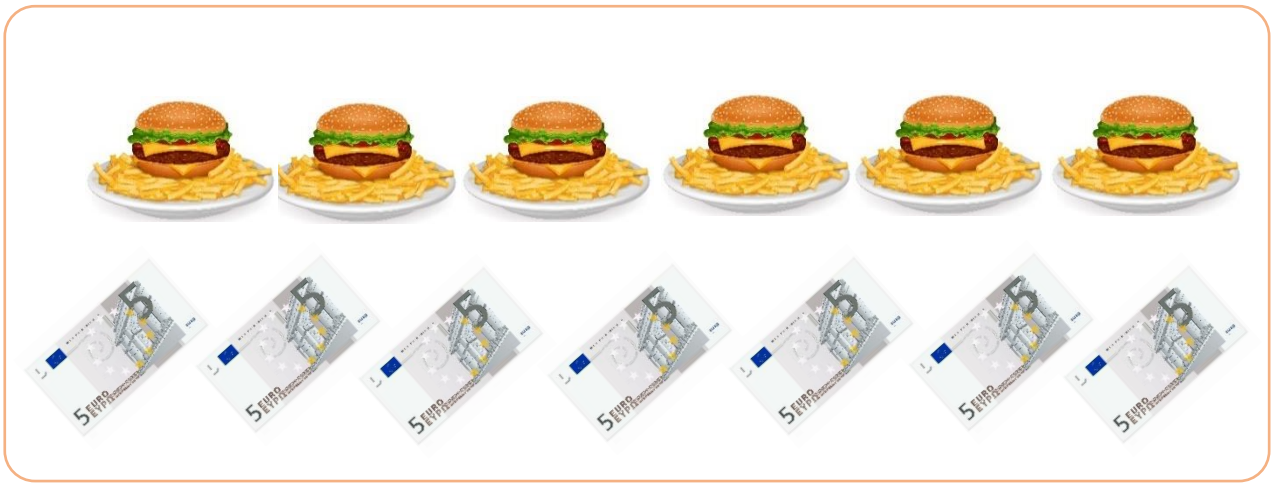

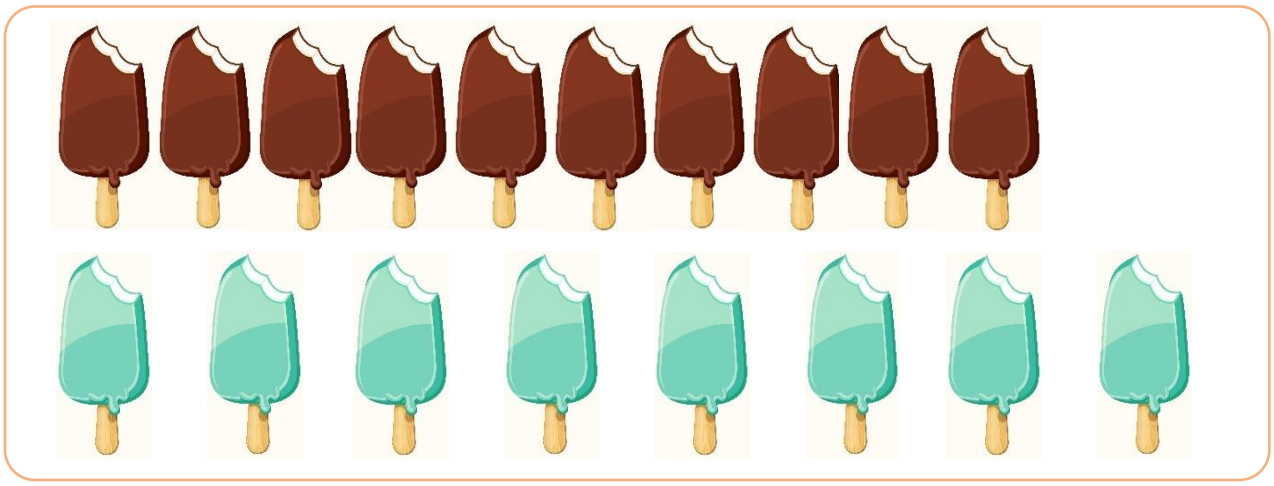

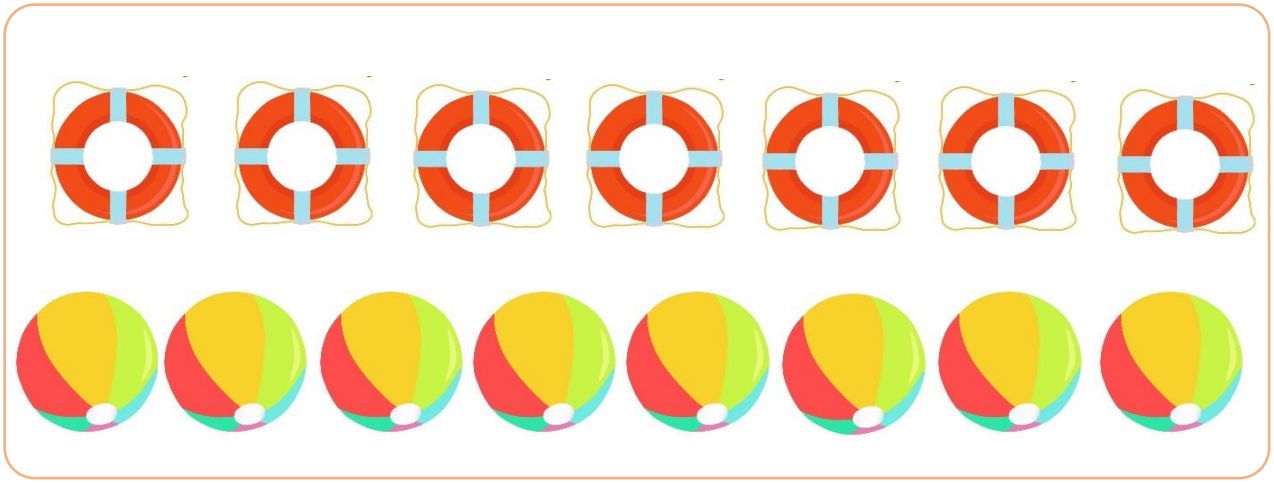

Vilken grupp är störst? Ringa in som i exemplet.

Exempel:

Co-funded by the European Union

Erasmus+
Enriching lives, opening minds.

2.

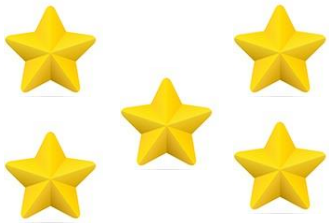

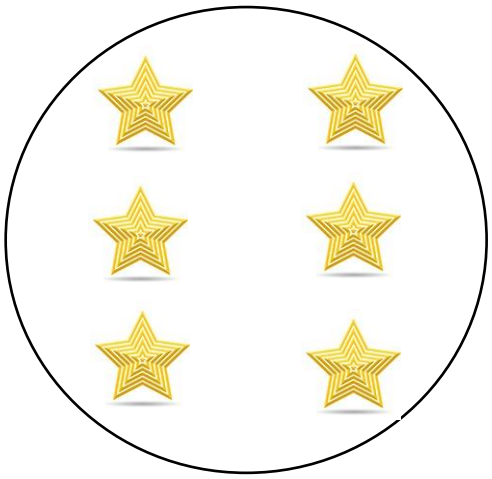

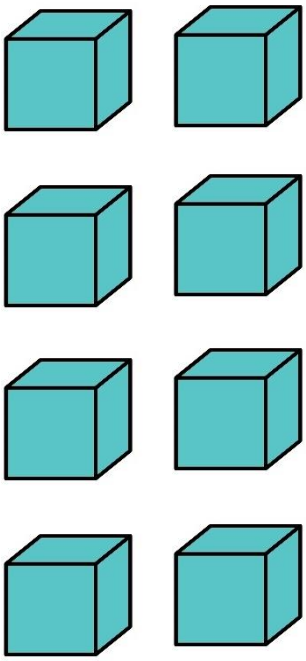

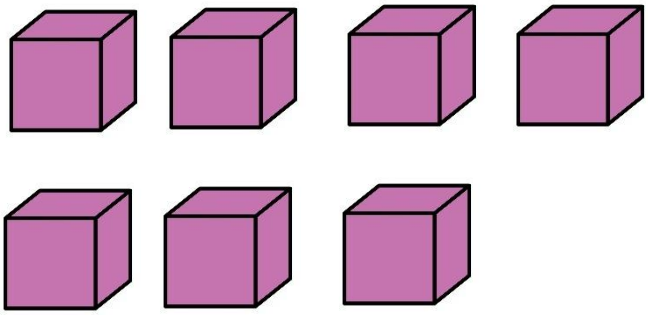

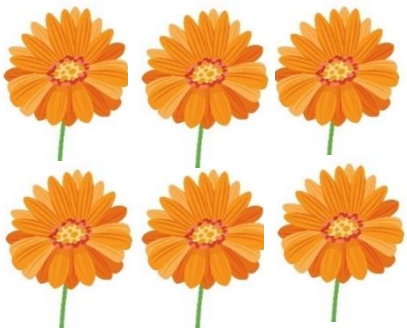

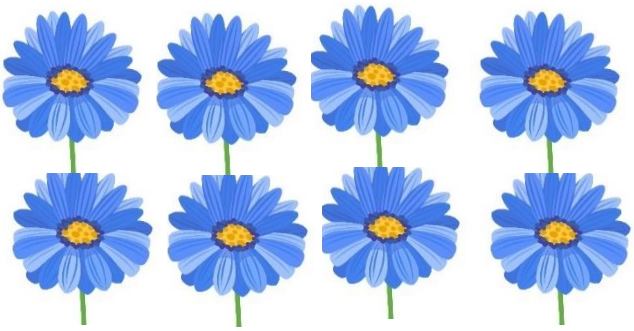

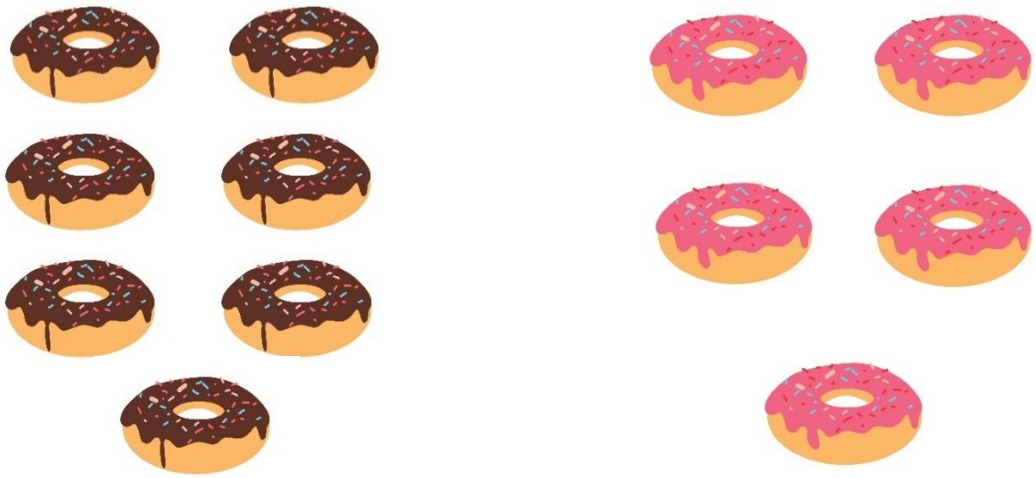

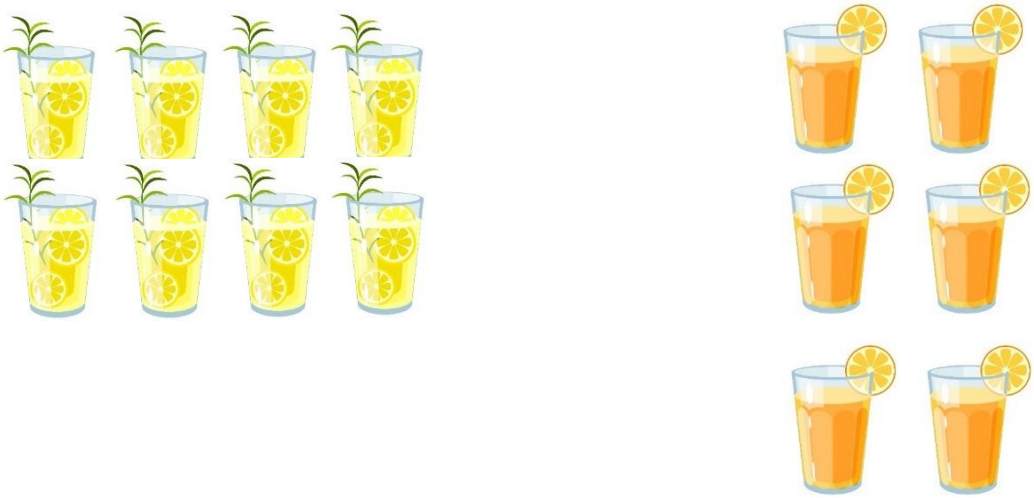

Ringa in den största gruppen.

Exempel:

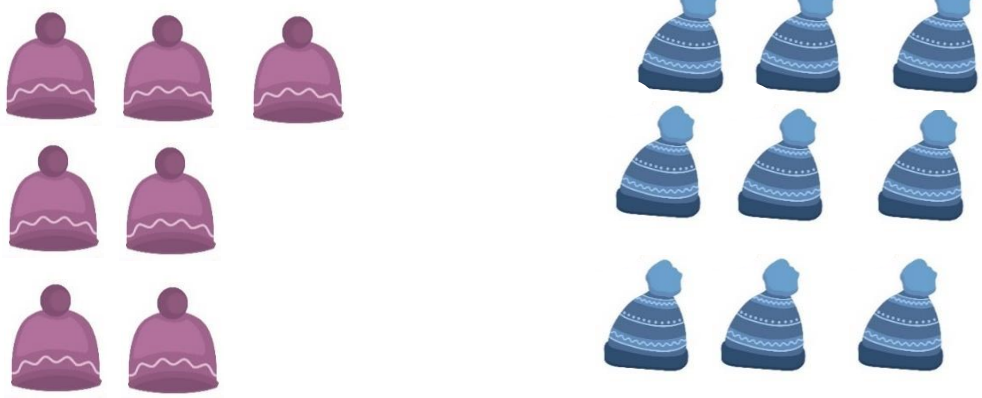

3.

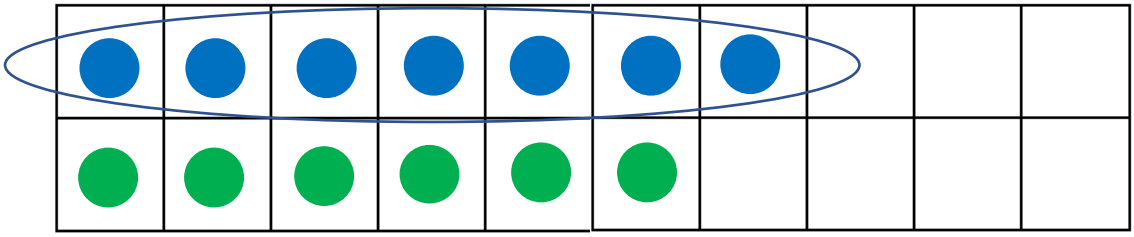

Vilka är flest? Ringa in som i exemplet.

Exempel:

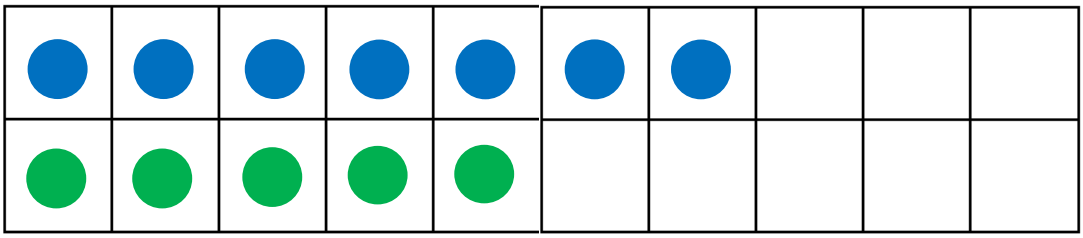

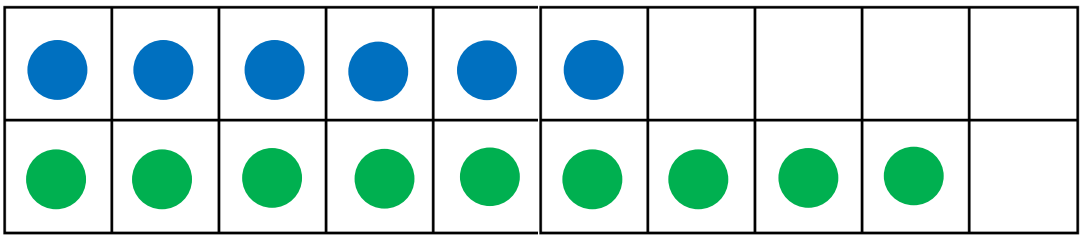

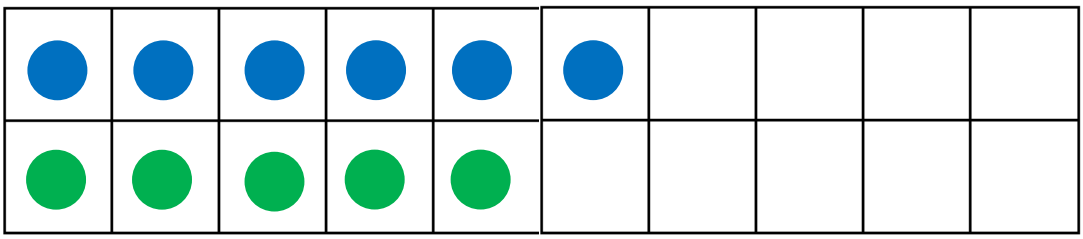

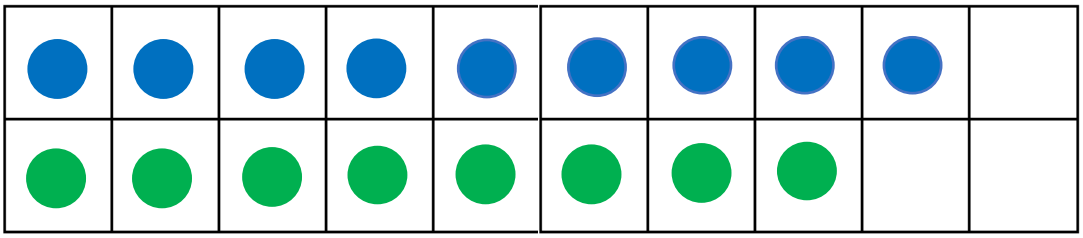

4.

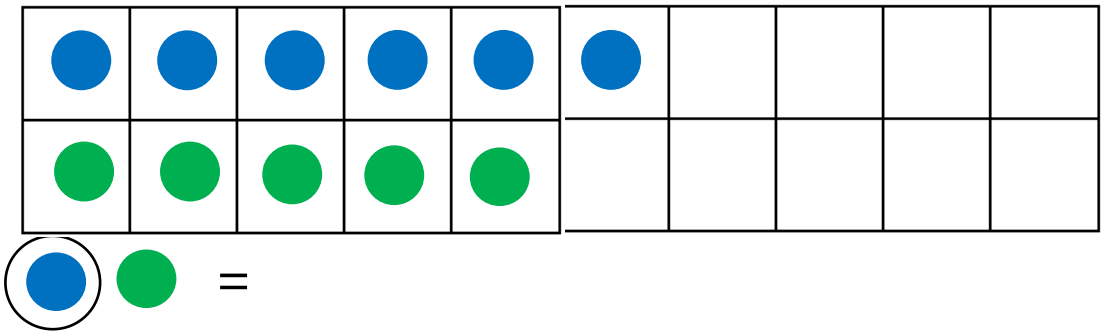

Vilka är fler, de blå prickarna, de gröna prickarna eller är de lika många? Ringa in som i exemplet.

Exempel:

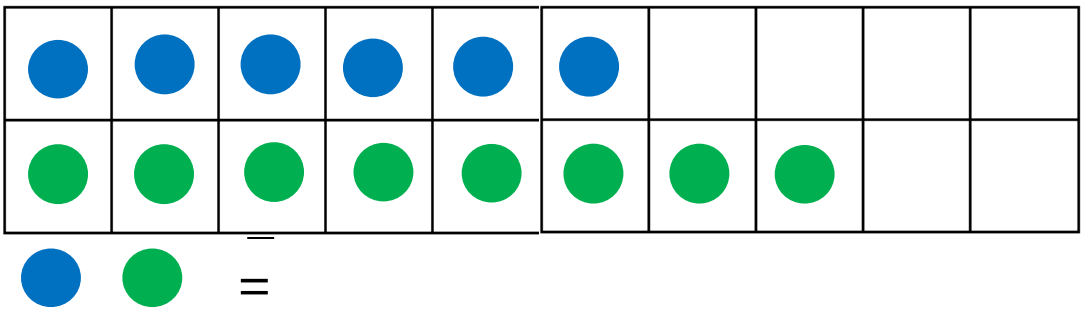

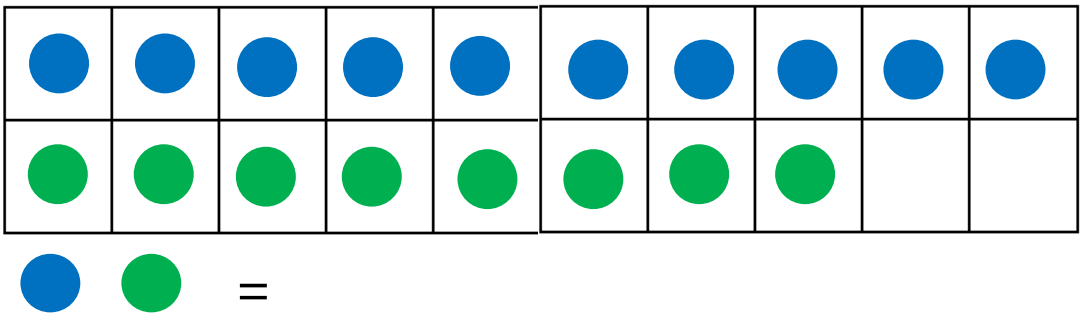

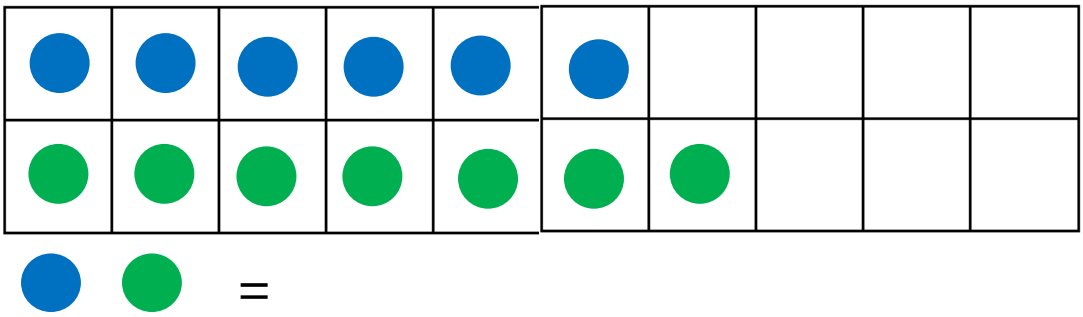

5.

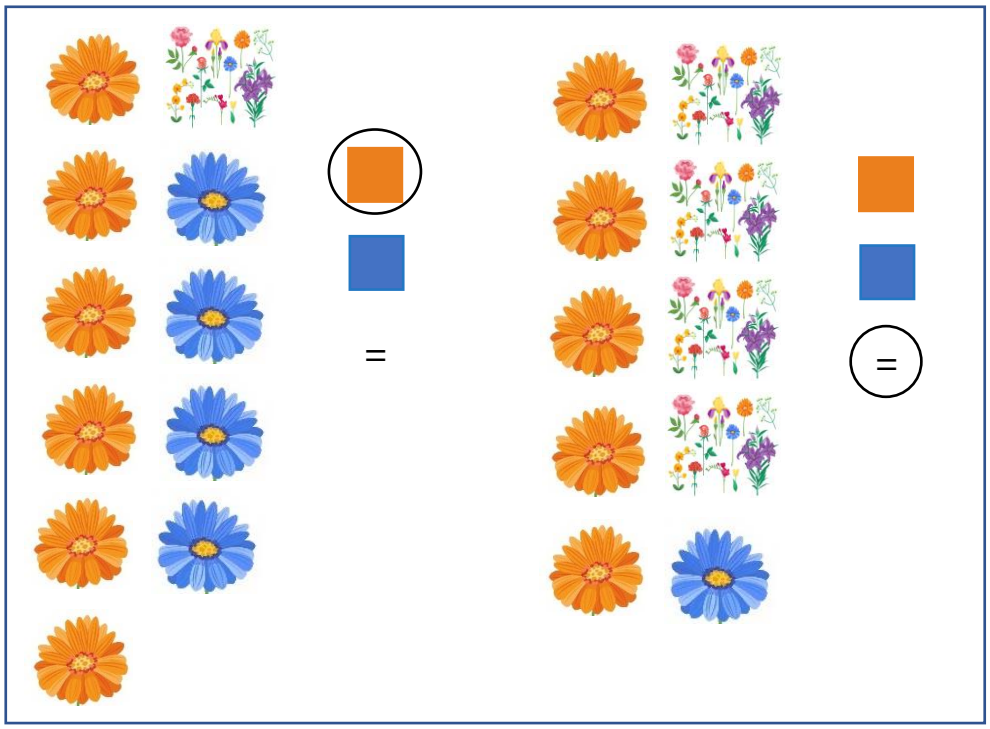

Vilka är flest? De blå eller de orange solrosorna? Är de lika många? Ringa in.

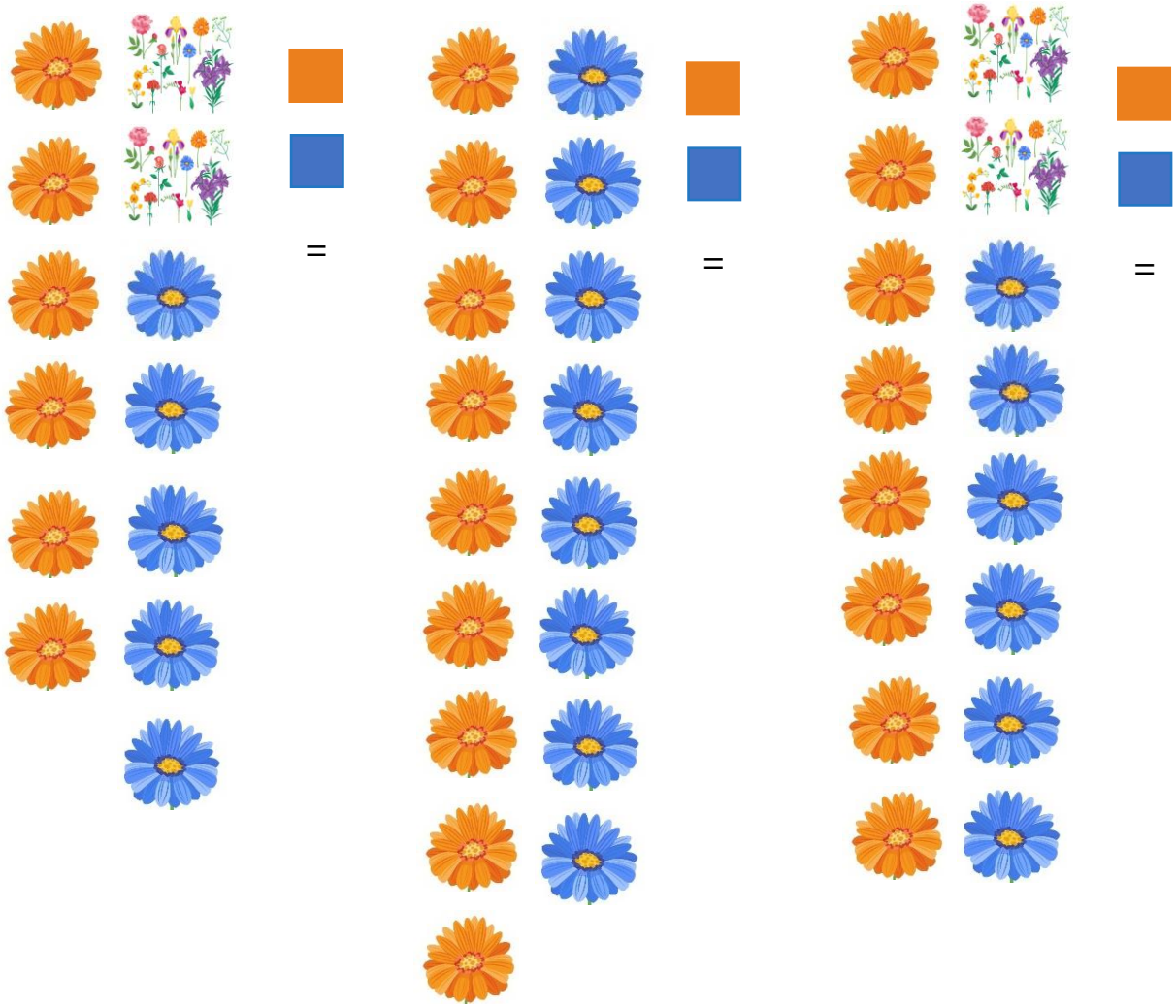

6. Vilka är flest, de orange trianglarna, de röda trianglarna, eller är de lika många? Ringa in som i exemplet.

Exempel:

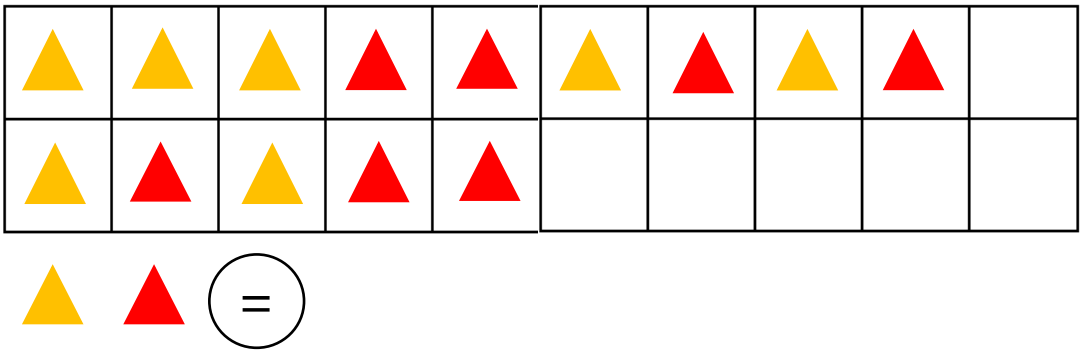

▲ ▲ =

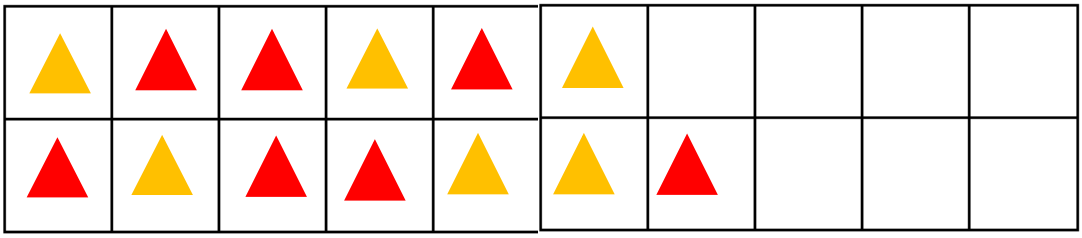

▲ ▲ =

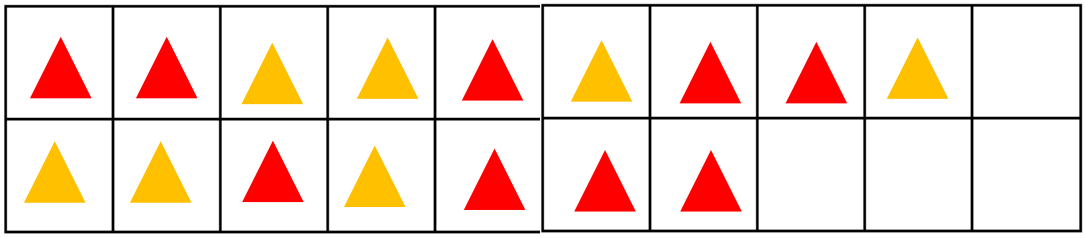

▲ ▲ =

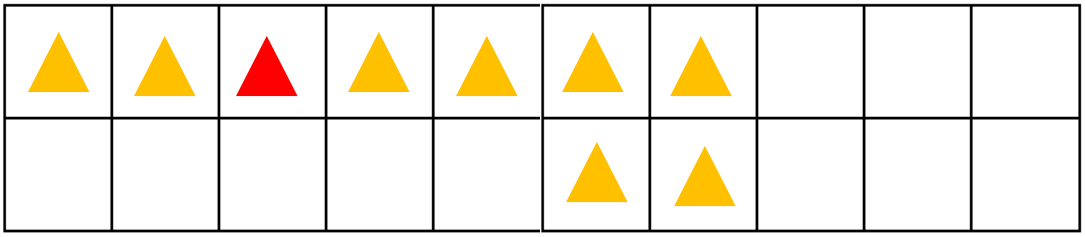

▲ ▲ =