


1. Vilken grupp är störst? Ringa in som i exemplet.


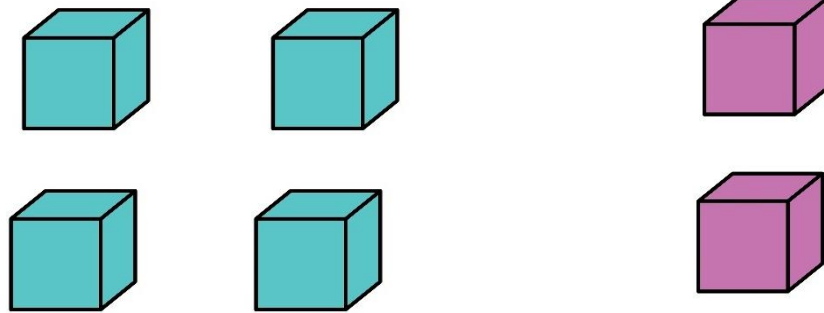

Exempel:








2. Ringa in den största gruppen.



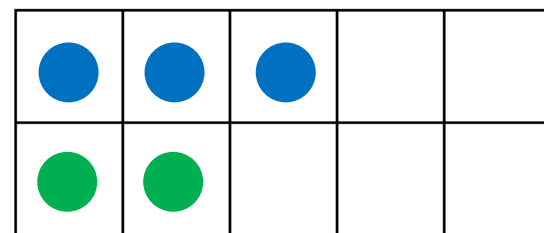
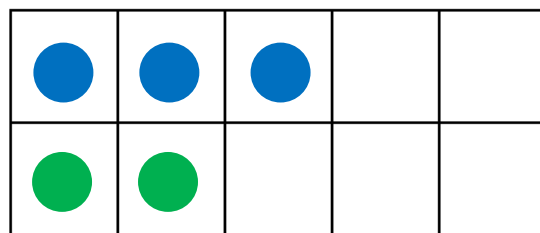

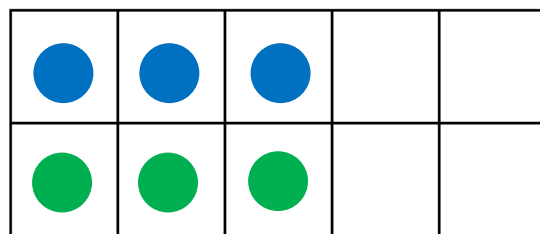
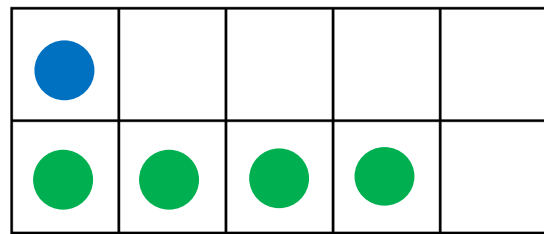
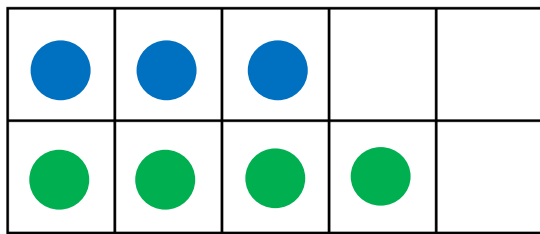
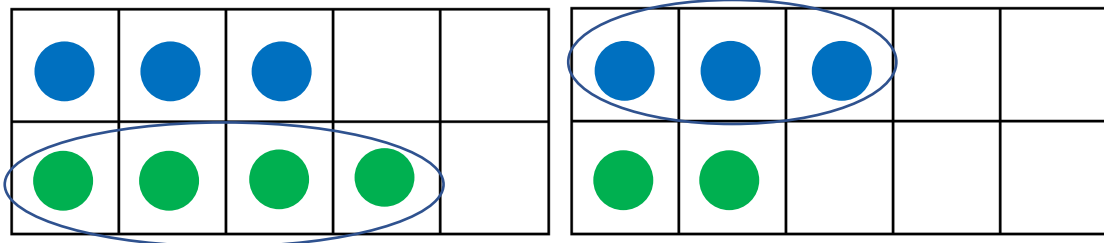
Exempel:





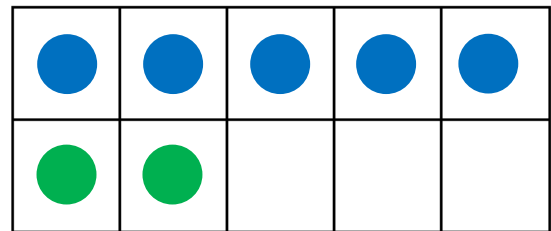
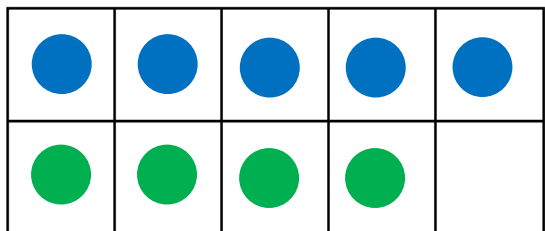
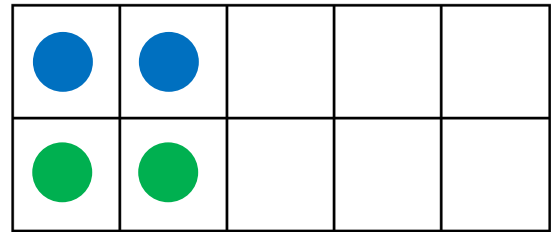

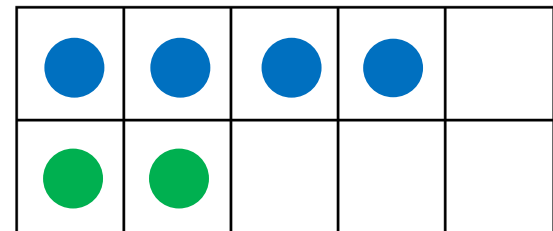
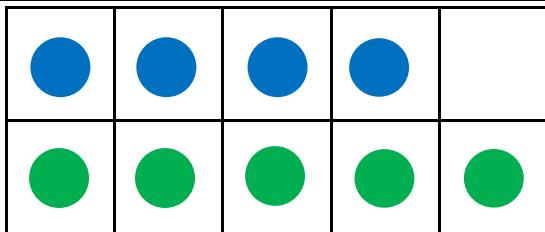
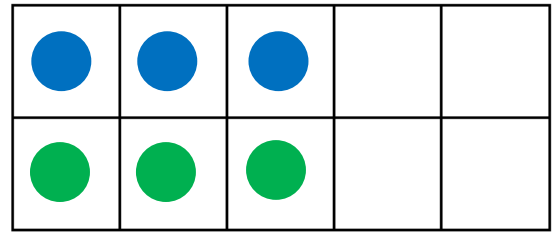
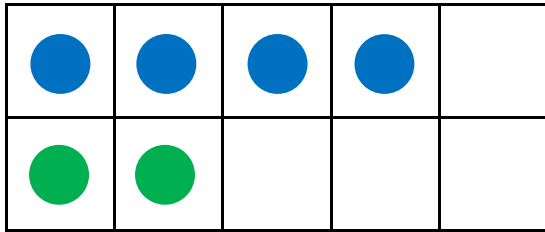
3. Vilka är fler, de blå eller de gröna cirklarna?  
 Ringa in som i exemplen.

Exempel:



4. Vilka är fler, de blå eller gröna, eller är det lika många av båda? Ringa in som i exemplet.

Exempel:



5. Vilka är fler, de blå solrosorna, de orange solrosorna eller är de lika många? Ringa in som i exemplet.

Exempel:

4 orange flowers vs 4 blue flowers. The orange square is not circled, and the blue square is circled, with an equals sign below.

1 orange flower vs 3 blue flowers. The orange square is not circled, and the blue square is not circled, with an equals sign below.

4 orange flowers vs 1 blue flower. The orange square is not circled, and the blue square is not circled, with an equals sign below.

3 orange flowers vs 3 blue flowers. The orange square is not circled, and the blue square is not circled, with an equals sign below.

5 orange flowers vs 4 blue flowers. The orange square is not circled, and the blue square is not circled, with an equals sign below.

3 orange flowers vs 5 blue flowers. The orange square is not circled, and the blue square is not circled, with an equals sign below.

2 orange flowers vs 6 blue flowers. The orange square is not circled, and the blue square is not circled, with an equals sign below.

6. Vilka är fler, de orange trianglarna, de röda trianglarna eller är de lika många? Ringa in som i exemplet.

Exempel:

