1.

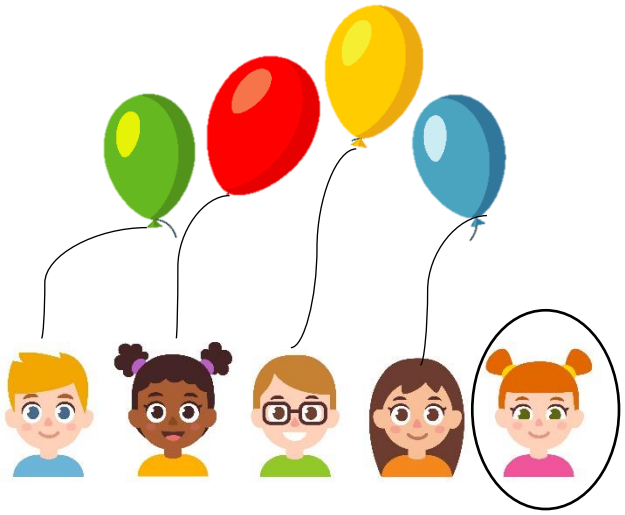

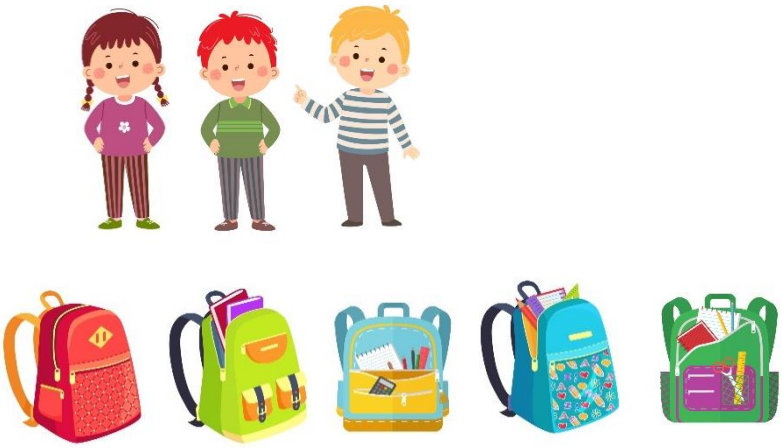

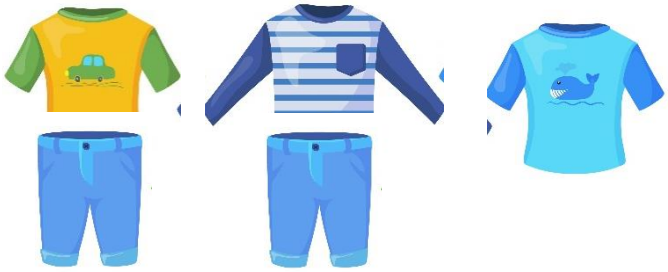

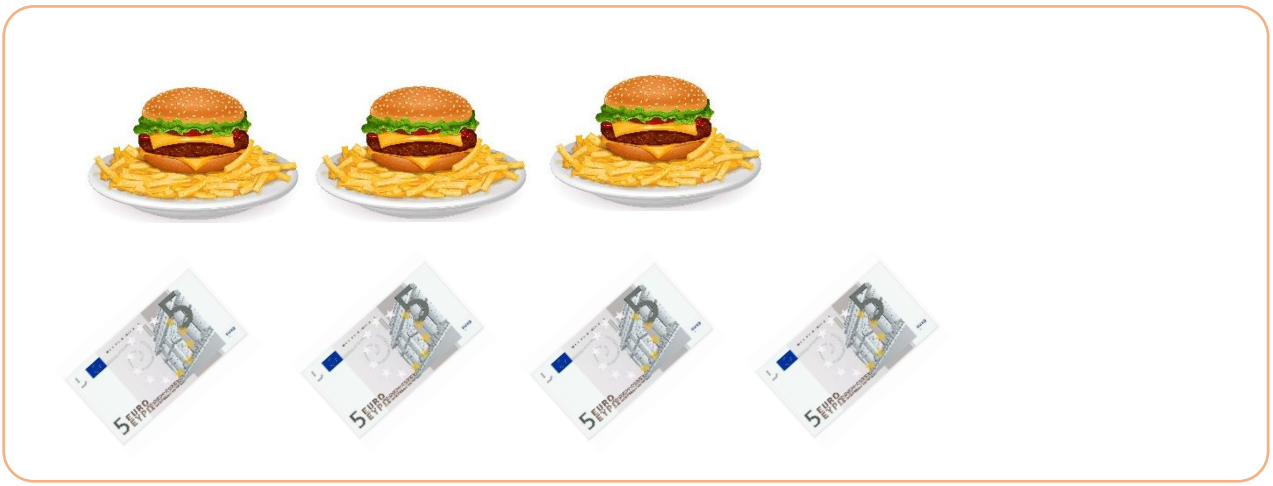

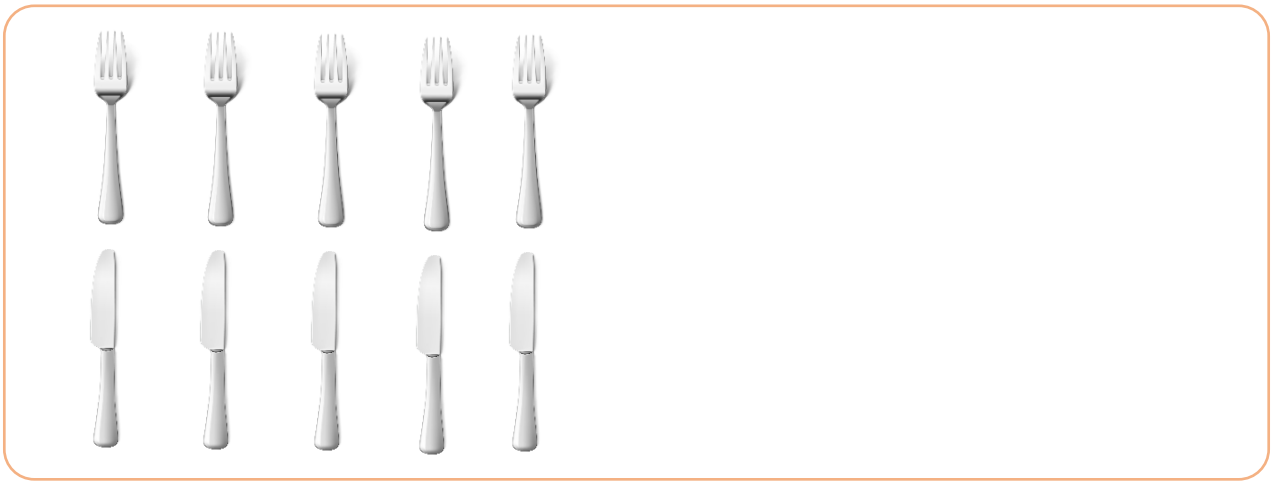

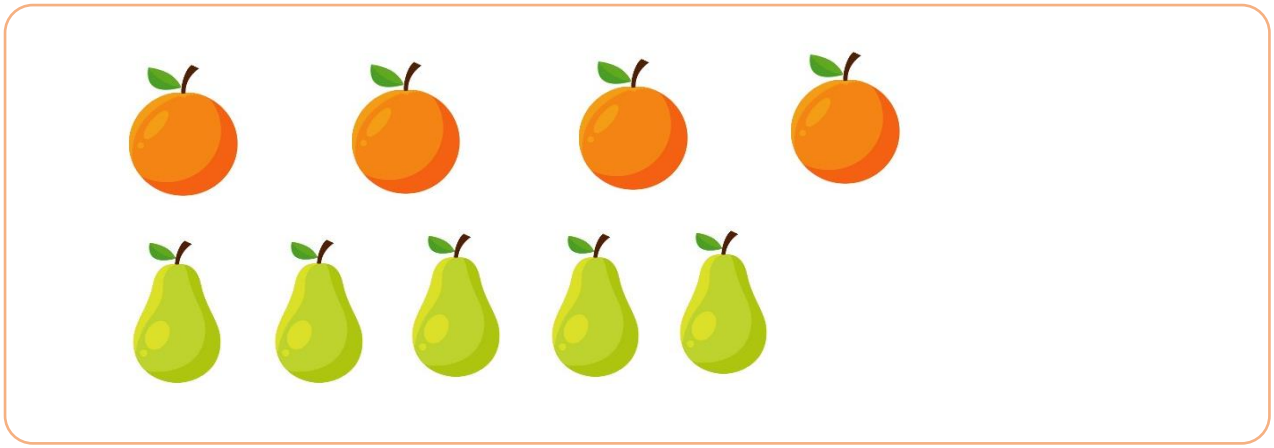

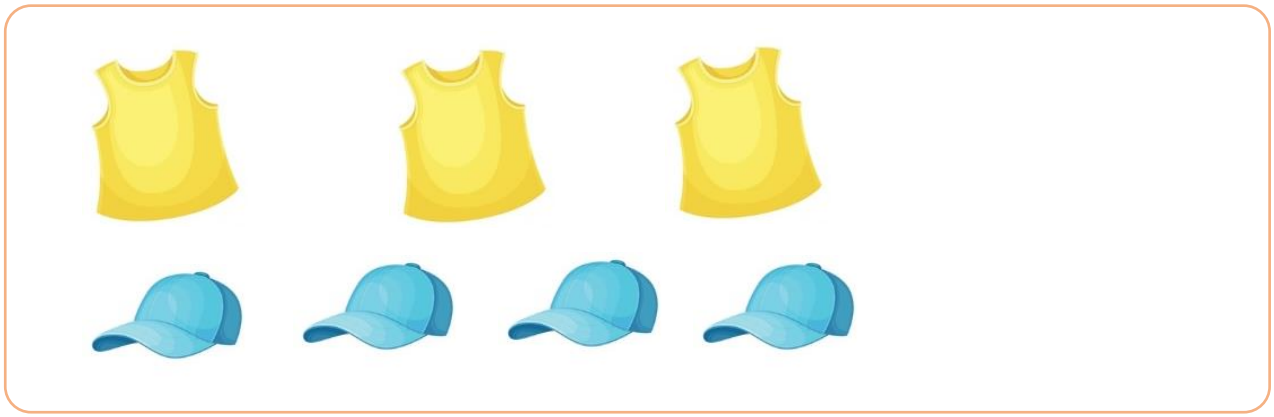

Πού υπάρχουν περισσότερα; Να βάλεις σε κύκλο όπως το παράδειγμα.

Παράδειγμα:

Co-funded by the European Union

Erasmus+
Enriching lives, opening minds.

2.

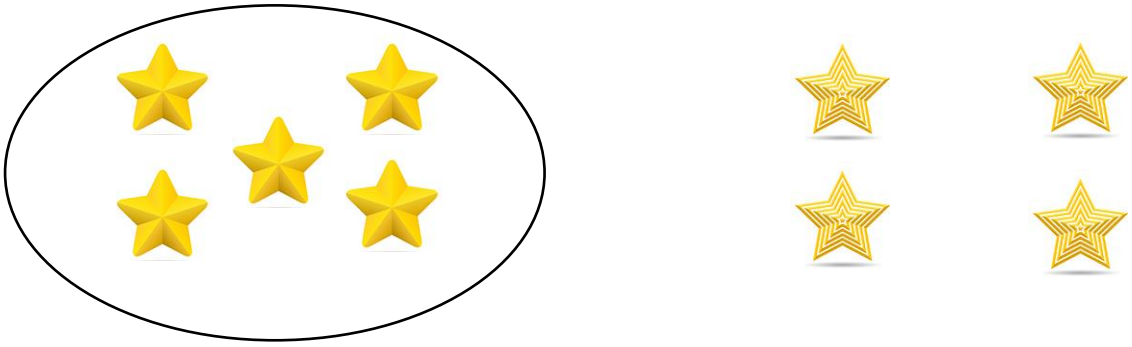

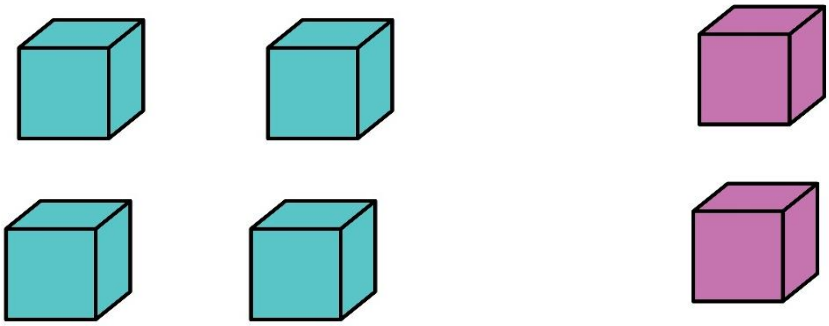

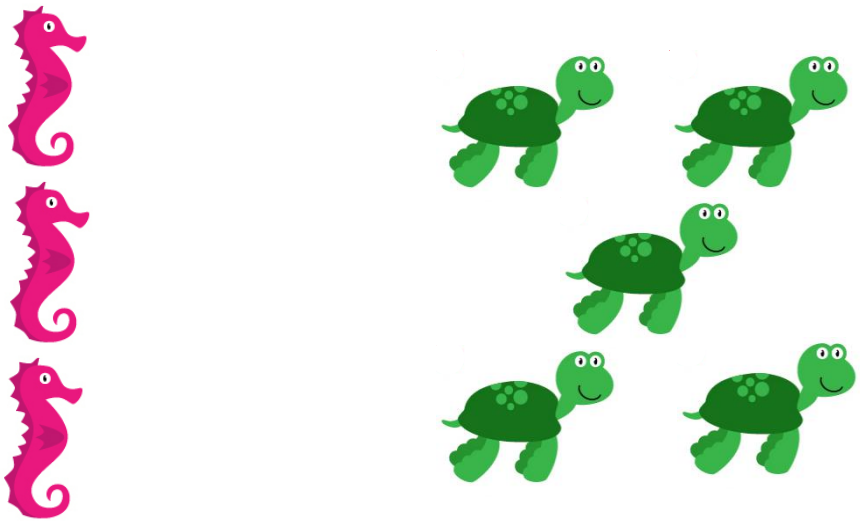

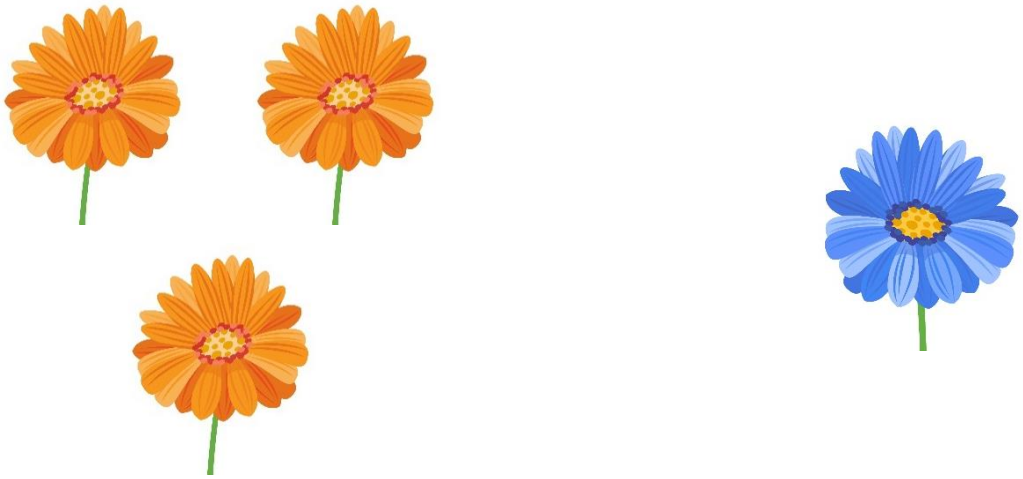

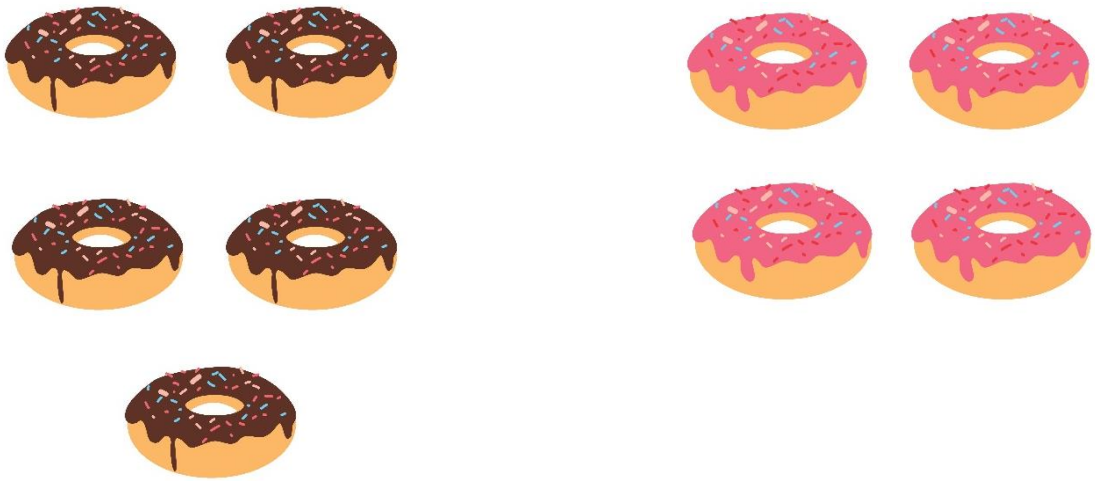

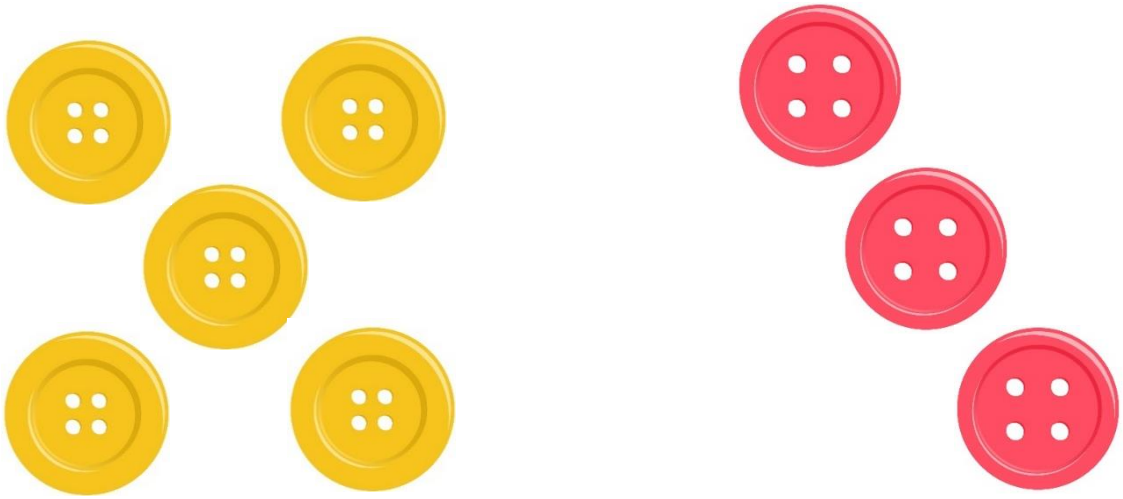

Να βάλεις σε κύκλο την ομάδα με τα περισσότερα αντικείμενα, όπως το παράδειγμα.

Παράδειγμα:

3.

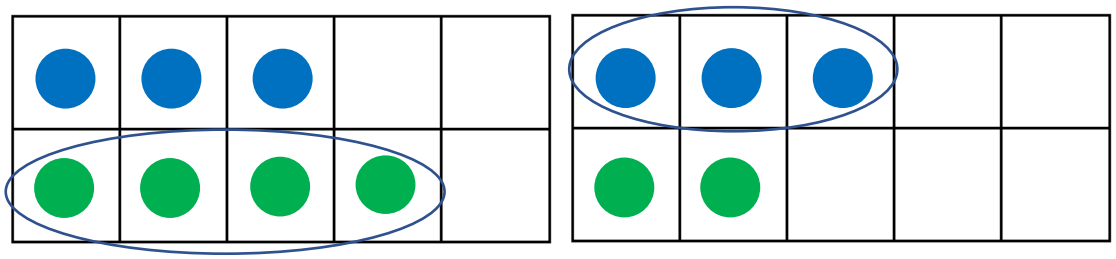

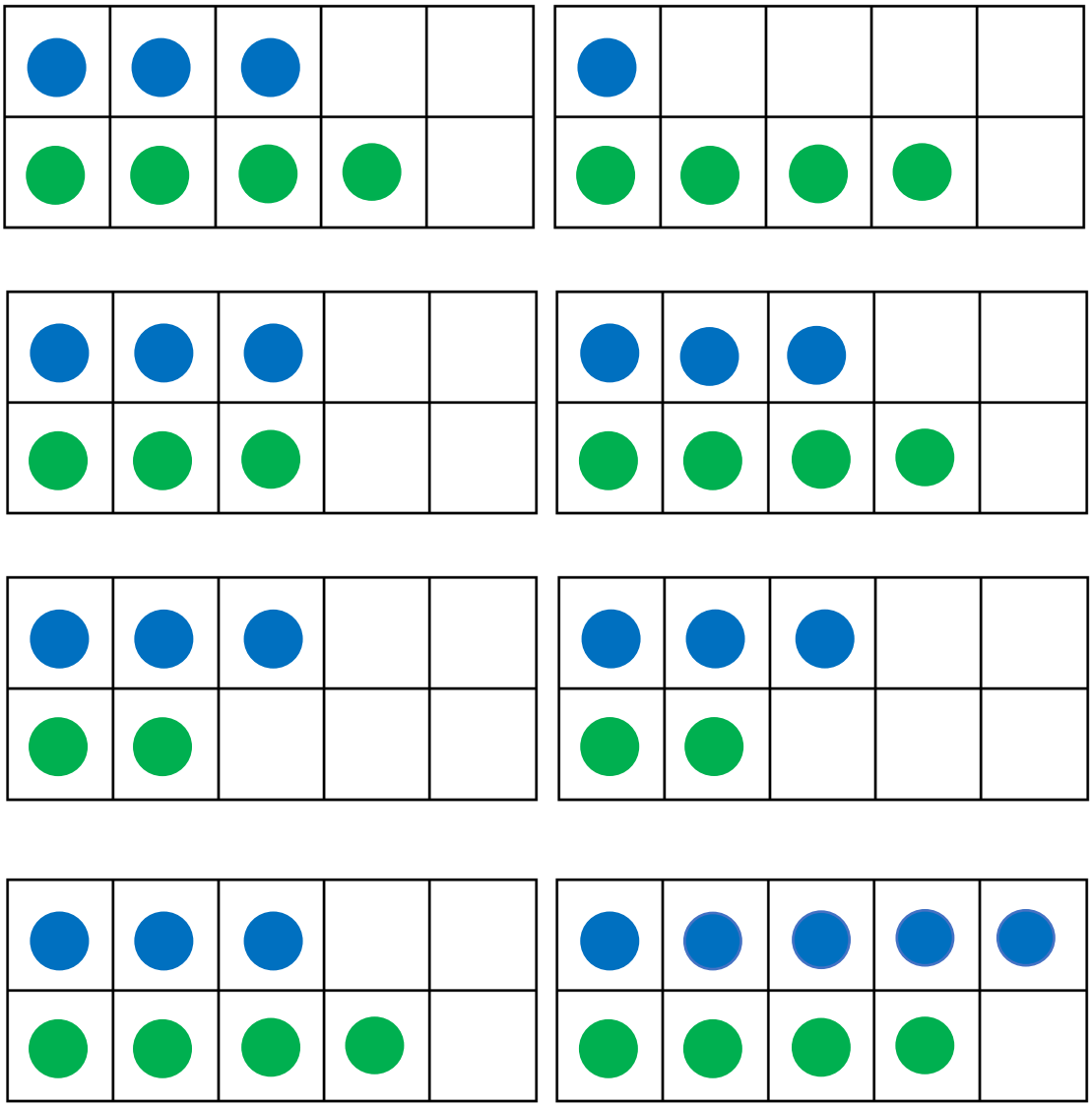

Ποιες κουκκίδες είναι περισσότερες, οι μπλε ή οι πράσινες; Να βάλεις σε κύκλο όπως το παράδειγμα.

Παράδειγμα:

4. Οι μπλε κουκκίδες είναι περισσότερες, λιγότερες ή ίσες με τις πράσινες κουκκίδες; Να βάλεις σε κύκλο όπως το παράδειγμα.

Παράδειγμα:

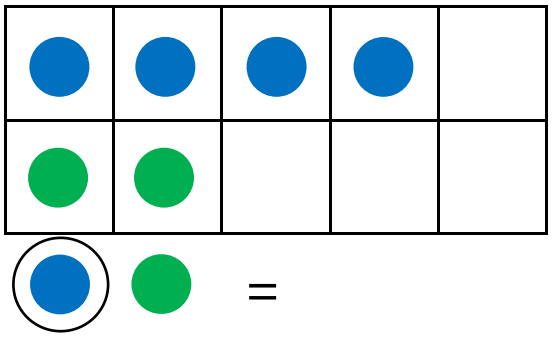

=

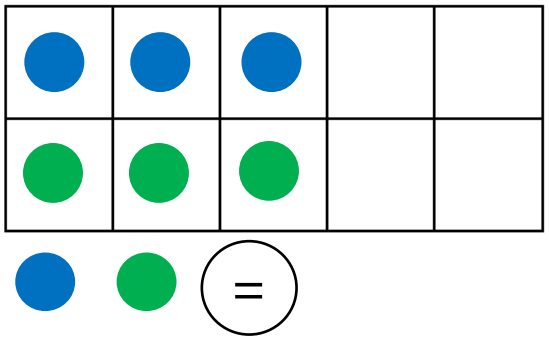

=

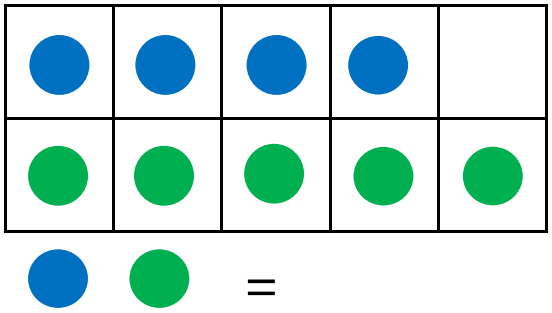

=

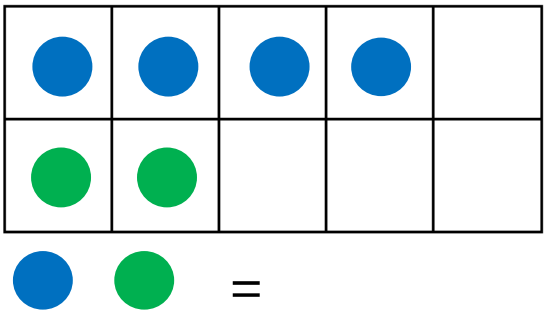

=

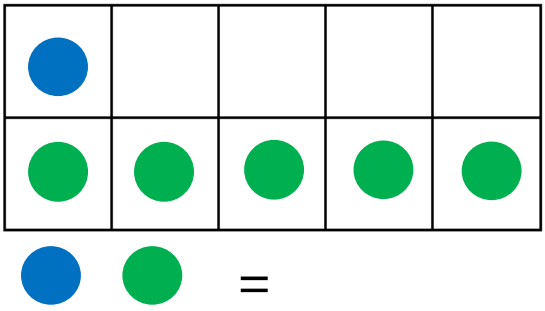

=

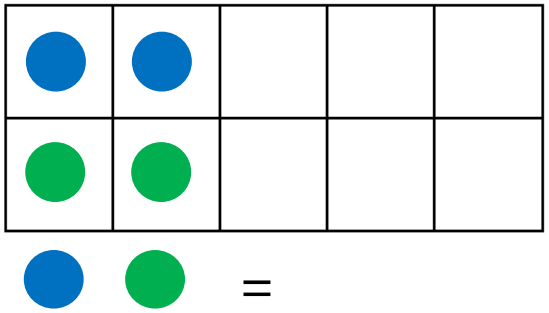

=

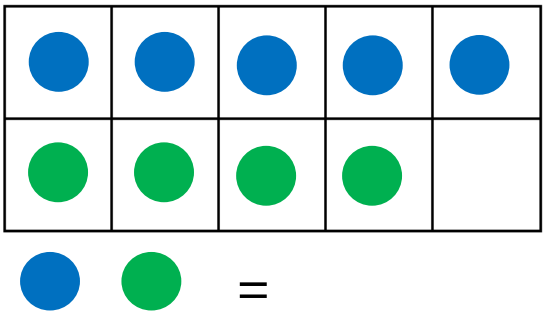

=

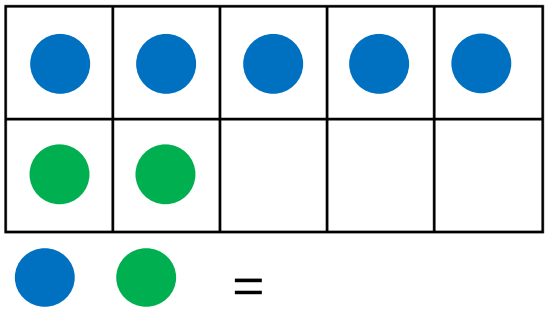

=

5.

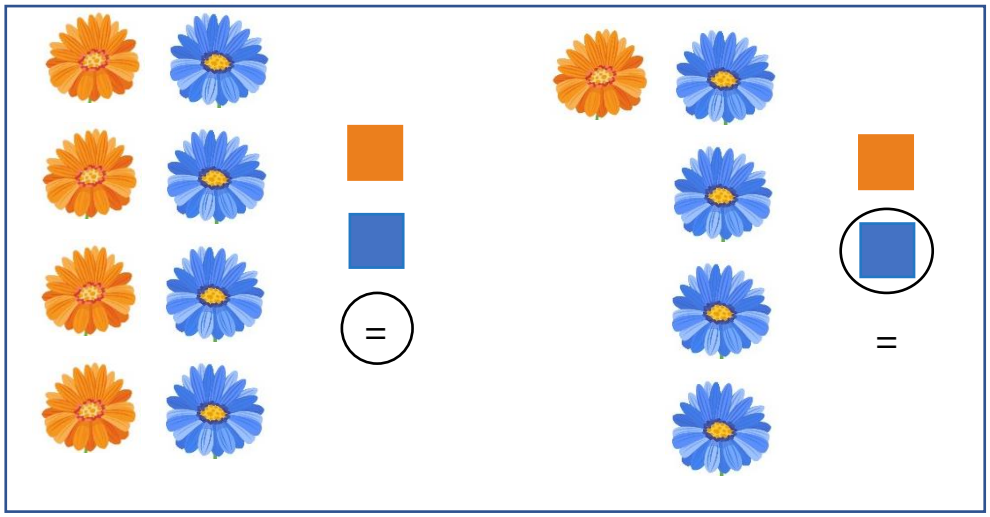

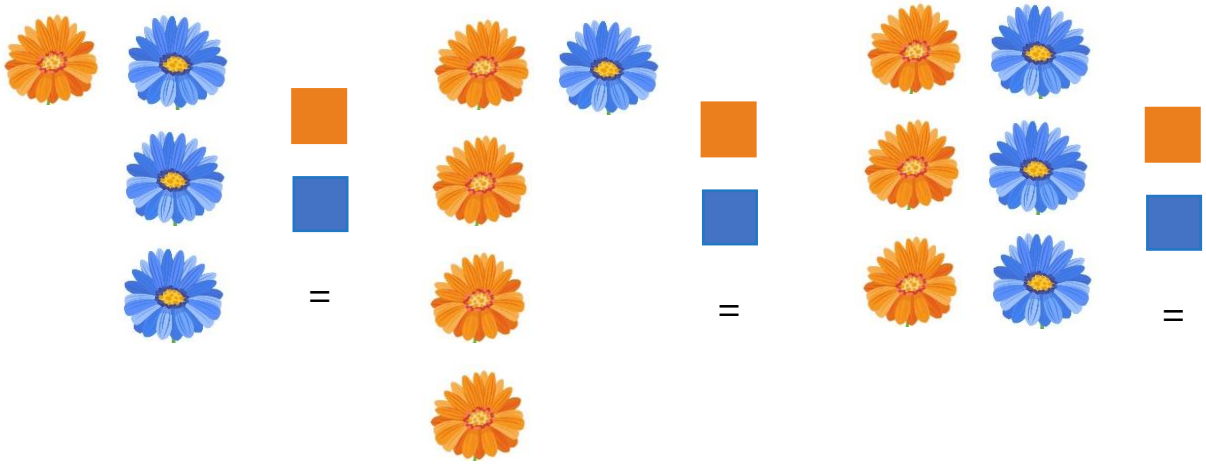

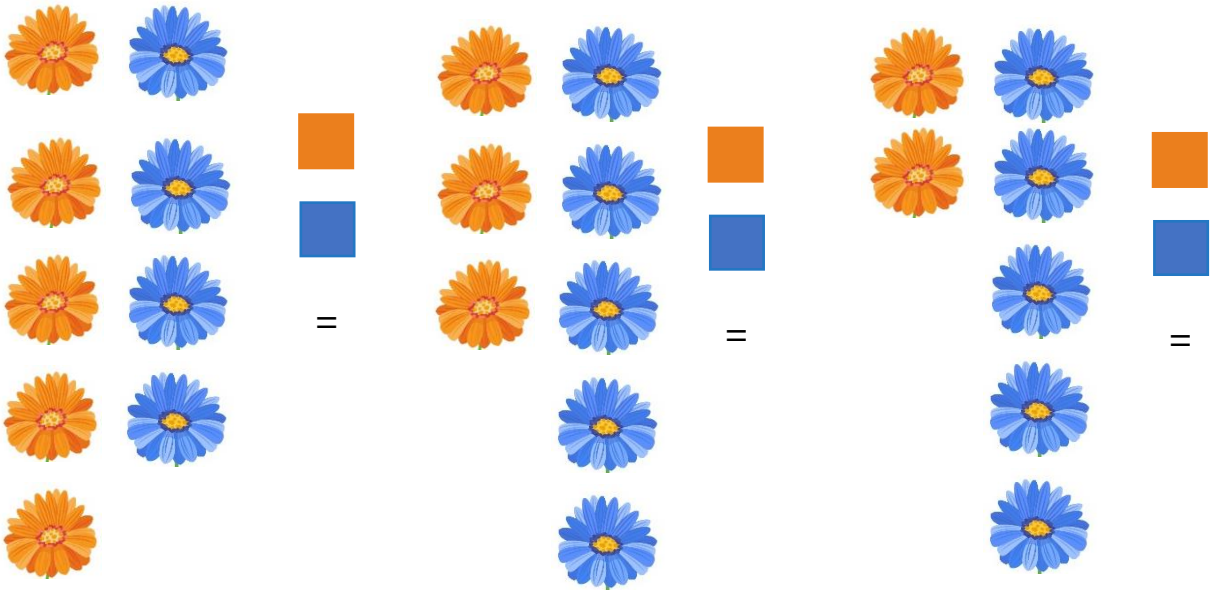

Τα μπλε λουλούδια είναι περισσότερα, λιγότερα ή ίσα με τα πορτοκαλιά λουλούδια; Να βάλεις σε κύκλο όπως το παράδειγμα.

6.

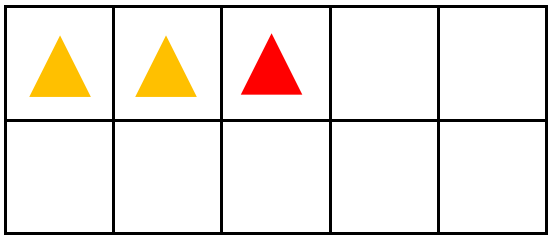

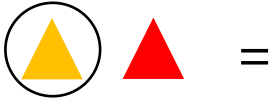

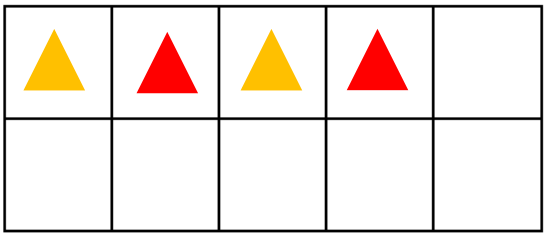

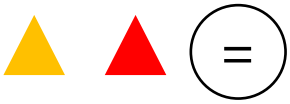

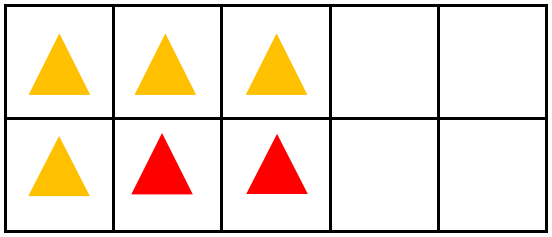

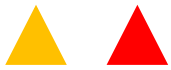

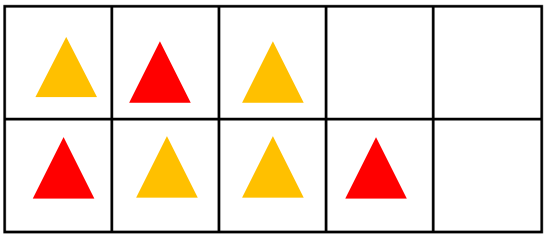

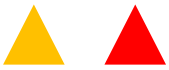

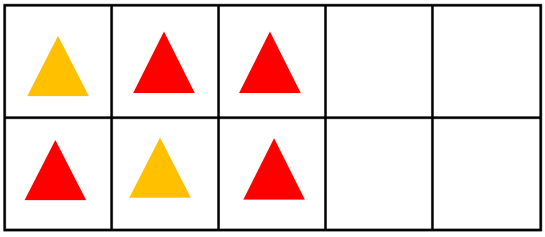

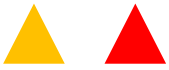

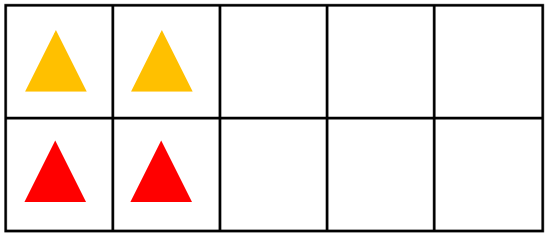

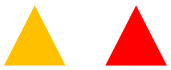

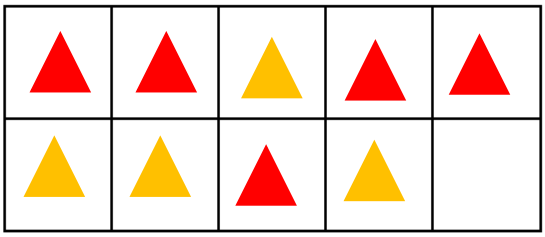

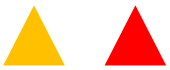

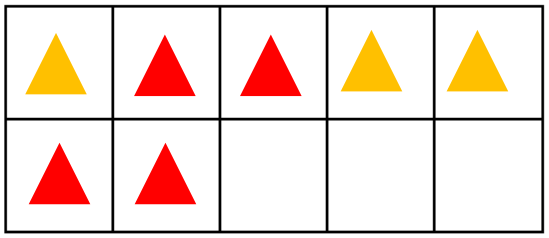

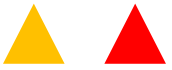

Τα πορτοκαλιά τρίγωνα είναι περισσότερα, λιγότερα ή ίσα με τα κόκκινα τρίγωνα; Να βάλεις σε κύκλο όπως το παράδειγμα.

Παράδειγμα: